Reading a Venn Diagram

Name:

Use the diagram to solve each problem.

1)

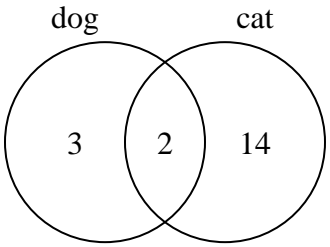

The diagram below shows the pets students in a class owned.

How many people had both a cat and a dog?

2)

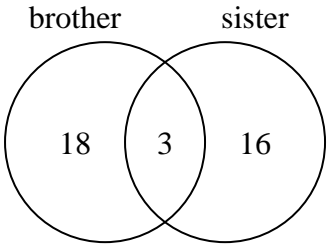

The diagram below shows the gender of students siblings.

How many students had only a sister?

3)

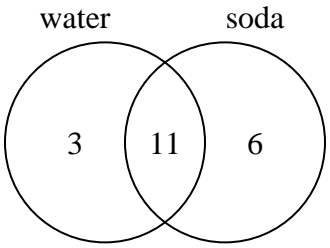

The diagram below shows the drinks people consumed at the football game.

How many people drank water?

4)

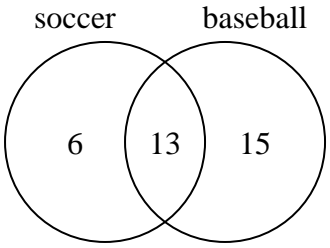

The diagram below shows the sports people watched.

How many people only watched soccer?

5)

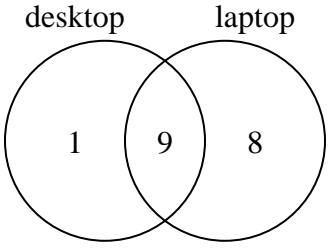

The diagram below shows the types of computers students owned.

How many students owned both a desktop and a laptop computer?

6)

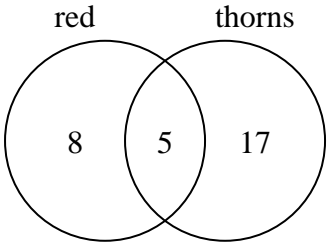

The diagram below shows the attributes of flowers in a flower shop.

How many flowers only had thorns?

Answers

1. _____
2. _____
3. _____
4. _____
5. _____
6. _____

Reading a Venn Diagram

Name: **Answer Key**

Use the diagram to solve each problem.

1)

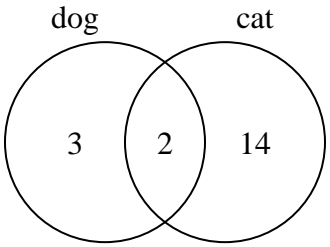

The diagram below shows the pets students in a class owned.

How many people had both a cat and a dog?

2)

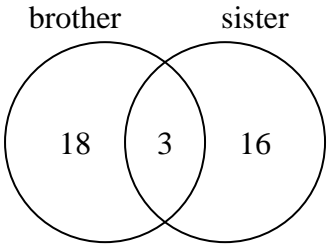

The diagram below shows the gender of students siblings.

How many students had only a sister?

3)

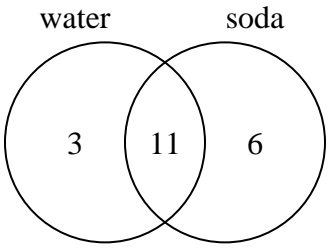

The diagram below shows the drinks people consumed at the football game.

How many people drank water?

4)

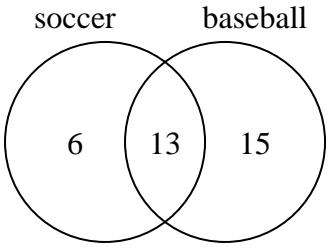

The diagram below shows the sports people watched.

How many people only watched soccer?

5)

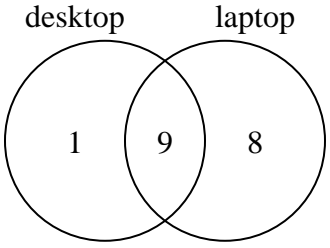

The diagram below shows the types of computers students owned.

How many students owned both a desktop and a laptop computer?

6)

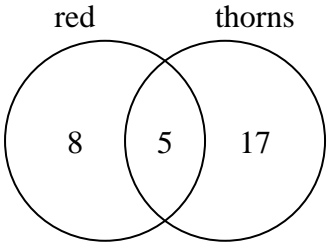

The diagram below shows the attributes of flowers in a flower shop.

How many flowers only had thorns?

Answers

1. 2
2. 16
3. 14
4. 6
5. 9
6. 17