Reading a Venn Diagram

Name:

Use the diagram to solve each problem.

1)

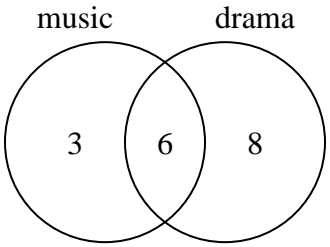

The diagram below shows the classes students are taking.

How many students are not taking both music and drama?

2)

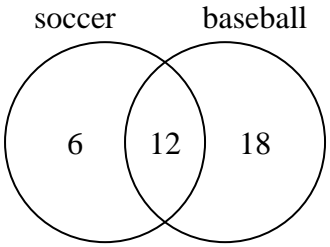

The diagram below shows the sports people watched.

How many people watched soccer?

3)

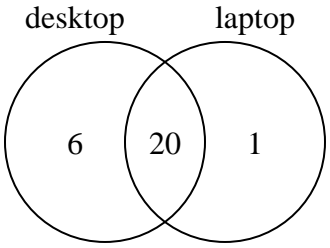

The diagram below shows the types of computers students owned.

How many students owned only a laptop computer?

4)

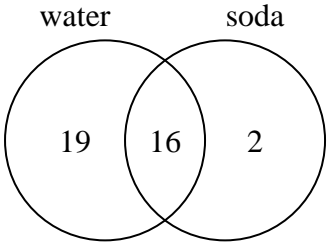

The diagram below shows the drinks people consumed at the football game.

How many people drank both water and soda?

5)

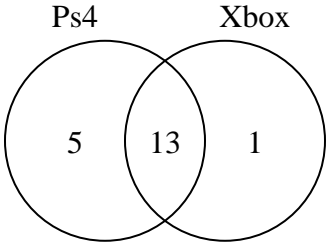

The diagram below shows the game consoles students owned.

How many people owned both a Ps4 and a Xbox?

6)

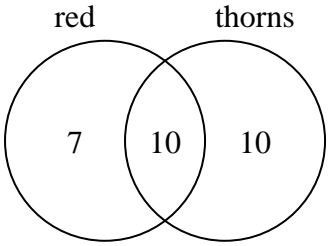

The diagram below shows the attributes of flowers in a flower shop.

How many flowers were not red with thorns?

Answers

1. _____
2. _____
3. _____
4. _____
5. _____
6. _____

1-6	83	67	50	33	17	0

Use the diagram to solve each problem.

1)

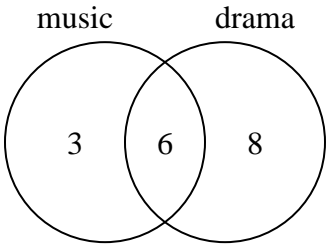

The diagram below shows the classes students are taking.

How many students are not taking both music and drama?

2)

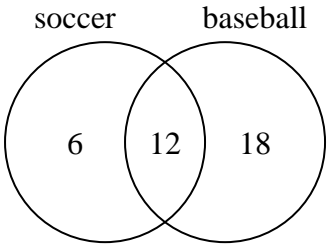

The diagram below shows the sports people watched.

How many people watched soccer?

3)

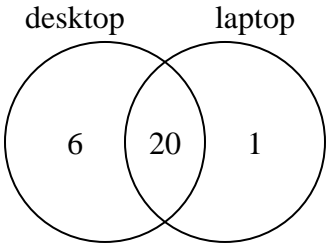

The diagram below shows the types of computers students owned.

How many students owned only a laptop computer?

4)

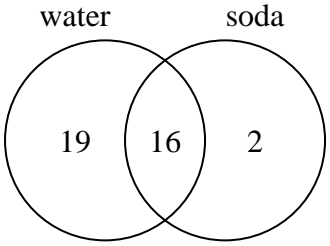

The diagram below shows the drinks people consumed at the football game.

How many people drank both water and soda?

5)

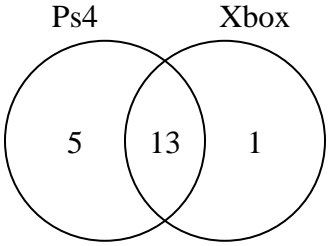

The diagram below shows the game consoles students owned.

How many people owned both a Ps4 and a Xbox?

6)

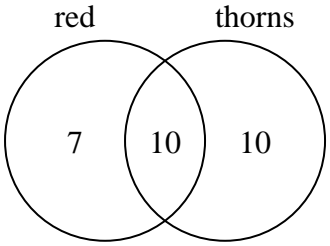

The diagram below shows the attributes of flowers in a flower shop.

How many flowers were not red with thorns?

Answers

1. **11**
2. **18**
3. **1**
4. **16**
5. **13**
6. **17**

1-6	83	67	50	33	17	0