Counting Figures

Name:

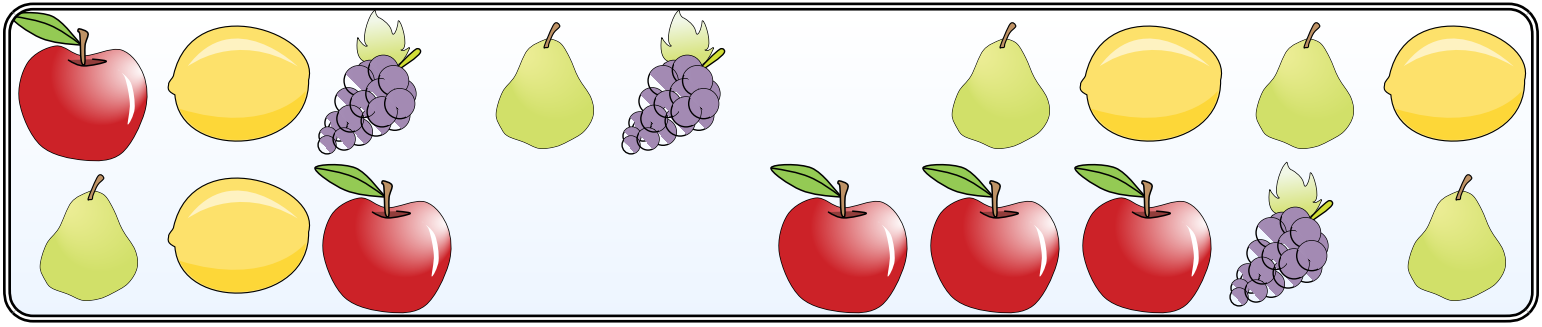

Count the number of shapes in each box.

Ex) 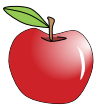 = 5

1) 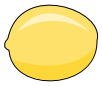 = _____

2) 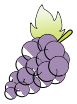 = _____

3) 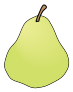 = _____

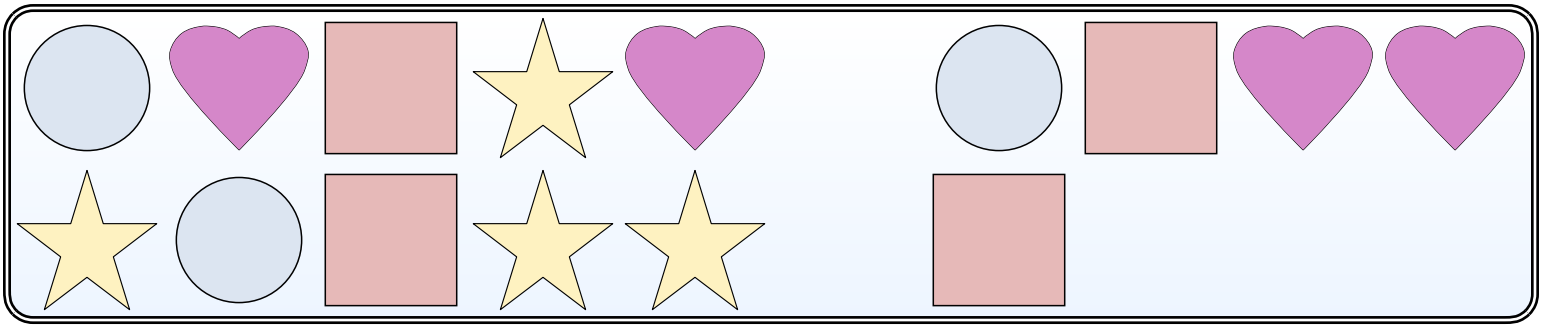

4) 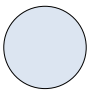 = _____

5) 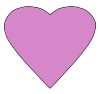 = _____

6) 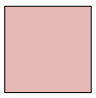 = _____

7) 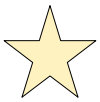 = _____

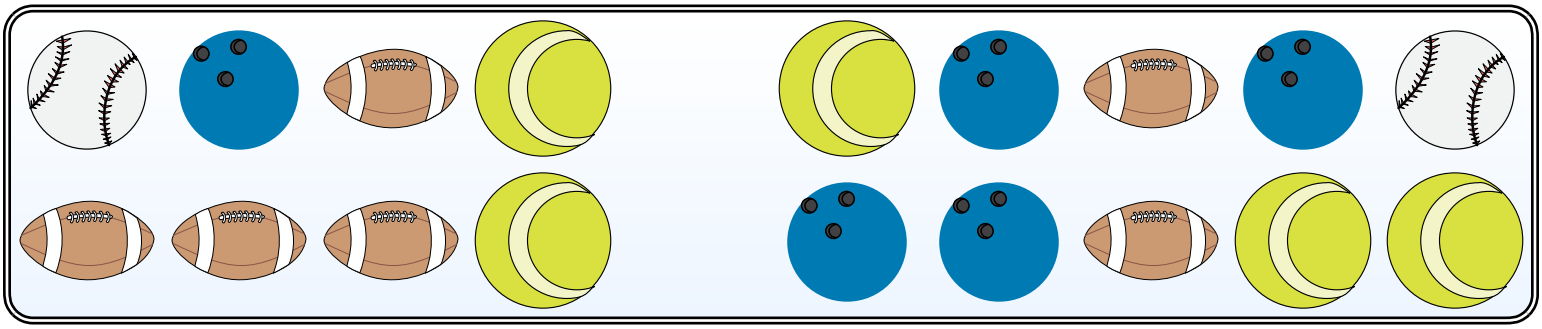

8) 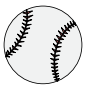 = _____

9) 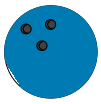 = _____

10) 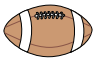 = _____

11) 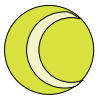 = _____

1-10	91	82	73	64	55	45	36	27	18	9
11	0									

Counting Figures

Name: **Answer Key**

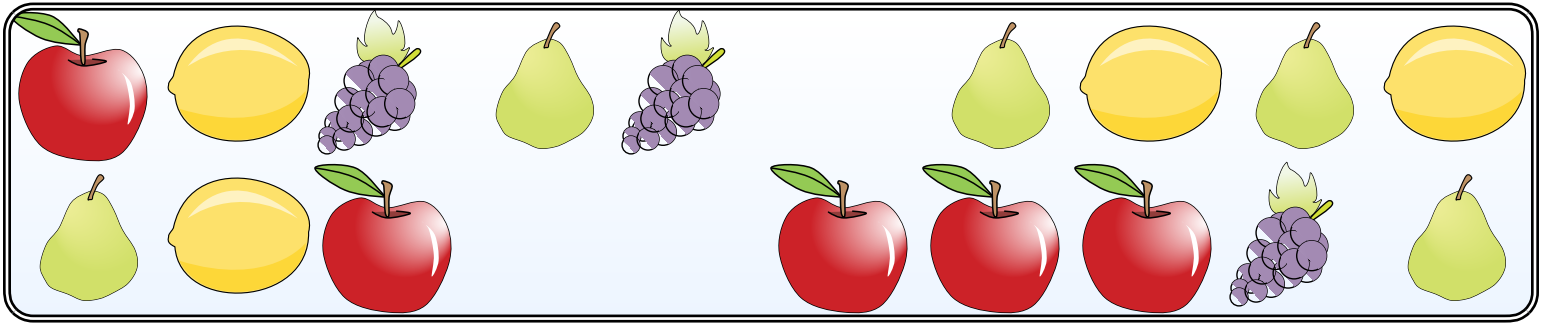

Count the number of shapes in each box.

Ex) 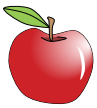 = 5

1) 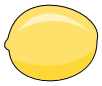 = 4

2) 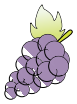 = 3

3) 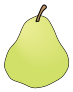 = 5

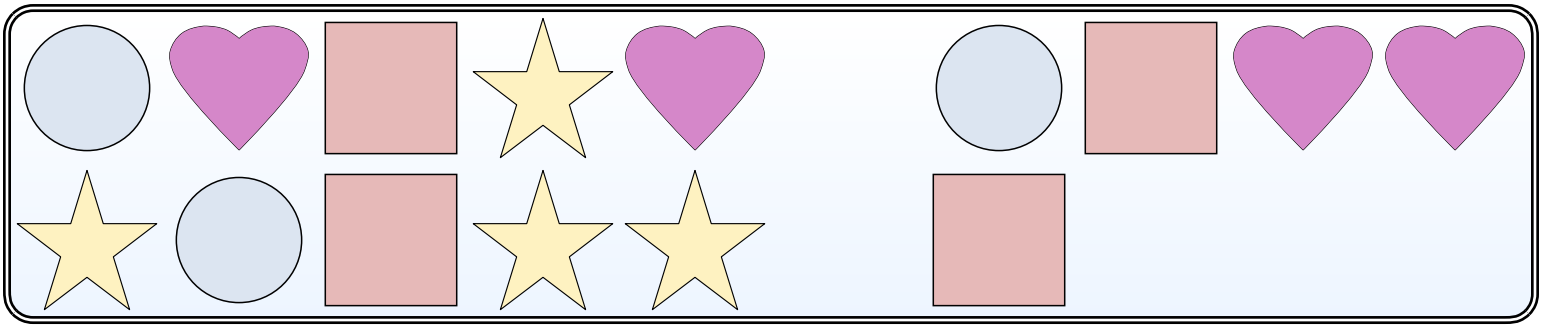

4) 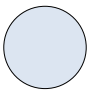 = 3

5) 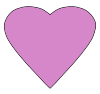 = 4

6) 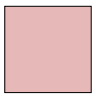 = 4

7) 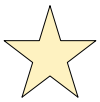 = 4

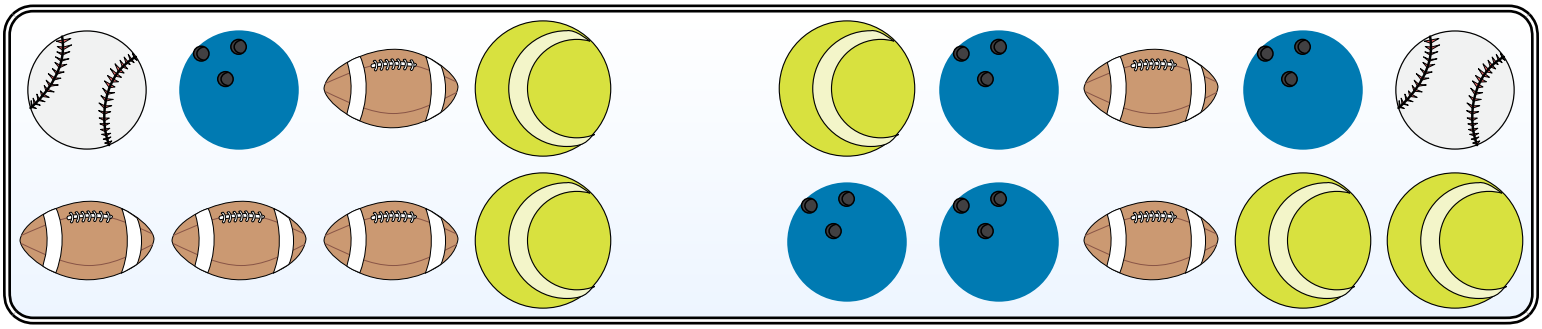

8) 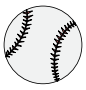 = 2

9) 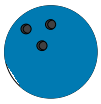 = 5

10) 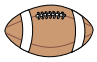 = 6

11) 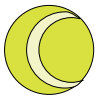 = 5

1-10	91	82	73	64	55	45	36	27	18	9
11	0									