Creating Clocks Name:

Draw the hour and minute hand on the clock so it represents the time shown.

1) 9:45

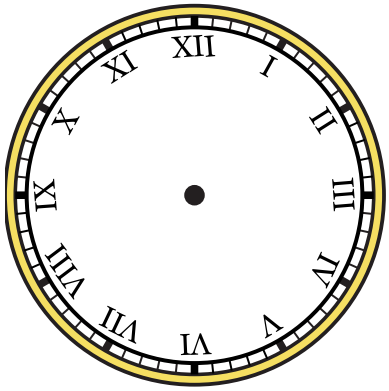

2) 9:15

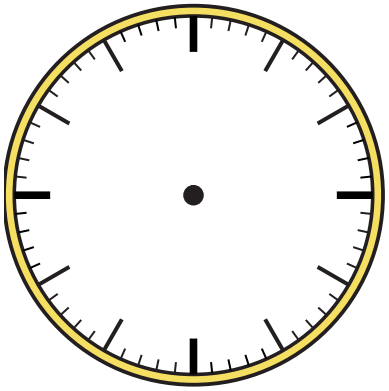

3) 5:00

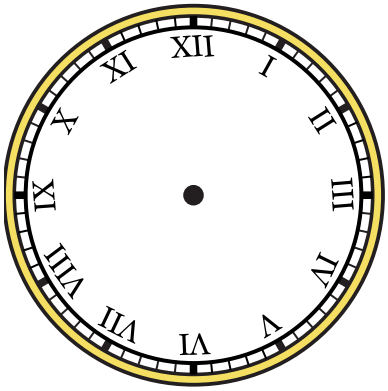

4)

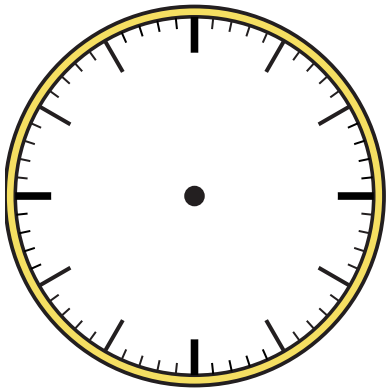

12:35

5) 5:35

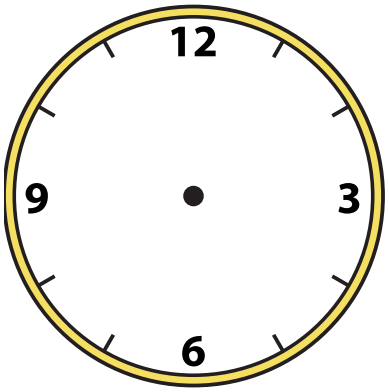

6) 9:20

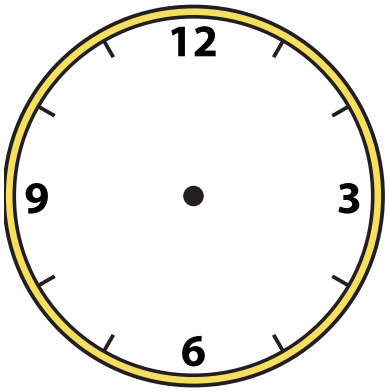

7) 9:10

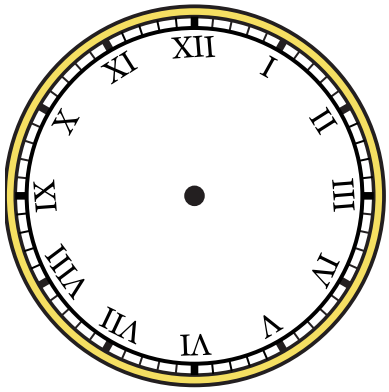

8)

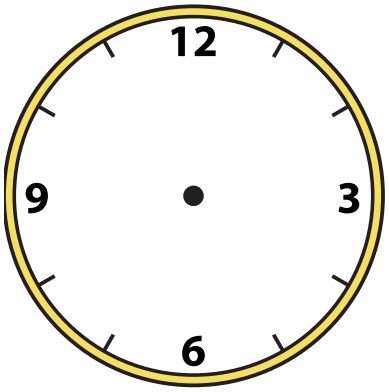

11:15

9)

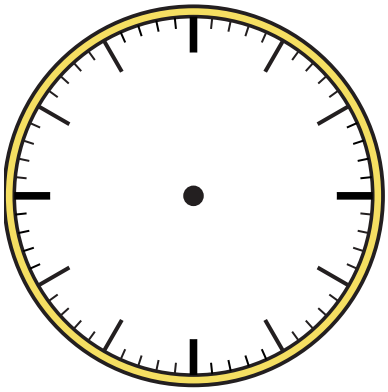

12:20

Creating Clocks Name: **Answer Key**

Draw the hour and minute hand on the clock so it represents the time shown.

1) 9:45

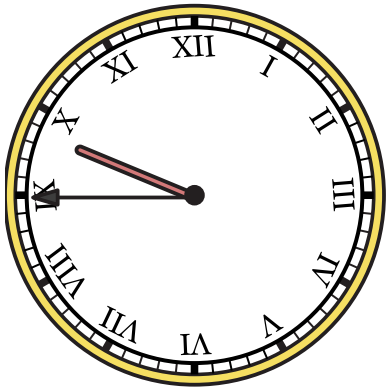

2) 9:15

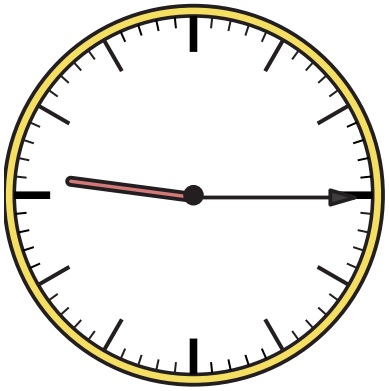

3) 5:00

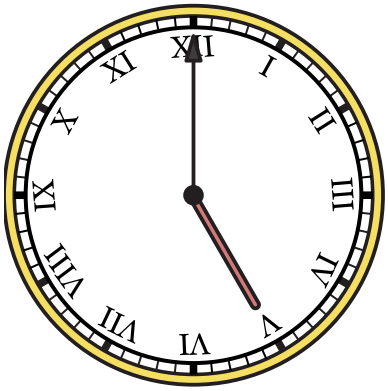

4)

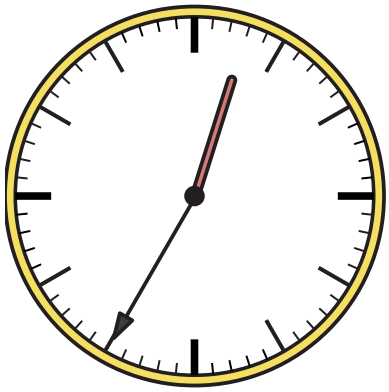

12:35

5) 5:35

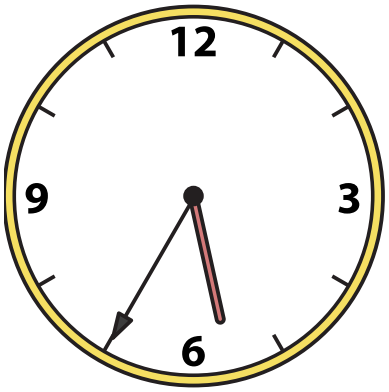

6) 9:20

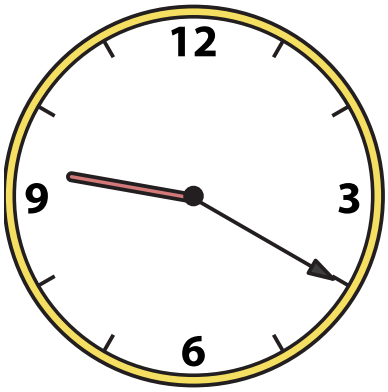

7) 9:10

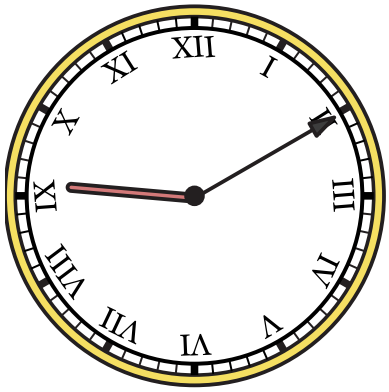

8)

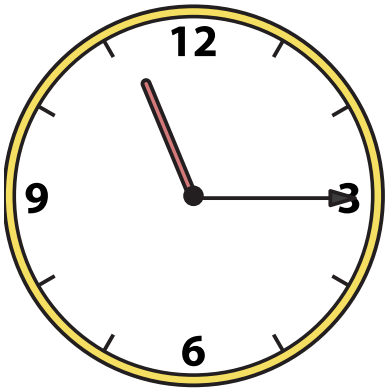

11:15

9)

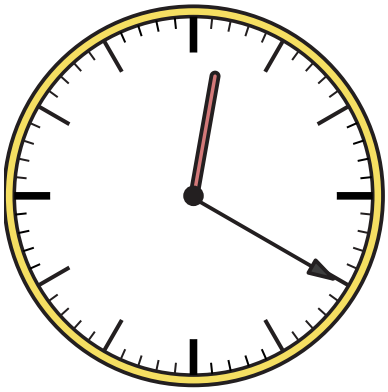

12:20