Creating Clocks Name:

Draw the hour and minute hand on the clock so it represents the time shown.

1) 3:30

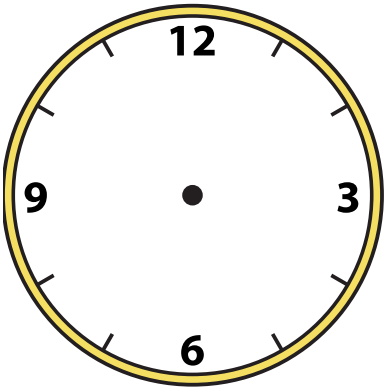

2) 5:45

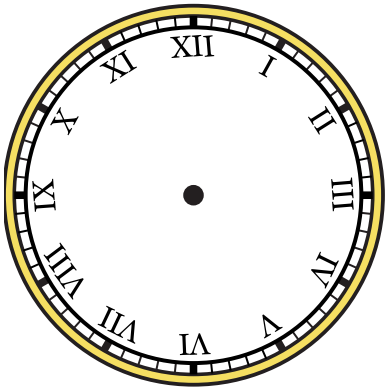

3) 3:25

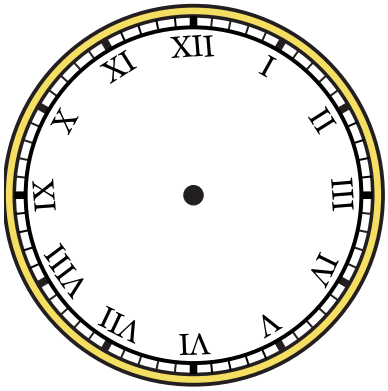

4) 7:10

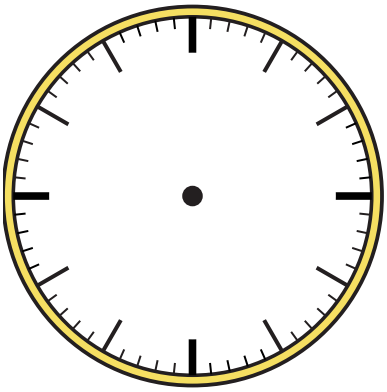

5)

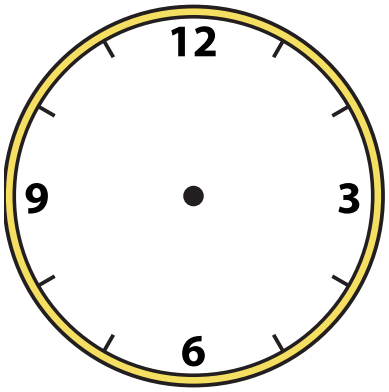

12:40

6) 4:35

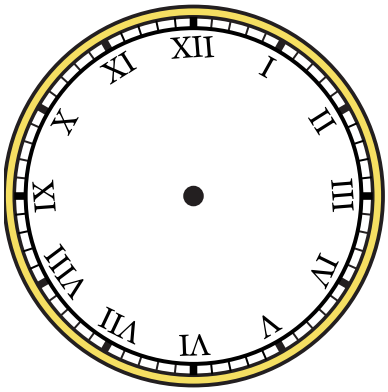

7) 5:20

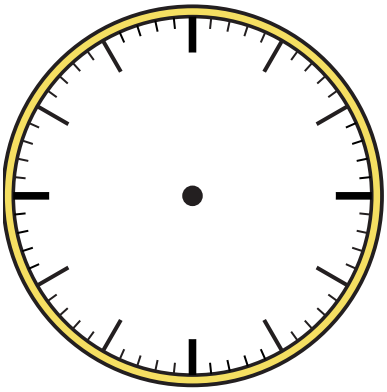

8)

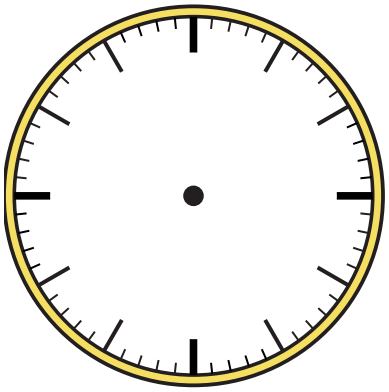

12:50

9) 6:55

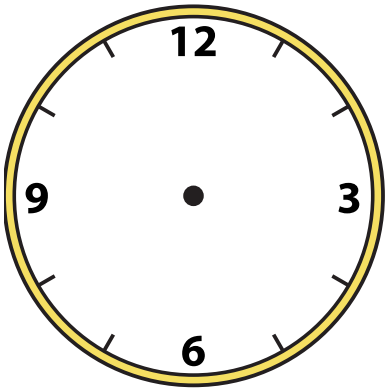

Creating Clocks

Name: **Answer Key**

Draw the hour and minute hand on the clock so it represents the time shown.

1) 3:30

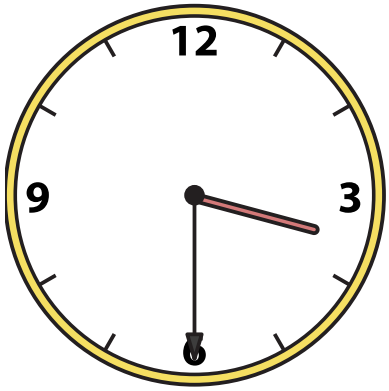

2) 5:45

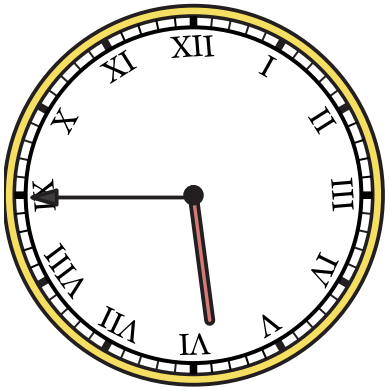

3) 3:25

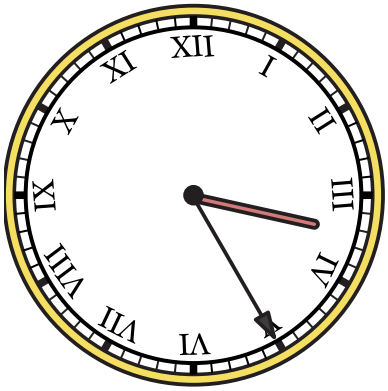

4) 7:10

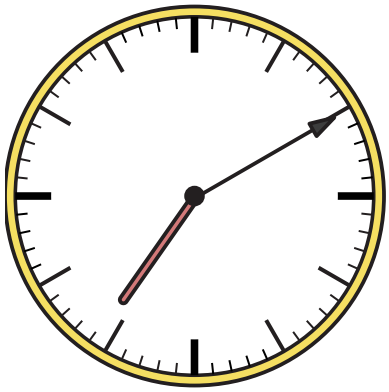

5)

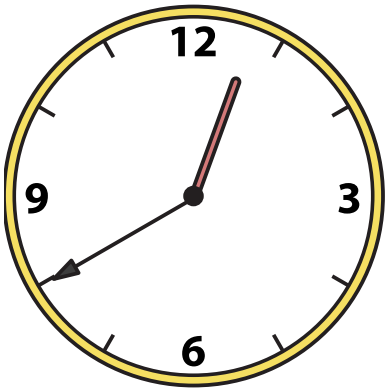

12:40

6) 4:35

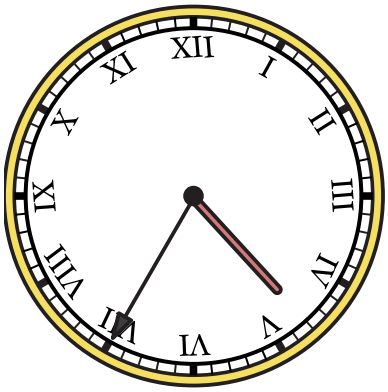

7) 5:20

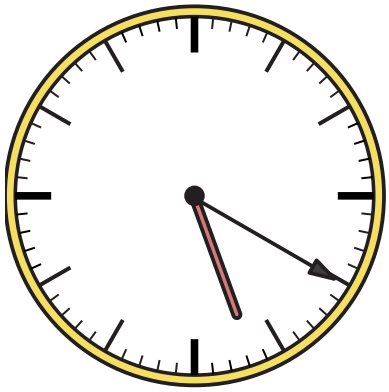

8)

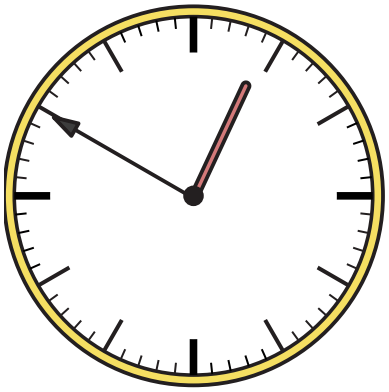

12:50

9) 6:55

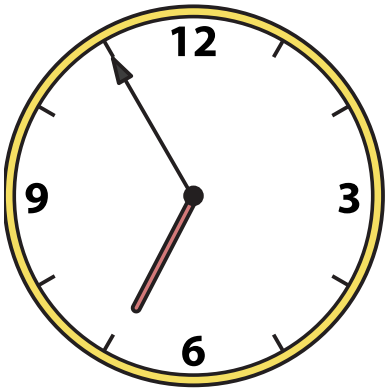

1-9	89	78	67	56	44	33	22	11	0