Creating Clocks Name:

Draw the hour and minute hand on the clock so it represents the time shown.

1) 1:30

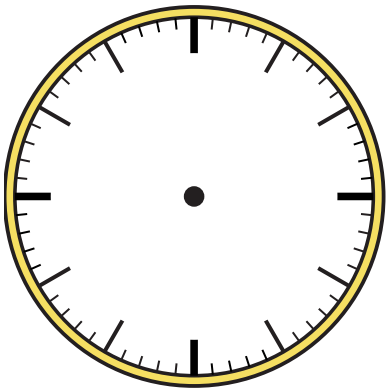

2) 4:30

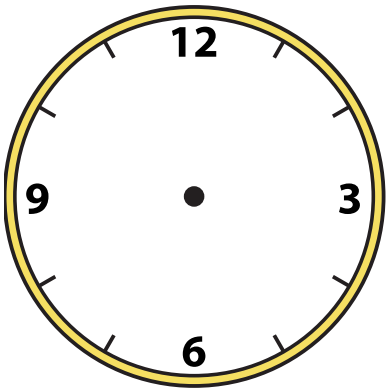

3) 4:40

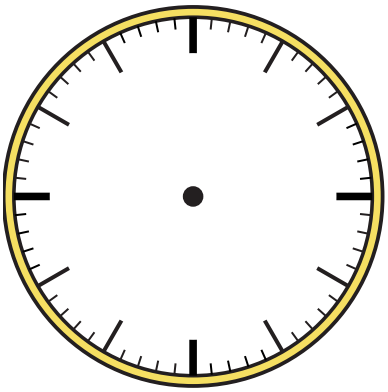

4) 1:20

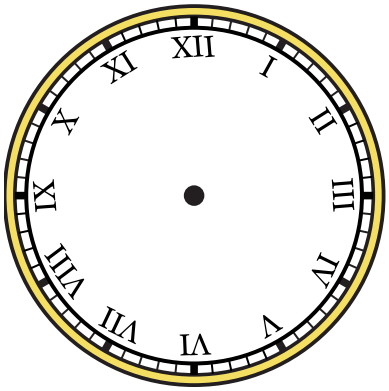

5) 7:50

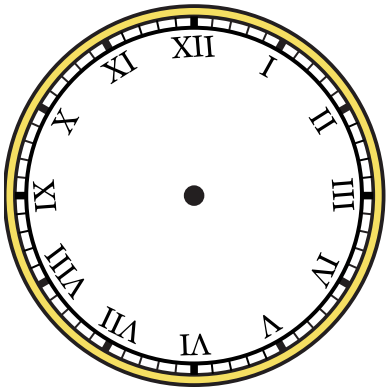

6)

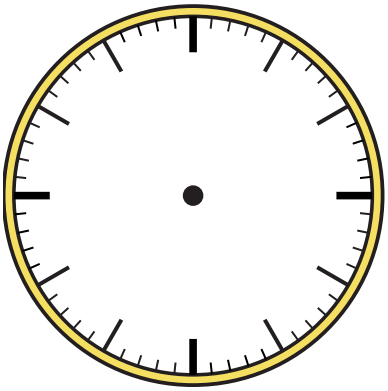

12:05

7) 8:15

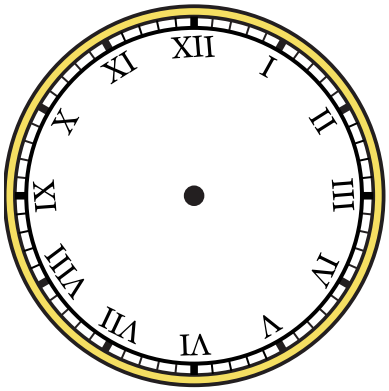

8) 2:15

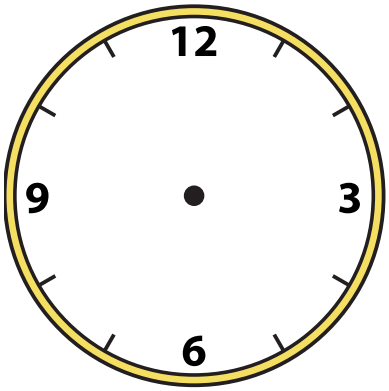

9) 6:00

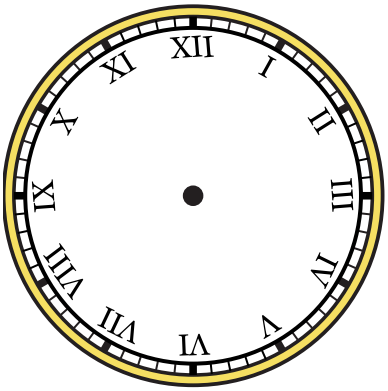

Creating Clocks

Name: **Answer Key**

Draw the hour and minute hand on the clock so it represents the time shown.

1) 1:30

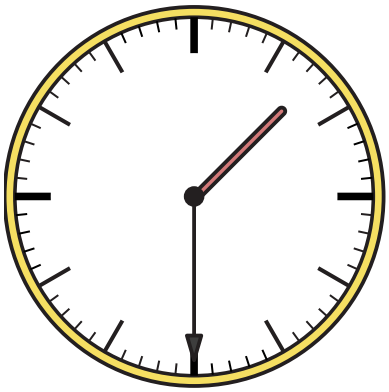

2) 4:30

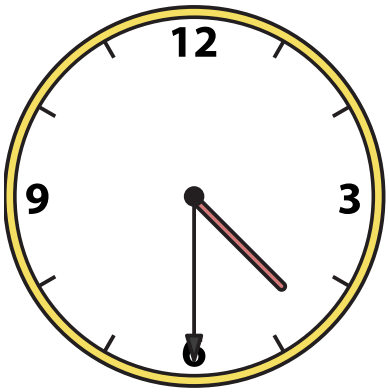

3) 4:40

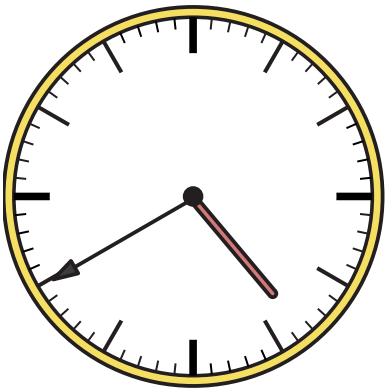

4) 1:20

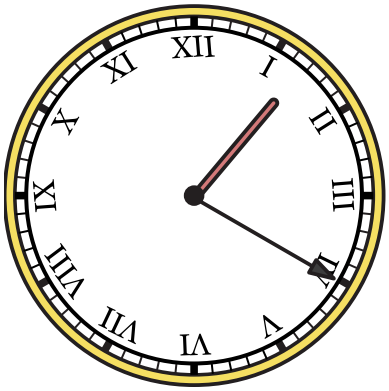

5) 7:50

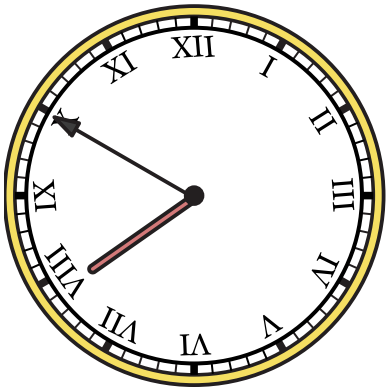

6)

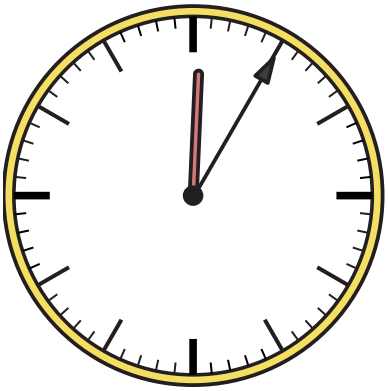

12:05

7) 8:15

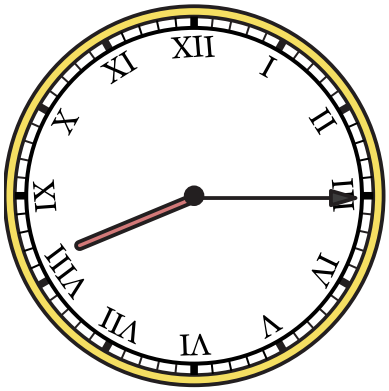

8) 2:15

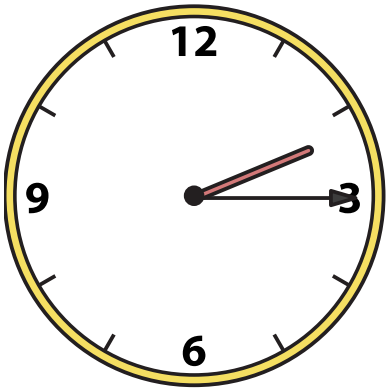

9) 6:00

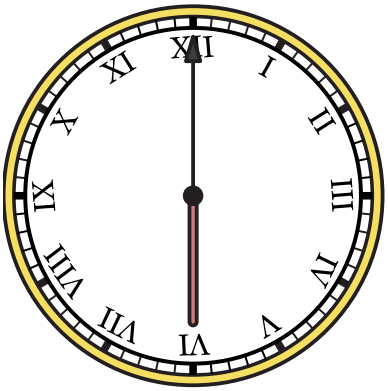

1-9	89	78	67	56	44	33	22	11	0