Draw the hour and minute hand on the clock so it represents the time shown.

1) 2:56

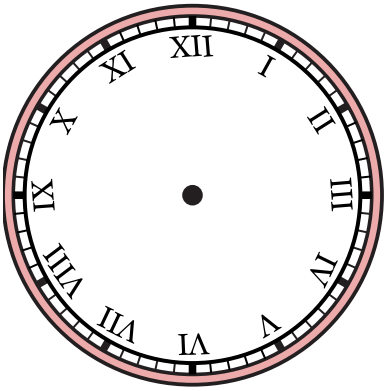

2) 2:20

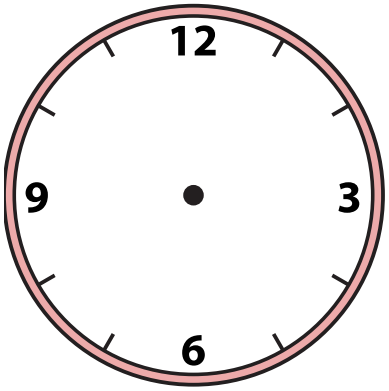

3) 8:01

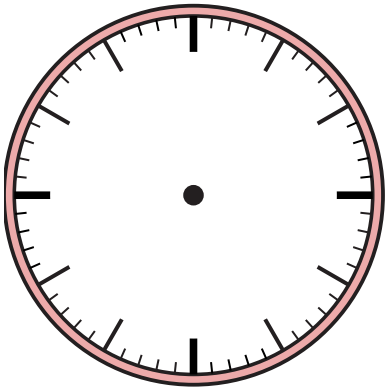

4) 4:27

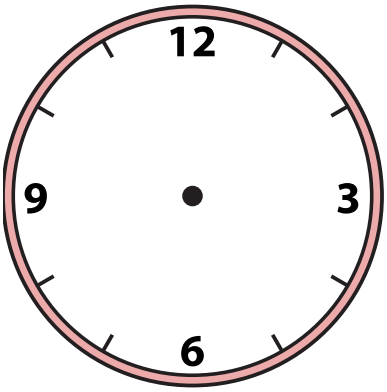

5)

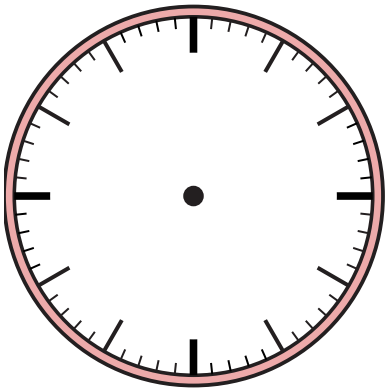

10:52

6)

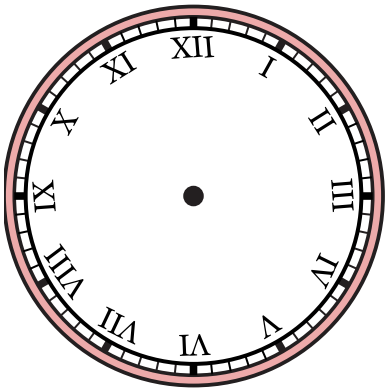

11:24

7) 4:22

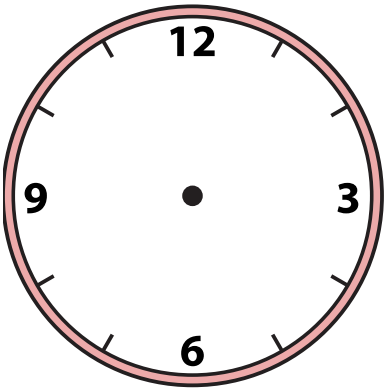

8) 5:44

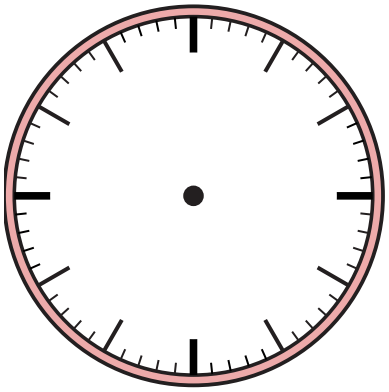

9)

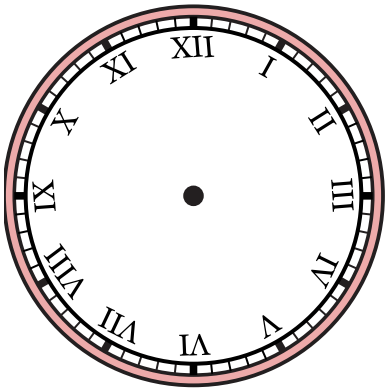

12:25

1-9	89	78	67	56	44	33	22	11	0

Creating Clocks Name: **Answer Key**

Draw the hour and minute hand on the clock so it represents the time shown.

1) 2:56

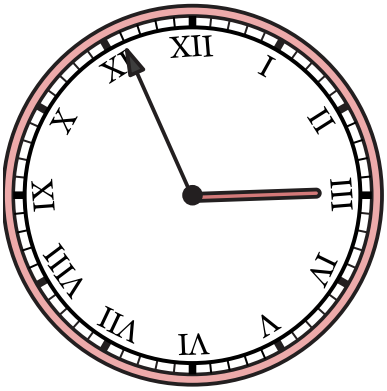

2) 2:20

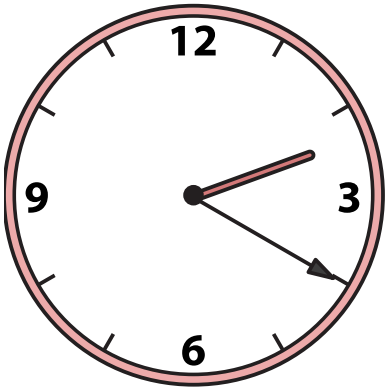

3) 8:01

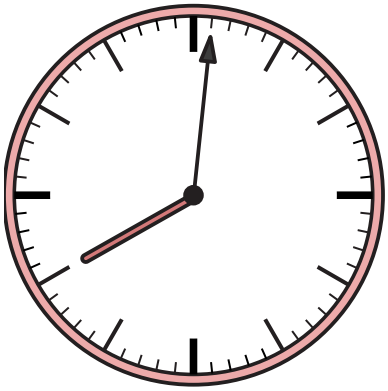

4) 4:27

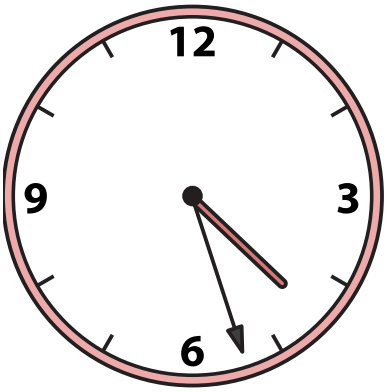

5)

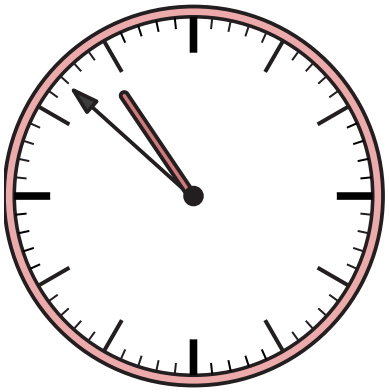

10:52

6)

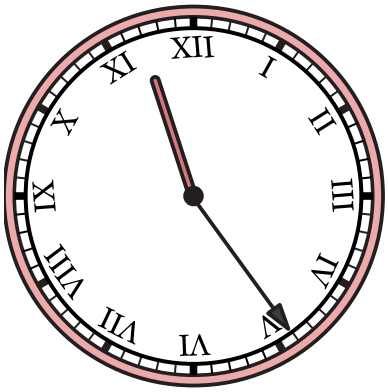

11:24

7) 4:22

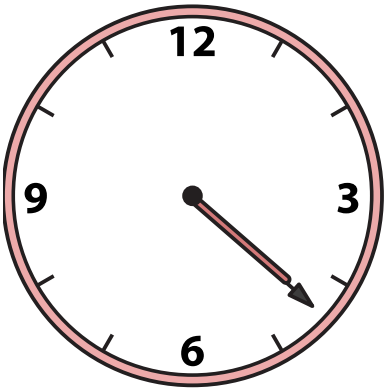

8) 5:44

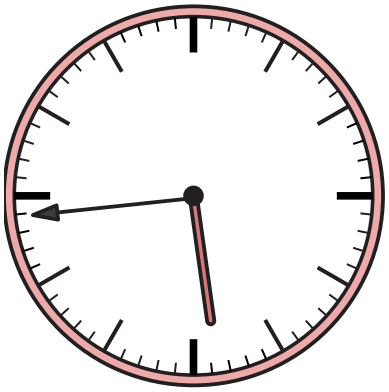

9)

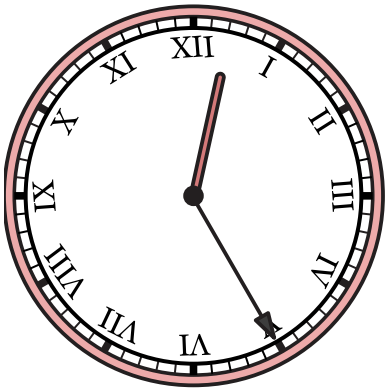

12:25