Creating Clocks Name:

Draw the hour and minute hand on the clock so it represents the time shown.

1) 3:30

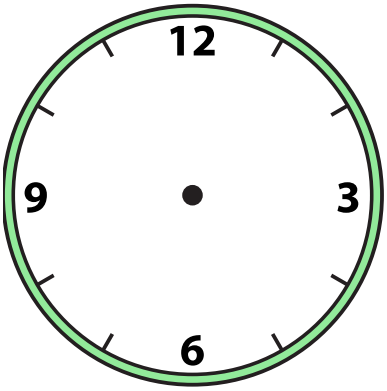

2) 5:30

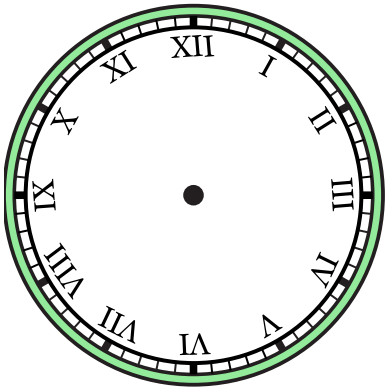

3) 3:00

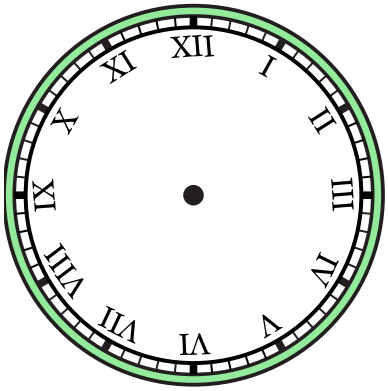

4) 7:00

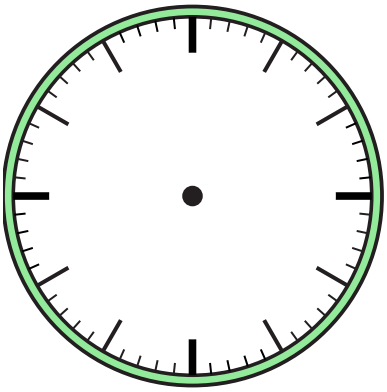

5)

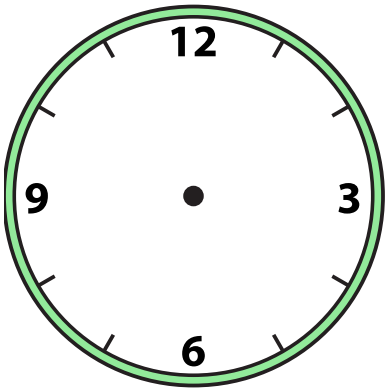

12:30

6) 4:30

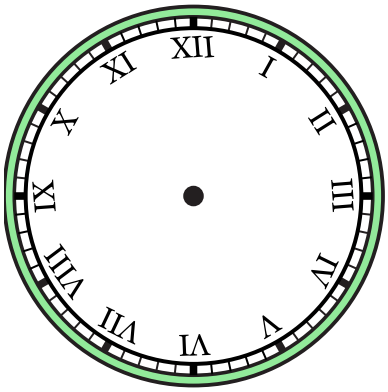

7) 5:00

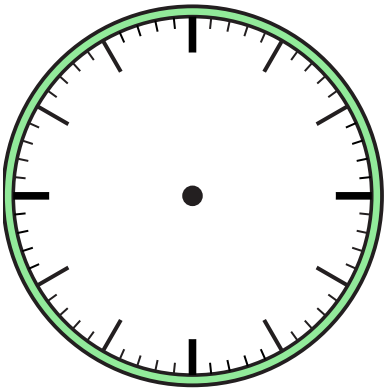

8) 9:00

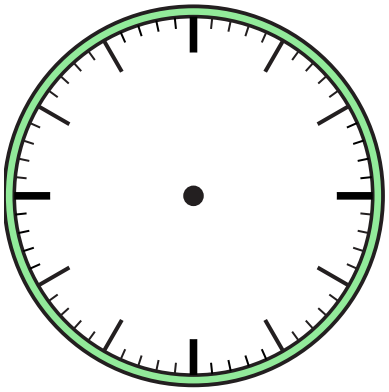

9) 6:30

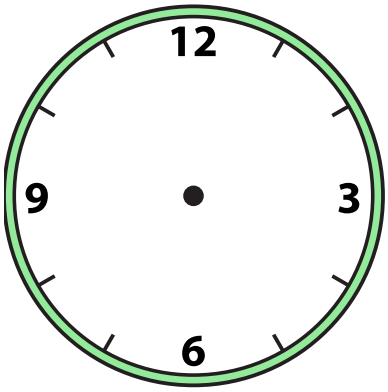

Creating Clocks Name: **Answer Key**

Draw the hour and minute hand on the clock so it represents the time shown.

1) 3:30

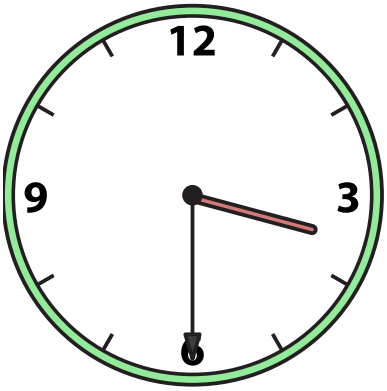

2) 5:30

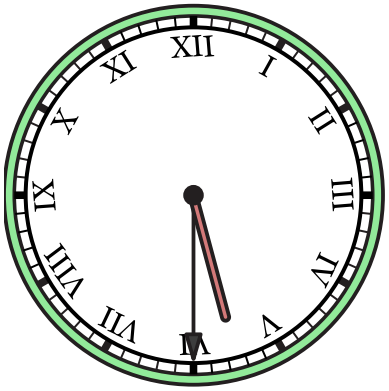

3) 3:00

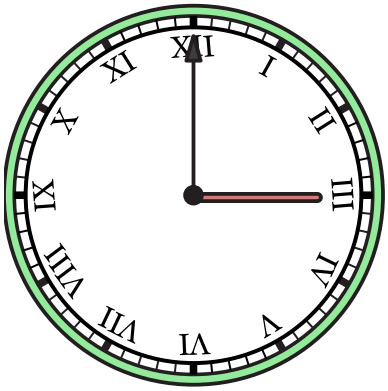

4) 7:00

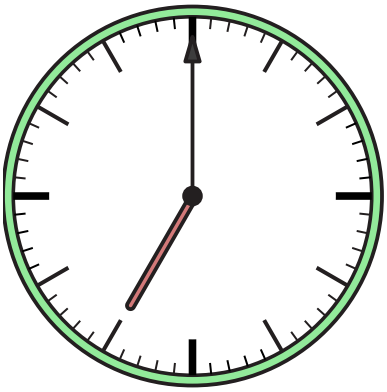

5)

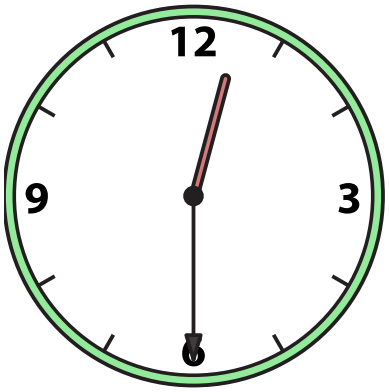

12:30

6) 4:30

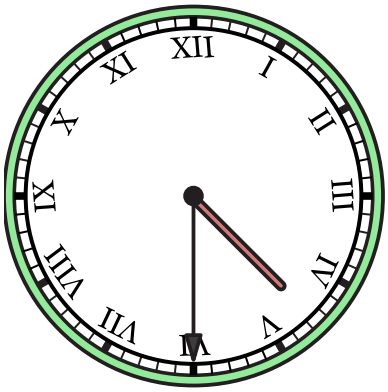

7) 5:00

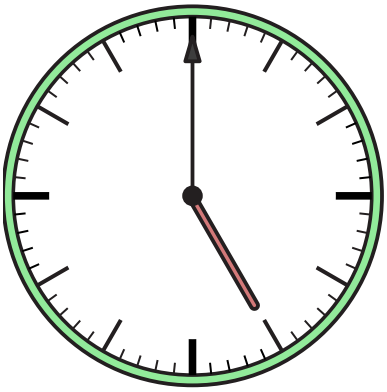

8) 9:00

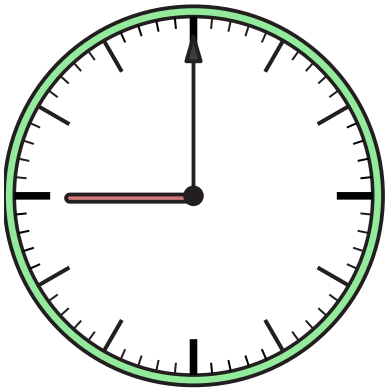

9) 6:30

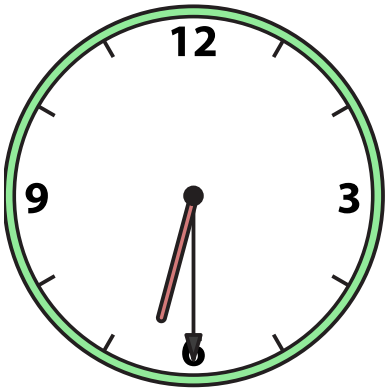

1-9	89	78	67	56	44	33	22	11	0