Creating Clocks Name:

Draw the hour and minute hand on the clock so it represents the time shown.

1) 2:00

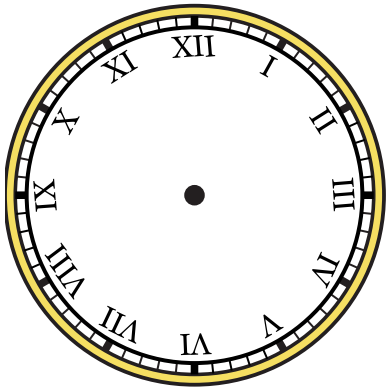

2)

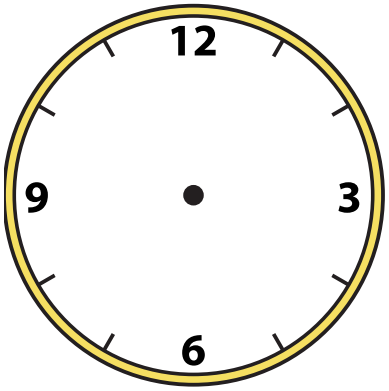

12:00

3) 9:15

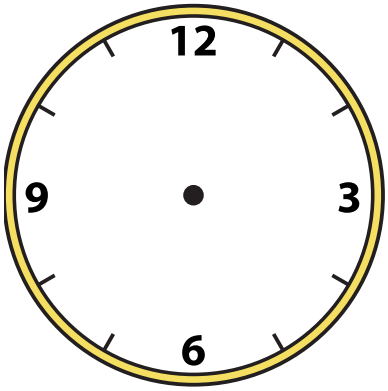

4) 1:30

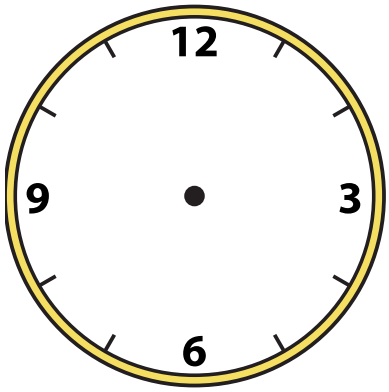

5) 9:45

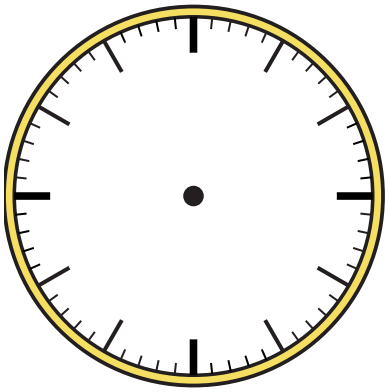

6) 5:00

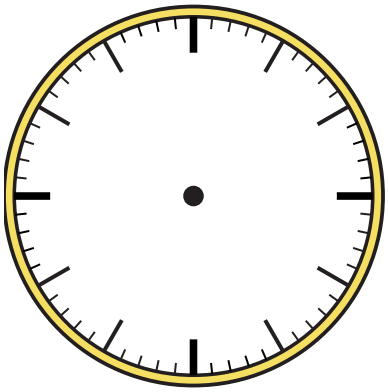

7)

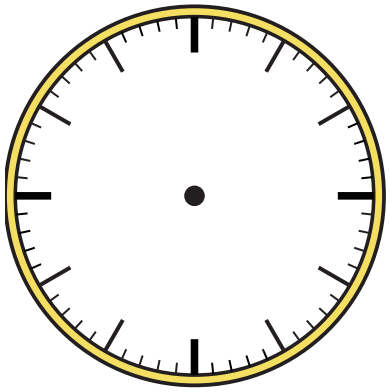

10:15

8)

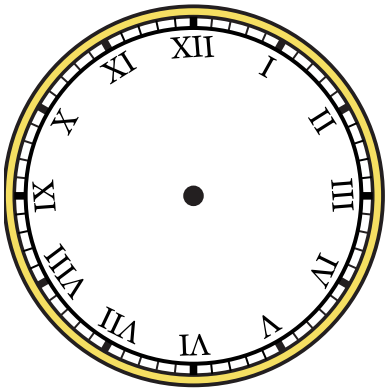

12:45

9) 2:30

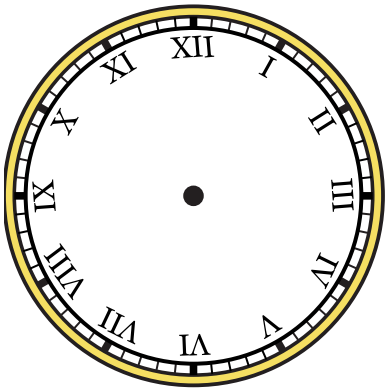

Creating Clocks

Name: **Answer Key**

Draw the hour and minute hand on the clock so it represents the time shown.

1) 2:00

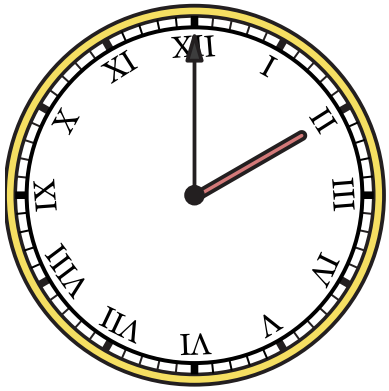

2)

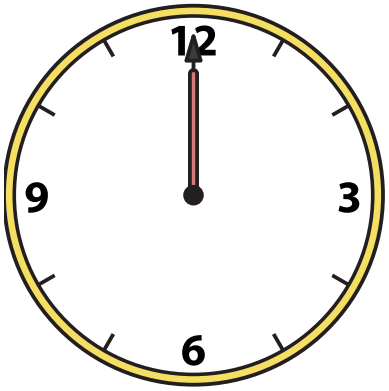

12:00

3) 9:15

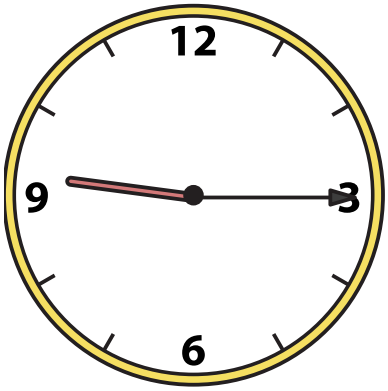

4) 1:30

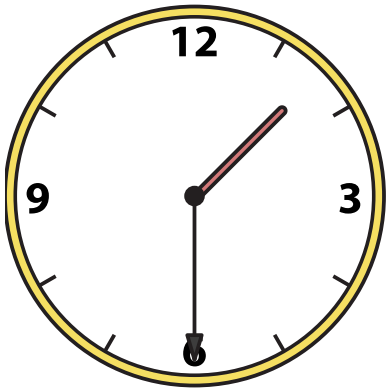

5) 9:45

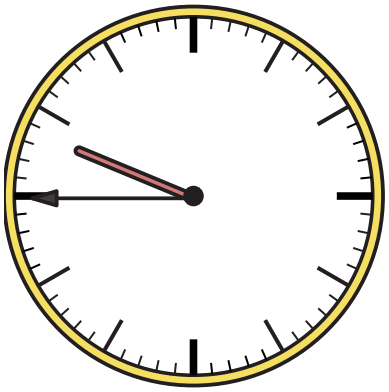

6) 5:00

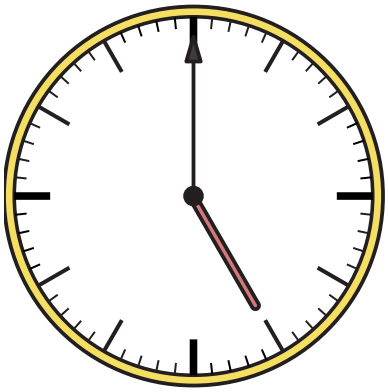

7)

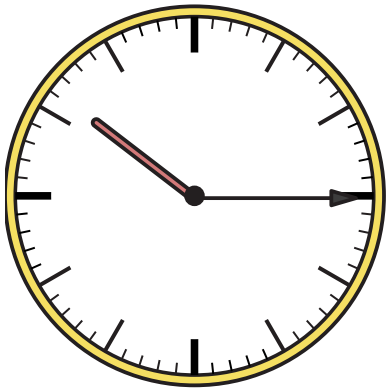

10:15

8)

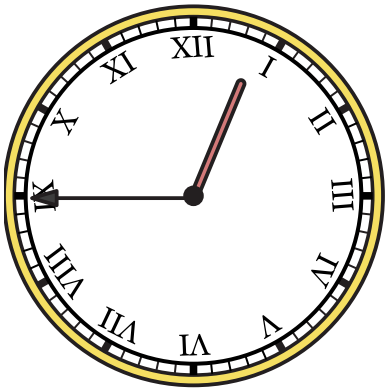

12:45

9) 2:30

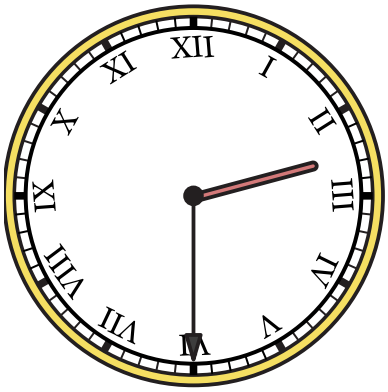