Drawing Scaled Rectangles Name:

Draw each rectangle to the scale shown and determine the new dimensions.

1)

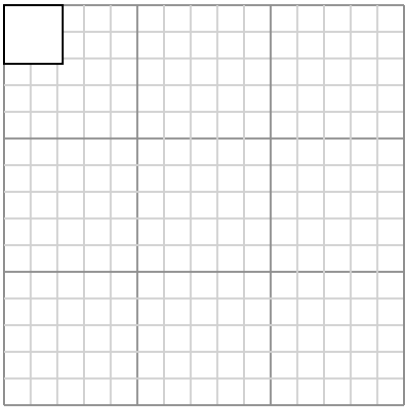

The rectangle below has the dimensions: 2.2×2.2

Create another rectangle that is scaled to 16 times the size of the current rectangle.

2)

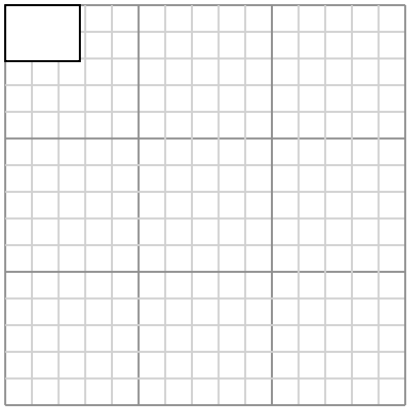

The rectangle below has the dimensions: 2.8×2.1

Create another rectangle that is scaled to 16 times the size of the current rectangle.

3)

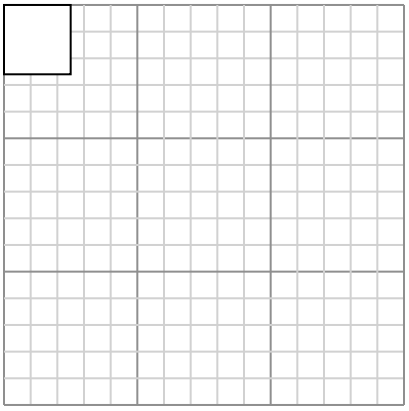

The rectangle below has the dimensions: 2.5×2.6

Create another rectangle that is scaled to 16 times the size of the current rectangle.

4)

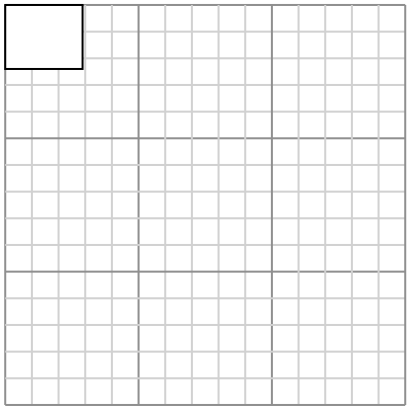

The rectangle below has the dimensions: 2.9×2.4

Create another rectangle that is scaled to 4 times the size of the current rectangle.

5)

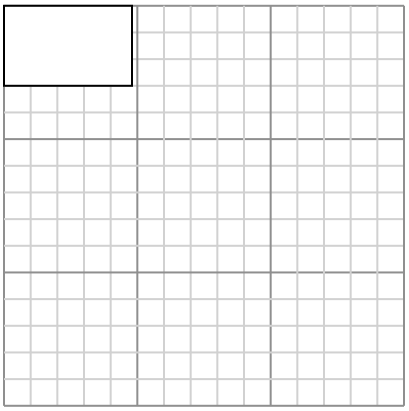

The rectangle below has the dimensions: 4.8×3

Create another rectangle that is scaled to 9 times the size of the current rectangle.

6)

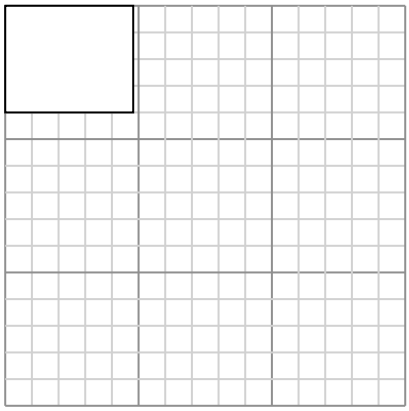

The rectangle below has the dimensions: 4.8×4

Create another rectangle that is scaled to 9 times the size of the current rectangle.

Answers

1. _____
2. _____
3. _____
4. _____
5. _____
6. _____

1-6	83	67	50	33	17	0

Drawing Scaled Rectangles

Name: **Answer Key**

Draw each rectangle to the scale shown and determine the new dimensions.

1)

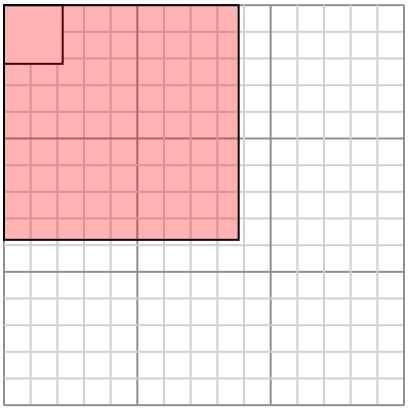

The rectangle below has the dimensions: 2.2×2.2

Create another rectangle that is scaled to 16 times the size of the current rectangle.

2)

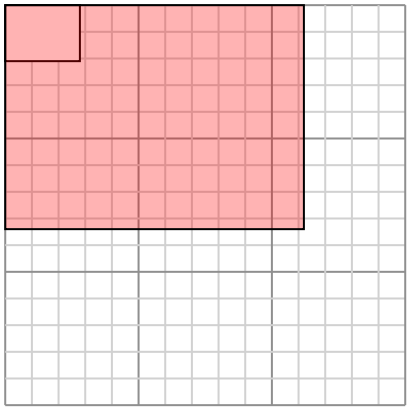

The rectangle below has the dimensions: 2.8×2.1

Create another rectangle that is scaled to 16 times the size of the current rectangle.

3)

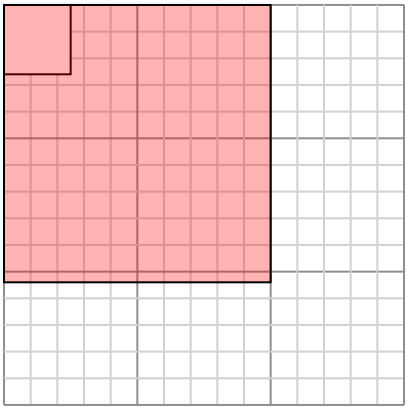

The rectangle below has the dimensions: 2.5×2.6

Create another rectangle that is scaled to 16 times the size of the current rectangle.

4)

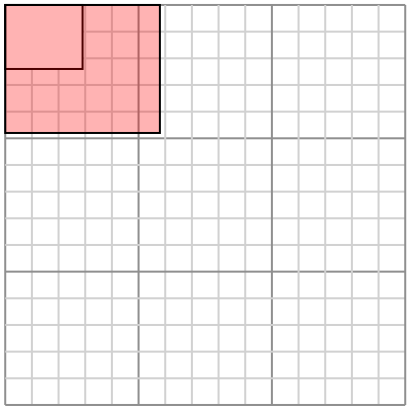

The rectangle below has the dimensions: 2.9×2.4

Create another rectangle that is scaled to 4 times the size of the current rectangle.

5)

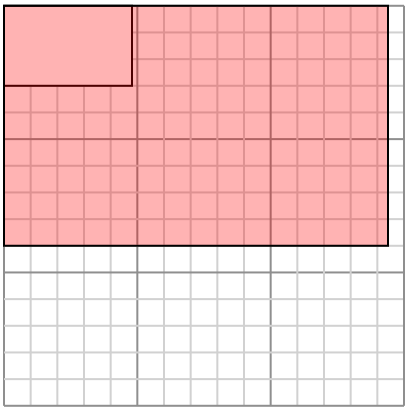

The rectangle below has the dimensions: 4.8×3

Create another rectangle that is scaled to 9 times the size of the current rectangle.

6)

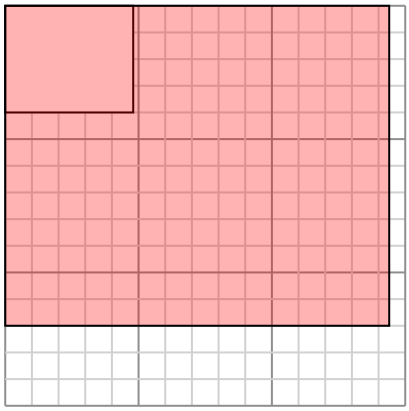

The rectangle below has the dimensions: 4.8×4

Create another rectangle that is scaled to 9 times the size of the current rectangle.

Answers

1. **8.8×8.8**
2. **11.2×8.4**
3. **10×10.4**
4. **5.8×4.8**
5. **14.4×9**
6. **14.4×12**

1-6	83	67	50	33	17	0