Using Double Numberlines for Ratios

Name:

Use the double numberline to solve the problems.

1)

A builder could get 6 sheets of sheetrock for $4. If he bought 42 sheets, how much money would he have spent?

heetrock

price

2)

A sloppy joe restaurant gave 3 napkins for every 6 items ordered. If someone bought 42 items, how many napkins should they get?

item

napkins

3)

On her MP3 player for every 6 pop song Janet had she also had 3 country song. If she has 18 pop songs on her MP3 player, how many country songs does she have?

pop

country

4)

A recipe call for 4 teaspoons of seasoning for every 10 batches of chicken. If you have 80 batches of chicken, how many teaspoons of seasoning will you need?

chicken

easoning

5)

A box of candy had 3 cherry pieces for every 6 lemon pieces. If the box had 18 lemon pieces, how many cherry pieces would there be?

lemon

cherry

6)

A store had a sale where you could get 8 bags of cashews for $9. If you wanted to buy 40 bags, how much would it cost?

cashews

price

7)

The ratio of boys to girls at the park was 4 to 7. If there were 24 boys, how many girls were there?

boys

girls

8)

At a school fundraiser for every 6 boxes of chocolate sold you earn 9 points. If you were to sell 60 boxes, how many points would you have earned?

boxes

points

Answers

1. _____
2. _____
3. _____
4. _____
5. _____
6. _____
7. _____
8. _____

1-8	88	75	63	50	38	25	13	0

Using Double Numberlines for Ratios

Name: **Answer Key**

Use the double numberline to solve the problems.

1)

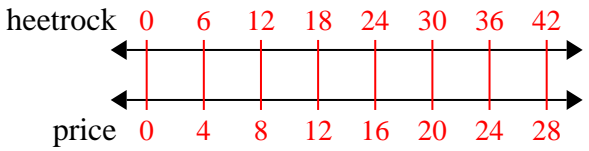

A builder could get 6 sheets of sheetrock for $4. If he bought 42 sheets, how much money would he have spent?

2)

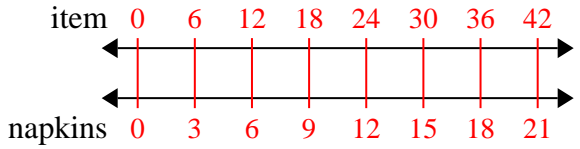

A sloppy joe restaurant gave 3 napkins for every 6 items ordered. If someone bought 42 items, how many napkins should they get?

3)

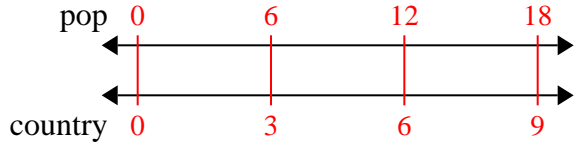

On her MP3 player for every 6 pop song Janet had she also had 3 country song. If she has 18 pop songs on her MP3 player, how many country songs does she have?

4)

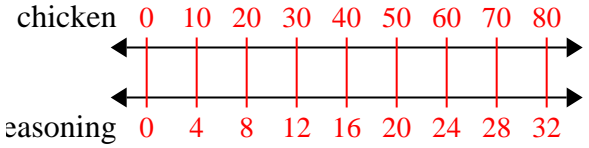

A recipe call for 4 teaspoons of seasoning for every 10 batches of chicken. If you have 80 batches of chicken, how many teaspoons of seasoning will you need?

5)

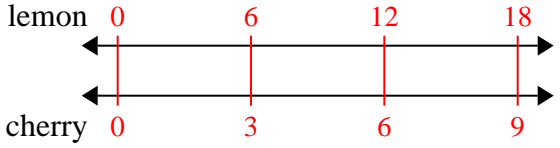

A box of candy had 3 cherry pieces for every 6 lemon pieces. If the box had 18 lemon pieces, how many cherry pieces would there be?

6)

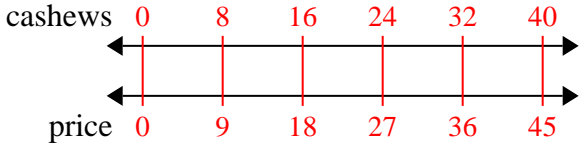

A store had a sale where you could get 8 bags of cashews for $9. If you wanted to buy 40 bags, how much would it cost?

7)

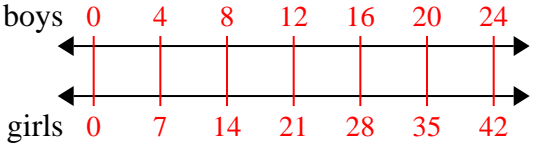

The ratio of boys to girls at the park was 4 to 7. If there were 24 boys, how many girls were there?

8)

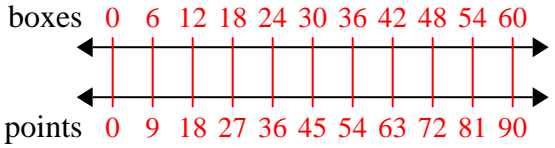

At a school fundraiser for every 6 boxes of chocolate sold you earn 9 points. If you were to sell 60 boxes, how many points would you have earned?

Answers

1. 28
2. 21
3. 9
4. 32
5. 9
6. 45
7. 42
8. 90

1-8	88	75	63	50	38	25	13	0