Using Double Numberlines for Ratios

Name:

Use the double numberline to solve the problems.

1) A movie theater put 2 cups of oil for every 3 batches of popcorn they made. After they had made 18 batches of popcorn, how much oil would they have used?

popcorn

oil

2) A builder could get 8 sheets of sheetrock for $4. If he bought 40 sheets, how much money would he have spent?

heetrock

price

3) A store had a sale where you could get 8 bags of cashews for $4. If you wanted to buy 64 bags, how much would it cost?

cashews

price

4) The ratio of boys to girls at the park was 4 to 8. If there were 36 boys, how many girls were there?

boys

girls

5) A recipe call for 10 teaspoons of seasoning for every 6 batches of chicken. If you have 12 batches of chicken, how many teaspoons of seasoning will you need?

chicken

easoning

6) A sloppy joe restaurant gave 10 napkins for every 6 items ordered. If someone bought 24 items, how many napkins should they get?

item

napkins

7) At a school fundraiser for every 6 boxes of chocolate sold you earn 8 points. If you were to sell 12 boxes, how many points would you have earned?

boxes

points

8) A box of candy had 4 cherry pieces for every 10 lemon pieces. If the box had 20 lemon pieces, how many cherry pieces would there be?

lemon

cherry

Answers

1. _____
2. _____
3. _____
4. _____
5. _____
6. _____
7. _____
8. _____

1-8	88	75	63	50	38	25	13	0

Using Double Numberlines for Ratios

Name: **Answer Key**

Use the double numberline to solve the problems.

1)

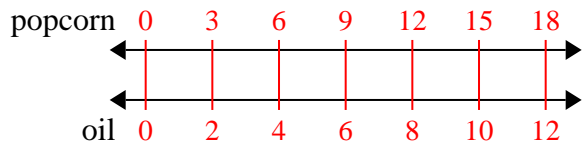

A movie theater put 2 cups of oil for every 3 batches of popcorn they made. After they had made 18 batches of popcorn, how much oil would they have used?

2)

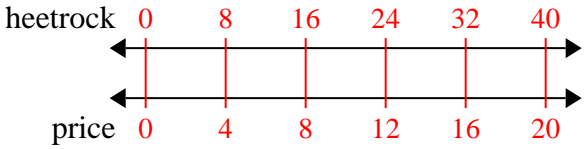

A builder could get 8 sheets of sheetrock for $4. If he bought 40 sheets, how much money would he have spent?

3)

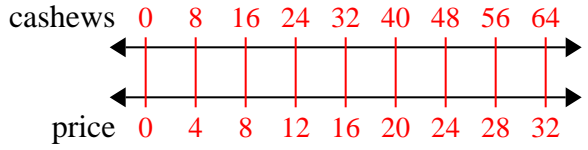

A store had a sale where you could get 8 bags of cashews for $4. If you wanted to buy 64 bags, how much would it cost?

4)

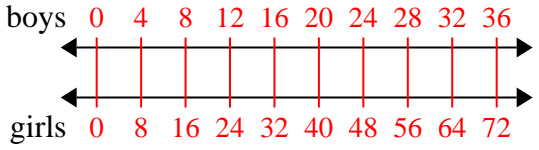

The ratio of boys to girls at the park was 4 to 8. If there were 36 boys, how many girls were there?

5)

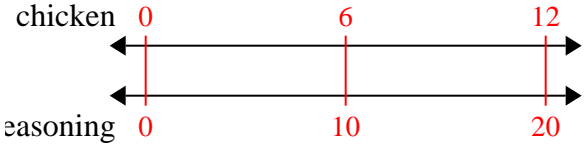

A recipe call for 10 teaspoons of seasoning for every 6 batches of chicken. If you have 12 batches of chicken, how many teaspoons of seasoning will you need?

6)

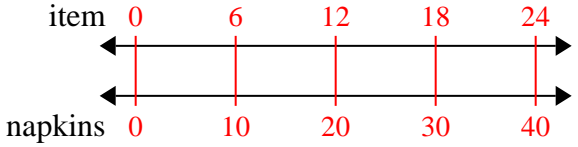

A sloppy joe restaurant gave 10 napkins for every 6 items ordered. If someone bought 24 items, how many napkins should they get?

7)

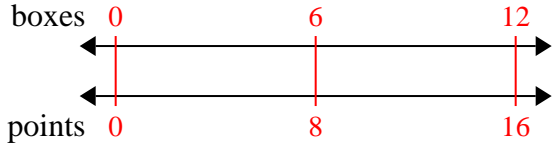

At a school fundraiser for every 6 boxes of chocolate sold you earn 8 points. If you were to sell 12 boxes, how many points would you have earned?

8)

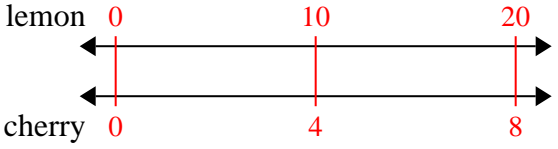

A box of candy had 4 cherry pieces for every 10 lemon pieces. If the box had 20 lemon pieces, how many cherry pieces would there be?

Answers

1. 12
2. 20
3. 32
4. 72
5. 20
6. 40
7. 16
8. 8

1-8	88	75	63	50	38	25	13	0