Using Double Numberlines for Ratios

Name:

Use the double numberline to solve the problems.

1) At a school fundraiser for every 6 boxes of chocolate sold you earn 4 points. If you were to sell 42 boxes, how many points would you have earned?

boxes

points

2) For every 9 cans George collected for recycling he earned 2 cents. After he collected 18 cans, how much money would he have earned?

cans

money

3) A store had a sale where you could get 2 bags of cashews for $3. If you wanted to buy 8 bags, how much would it cost?

cashews

price

4) A movie theater put 4 cups of oil for every 8 batches of popcorn they made. After they had made 40 batches of popcorn, how much oil would they have used?

popcorn

oil

5) In a video game for every 8 enemies defeat, you earned 9 points. If you defeated 56 enemies, how many points would you have earned?

enemies

points

6) The ratio of boys to girls at the park was 6 to 2. If there were 60 boys, how many girls were there?

boys

girls

7) A box of candy had 2 cherry pieces for every 6 lemon pieces. If the box had 36 lemon pieces, how many cherry pieces would there be?

lemon

cherry

8) A builder could get 2 sheets of sheetrock for $9. If he bought 20 sheets, how much money would he have spent?

heetrock

price

Answers

1. _____
2. _____
3. _____
4. _____
5. _____
6. _____
7. _____
8. _____

1-8	88	75	63	50	38	25	13	0

Using Double Numberlines for Ratios

Name: **Answer Key**

Use the double numberline to solve the problems.

1)

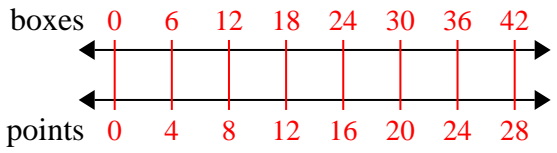

At a school fundraiser for every 6 boxes of chocolate sold you earn 4 points. If you were to sell 42 boxes, how many points would you have earned?

2)

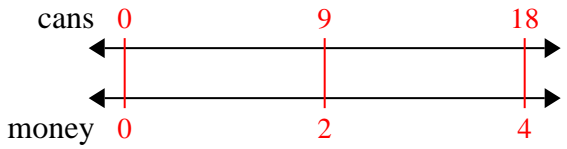

For every 9 cans George collected for recycling he earned 2 cents. After he collected 18 cans, how much money would he have earned?

3)

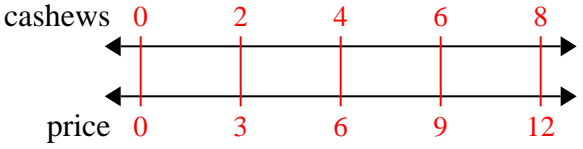

A store had a sale where you could get 2 bags of cashews for $3. If you wanted to buy 8 bags, how much would it cost?

4)

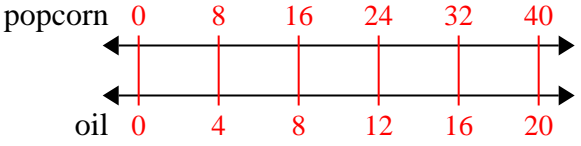

A movie theater put 4 cups of oil for every 8 batches of popcorn they made. After they had made 40 batches of popcorn, how much oil would they have used?

5)

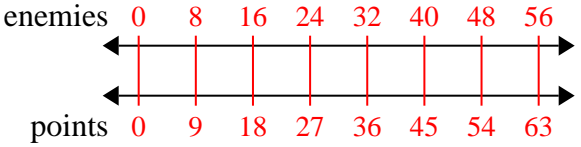

In a video game for every 8 enemies defeat, you earned 9 points. If you defeated 56 enemies, how many points would you have earned?

6)

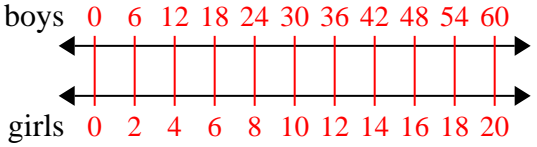

The ratio of boys to girls at the park was 6 to 2. If there were 60 boys, how many girls were there?

7)

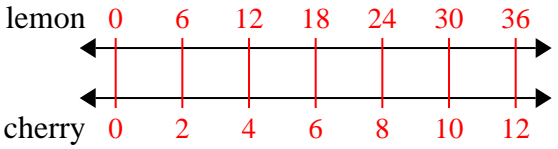

A box of candy had 2 cherry pieces for every 6 lemon pieces. If the box had 36 lemon pieces, how many cherry pieces would there be?

8)

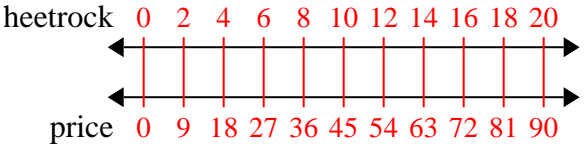

A builder could get 2 sheets of sheetrock for $9. If he bought 20 sheets, how much money would he have spent?

Answers

1. 28
2. 4
3. 12
4. 20
5. 63
6. 20
7. 12
8. 90

1-8	88	75	63	50	38	25	13	0