Determining Spinner Percent Chance

Name:

Solve each problem. Round your answer to the nearest tenth.

1)

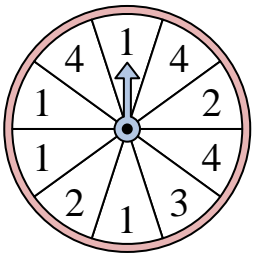

The spinner has a _____% chance of landing on a 1.

2)

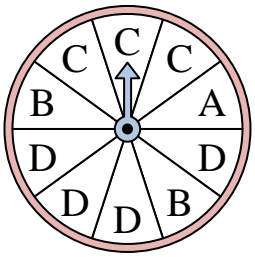

The spinner has a _____% chance of landing on a B.

3)

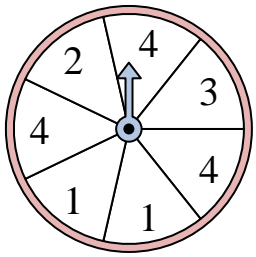

The spinner has a _____% chance of landing on a 4.

4)

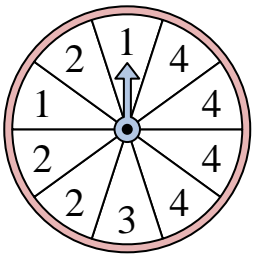

The spinner has a _____% chance of landing on a 1.

5)

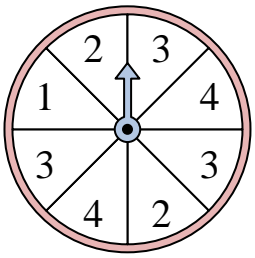

The spinner has a _____% chance of landing on a 2.

6)

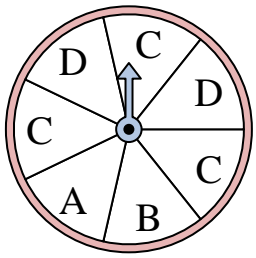

The spinner has a _____% chance of landing on a D.

7)

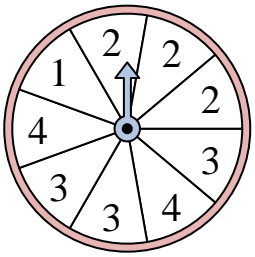

The spinner has a _____% chance of landing on a 4.

8)

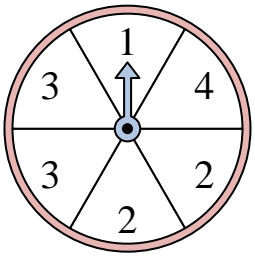

The spinner has a _____% chance of landing on a 3.

9)

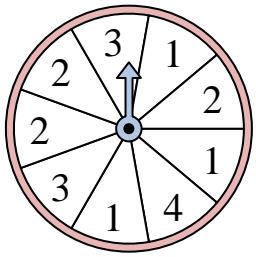

The spinner has a _____% chance of landing on a 2.

10)

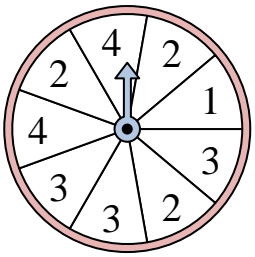

The spinner has a _____% chance of landing on a 4.

11)

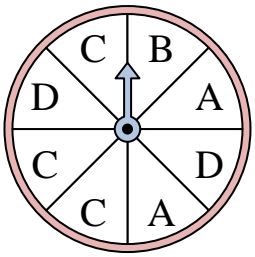

The spinner has a _____% chance of landing on a C.

12)

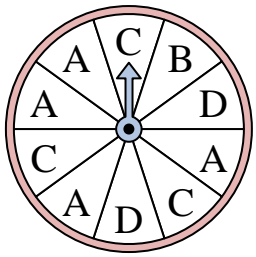

The spinner has a _____% chance of landing on a C.

Answers

1. _____
2. _____
3. _____
4. _____
5. _____
6. _____
7. _____
8. _____
9. _____
10. _____
11. _____
12. _____

1-10	92	83	75	67	58	50	42	33	25	17
11-12	8	0								

Determining Spinner Percent Chance

Name: **Answer Key**

Solve each problem. Round your answer to the nearest tenth.

1)

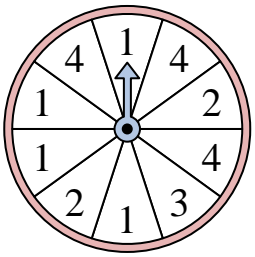

The spinner has a _____% chance of landing on a 1.

2)

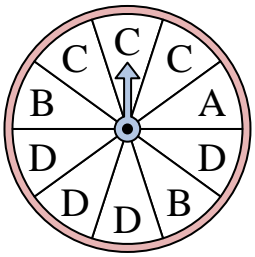

The spinner has a _____% chance of landing on a B.

3)

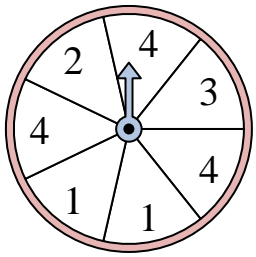

The spinner has a _____% chance of landing on a 4.

4)

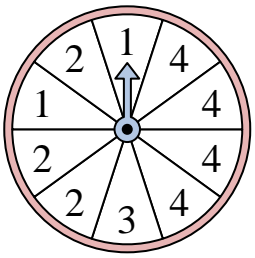

The spinner has a _____% chance of landing on a 1.

5)

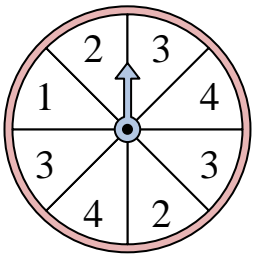

The spinner has a _____% chance of landing on a 2.

6)

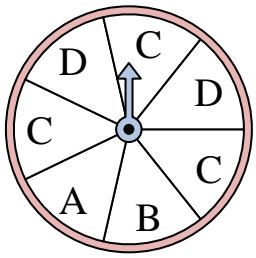

The spinner has a _____% chance of landing on a D.

7)

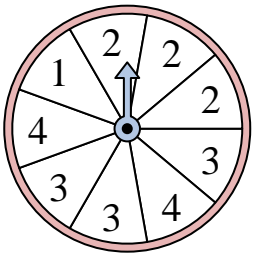

The spinner has a _____% chance of landing on a 4.

8)

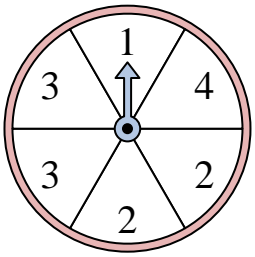

The spinner has a _____% chance of landing on a 3.

9)

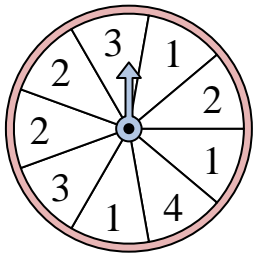

The spinner has a _____% chance of landing on a 2.

10)

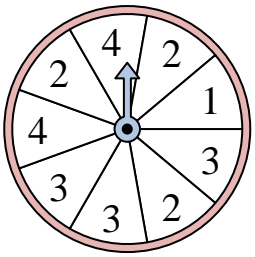

The spinner has a _____% chance of landing on a 4.

11)

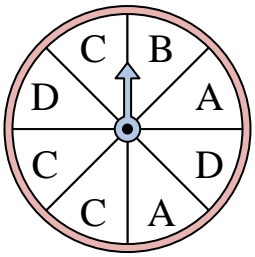

The spinner has a _____% chance of landing on a C.

12)

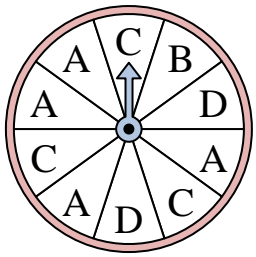

The spinner has a _____% chance of landing on a C.

Answers

1. 40
2. 20
3. 42.9
4. 20
5. 25
6. 28.6
7. 22.2
8. 33.3
9. 33.3
10. 22.2
11. 37.5
12. 30

1-10	92	83	75	67	58	50	42	33	25	17
11-12	8	0								