Translate each shape as described.

1)

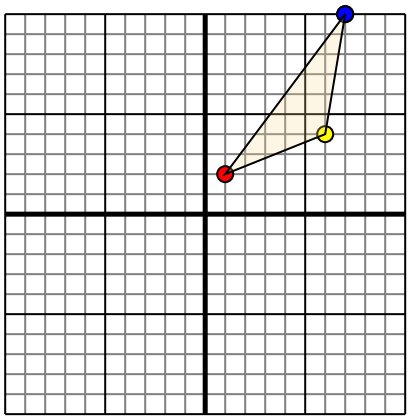

The shape above has the following coordinates:

A. (1,2)

B. (6,4)

C. (7,10)

Move the shape 5 units left and 7 units down.

2)

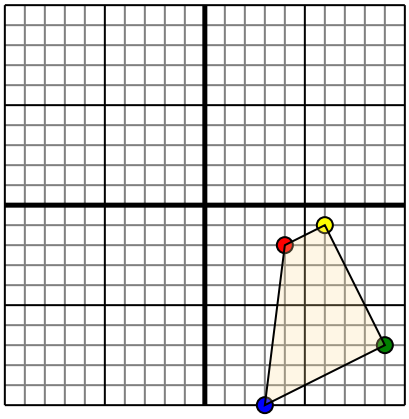

The shape above has the following coordinates:

A. (4,-2)

B. (6,-1)

C. (9,-7)

D. (3,-10)

Move the shape 3 units left and 6 units up.

3)

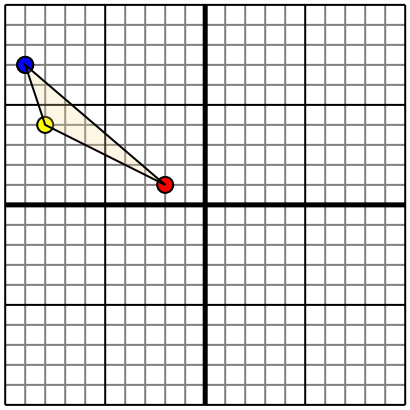

The shape above has the following coordinates:

A. (-2,1)

B. (-8,4)

C. (-9,7)

Move the shape 9 units right and 6 units down.

4)

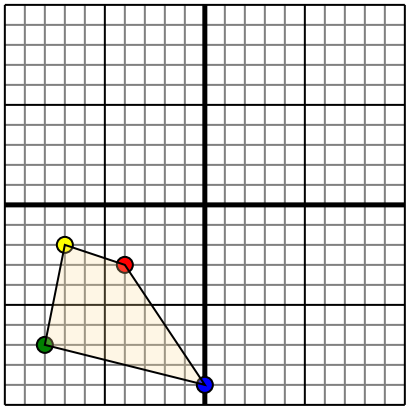

The shape above has the following coordinates:

A. (-4,-3)

B. (-7,-2)

C. (-8,-7)

D. (0,-9)

Move the shape 5 units right and 3 units up.

Answers

1. ___ ___ ___ Graph

2. ___ ___ ___ ___ Graph

3. ___ ___ ___ Graph

4. ___ ___ ___ ___ Graph

1-4	75	50	25	0

Translate each shape as described.

1)

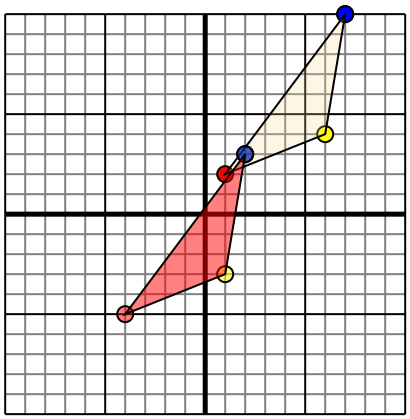

The shape above has the following coordinates:

A. (1,2)

B. (6,4)

C. (7,10)

Move the shape 5 units left and 7 units down.

2)

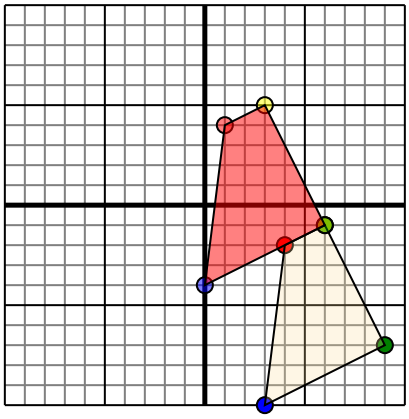

The shape above has the following coordinates:

A. (4,-2)

B. (6,-1)

C. (9,-7)

D. (3,-10)

Move the shape 3 units left and 6 units up.

3)

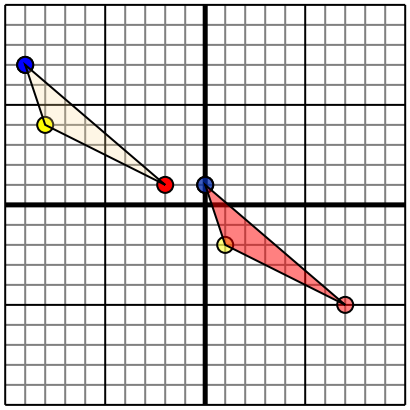

The shape above has the following coordinates:

A. (-2,1)

B. (-8,4)

C. (-9,7)

Move the shape 9 units right and 6 units down.

4)

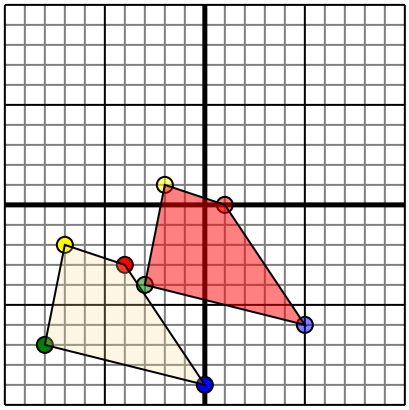

The shape above has the following coordinates:

A. (-4,-3)

B. (-7,-2)

C. (-8,-7)

D. (0,-9)

Move the shape 5 units right and 3 units up.

Answers

1. -4,-5 1,-3 2,3 Graph
2. 1,4 3,5 6,-1 0,-4 Graph
3. 7,-5 1,-2 0,1 Graph
4. 1,0 -2,1 -3,-4 5,-6 Graph

1-4	75	50	25	0