Rotate each shape as described.

1)

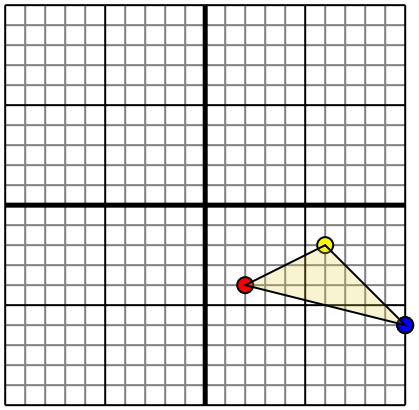

The shape above has the following coordinates:

A. (2,-4)

B. (6,-2)

C. (10,-6)

Rotate the shape 90° counter-clockwise.

2)

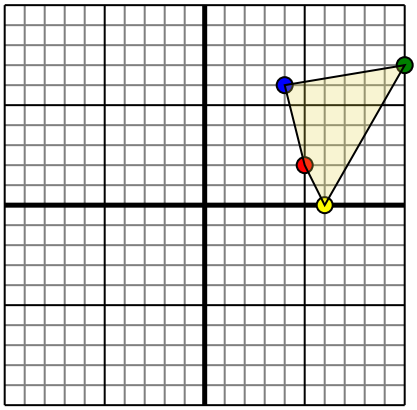

The shape above has the following coordinates:

A. (5,2)

B. (6,0)

C. (10,7)

D. (4,6)

Rotate the shape 90° counter-clockwise.

3)

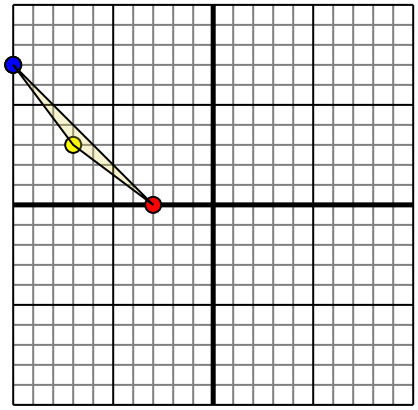

The shape above has the following coordinates:

A. (-3,0)

B. (-7,3)

C. (-10,7)

Rotate the shape 180° clockwise.

4)

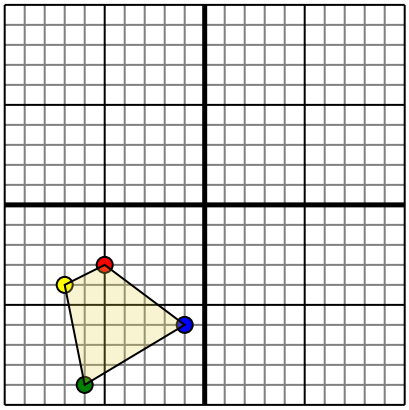

The shape above has the following coordinates:

A. (-5,-3)

B. (-7,-4)

C. (-6,-9)

D. (-1,-6)

Rotate the shape 270° clockwise.

Answers

1. ____ ____ ____ Graph

2. ____ ____ ____ ____ Graph

3. ____ ____ ____ Graph

4. ____ ____ ____ ____ Graph

1-4	75	50	25	0

Rotating on a Coordinate Plane

Name: **Answer Key**

Rotate each shape as described.

1)

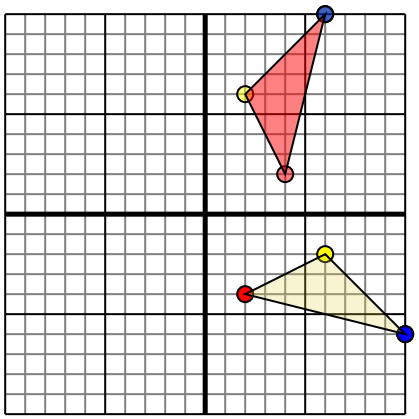

The shape above has the following coordinates:

A. (2,-4)

B. (6,-2)

C. (10,-6)

Rotate the shape 90° counter-clockwise.

2)

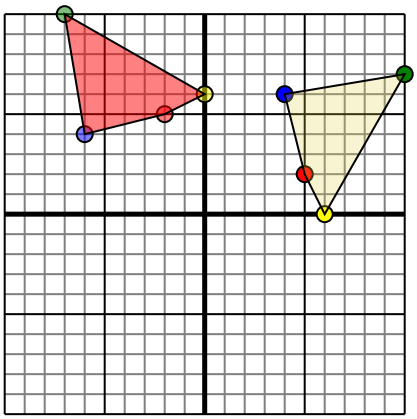

The shape above has the following coordinates:

A. (5,2)

B. (6,0)

C. (10,7)

D. (4,6)

Rotate the shape 90° counter-clockwise.

3)

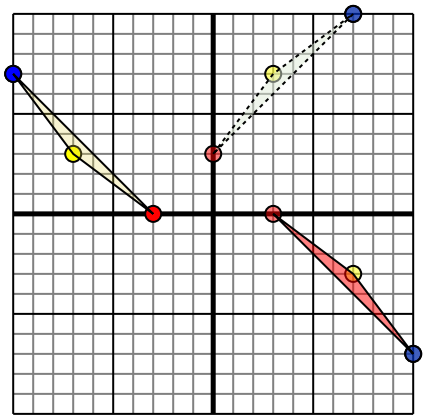

The shape above has the following coordinates:

A. (-3,0)

B. (-7,3)

C. (-10,7)

Rotate the shape 180° clockwise.

4)

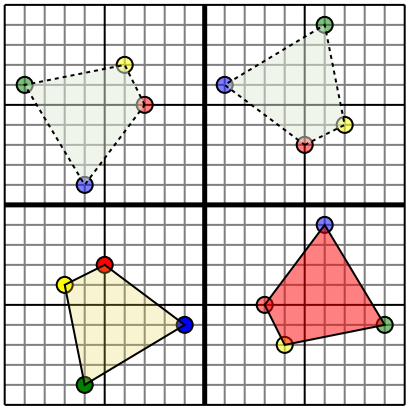

The shape above has the following coordinates:

A. (-5,-3)

B. (-7,-4)

C. (-6,-9)

D. (-1,-6)

Rotate the shape 270° clockwise.

Answers

1. 4,2 2,6 6,10 Graph
2. -2,5 0,6 -7,10 -6,4 Graph
3. 3,0 7,-3 10,-7 Graph
4. 3,-5 4,-7 9,-6 6,-1 Graph

1-4	75	50	25	0