Reading Coordinate Planes

Name:

Determine which coordinate plane answers each question.

A.

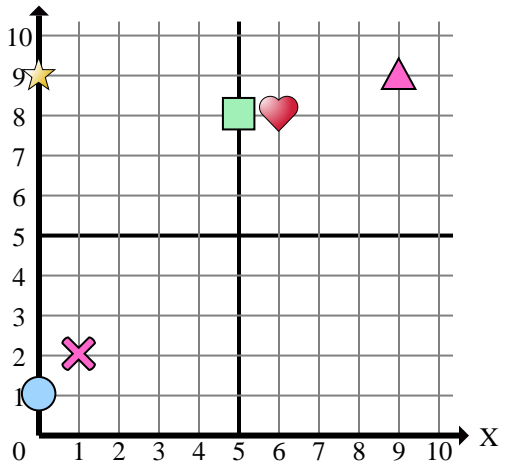

B.

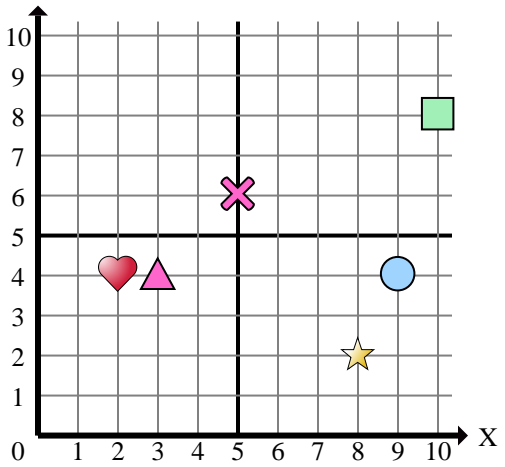

C.

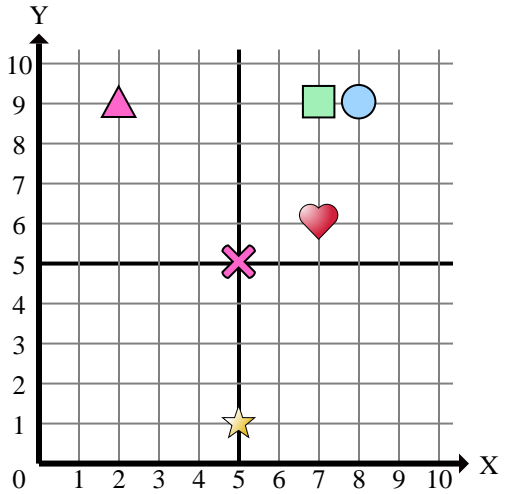

D.

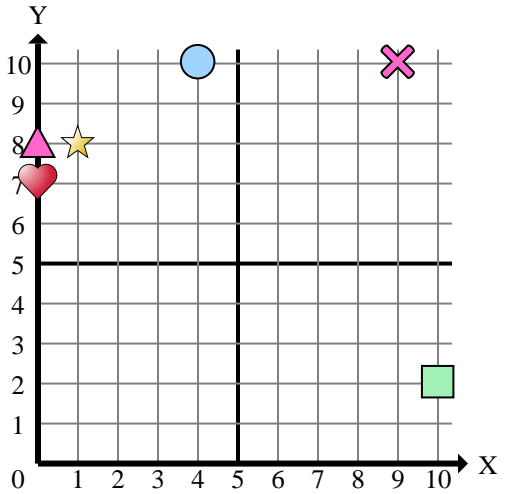

1) Which coordinate plane has a shape at (7 , 6)?

2) Which coordinate plane has a shape at (6 , 8)?

3) Which coordinate plane has a shape at (5 , 1)?

4) Which coordinate plane has a shape at (2 , 9)?

5) Which coordinate plane has a shape at (9 , 10)?

6) Which coordinate plane has a shape at (3 , 4)?

7) Which coordinate plane has a shape at (0 , 8)?

8) Which coordinate plane has a shape at (5 , 8)?

9) Which coordinate plane has a shape at (9 , 4)?

10) Which coordinate plane has a shape at (7 , 9)?

11) Which coordinate plane has a shape at (0 , 7)?

12) Which coordinate plane has a shape at (10 , 2)?

13) Which coordinate plane has a shape at (4 , 10)?

14) Which coordinate plane has a shape at (10 , 8)?

15) Which coordinate plane has a shape at (9 , 9)?

Answers

1. _____
2. _____
3. _____
4. _____
5. _____
6. _____
7. _____
8. _____
9. _____
10. _____
11. _____
12. _____
13. _____
14. _____
15. _____

1-10	93	87	80	73	67	60	53	47	40	33
11-15	27	20	13	7	0					

Reading Coordinate Planes

Name: **Answer Key**

Determine which coordinate plane answers each question.

A.

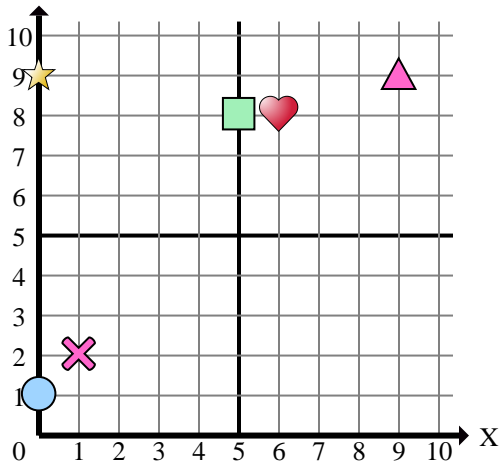

B.

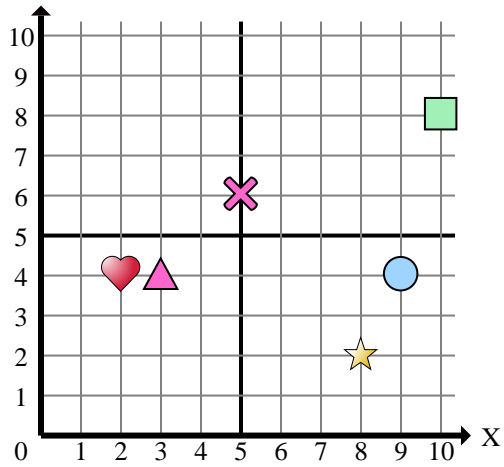

C.

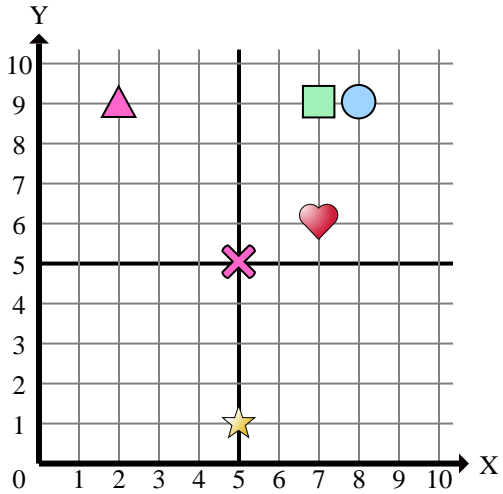

D.

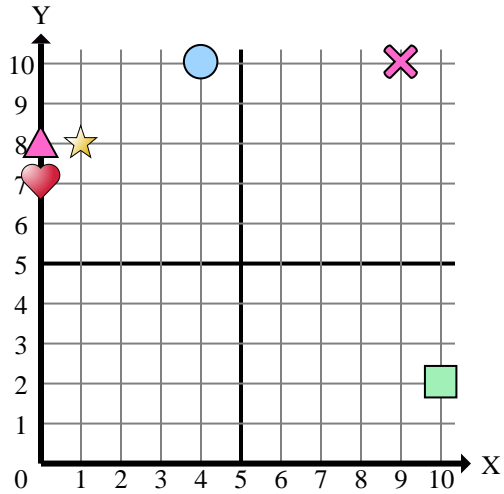

1) Which coordinate plane has a shape at (7 , 6)?

2) Which coordinate plane has a shape at (6 , 8)?

3) Which coordinate plane has a shape at (5 , 1)?

4) Which coordinate plane has a shape at (2 , 9)?

5) Which coordinate plane has a shape at (9 , 10)?

6) Which coordinate plane has a shape at (3 , 4)?

7) Which coordinate plane has a shape at (0 , 8)?

8) Which coordinate plane has a shape at (5 , 8)?

9) Which coordinate plane has a shape at (9 , 4)?

10) Which coordinate plane has a shape at (7 , 9)?

11) Which coordinate plane has a shape at (0 , 7)?

12) Which coordinate plane has a shape at (10 , 2)?

13) Which coordinate plane has a shape at (4 , 10)?

14) Which coordinate plane has a shape at (10 , 8)?

15) Which coordinate plane has a shape at (9 , 9)?

Answers

1. C
2. A
3. C
4. C
5. D
6. B
7. D
8. A
9. B
10. C
11. D
12. D
13. D
14. B
15. A

1-10	93	87	80	73	67	60	53	47	40	33
11-15	27	20	13	7	0					