Reading Coordinate Planes Name:

Determine which coordinate plane answers each question.

A.

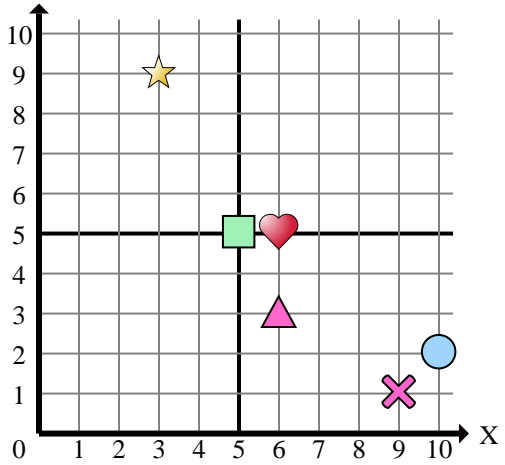

B.

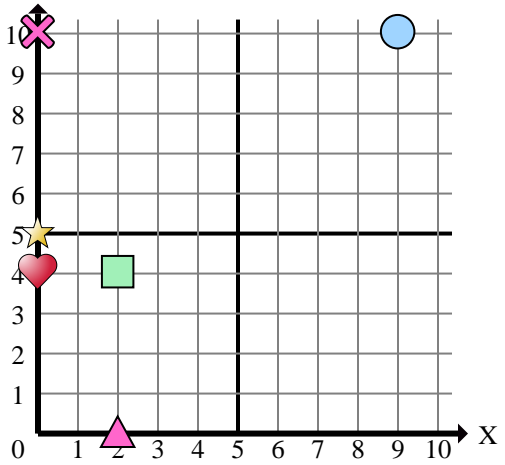

C.

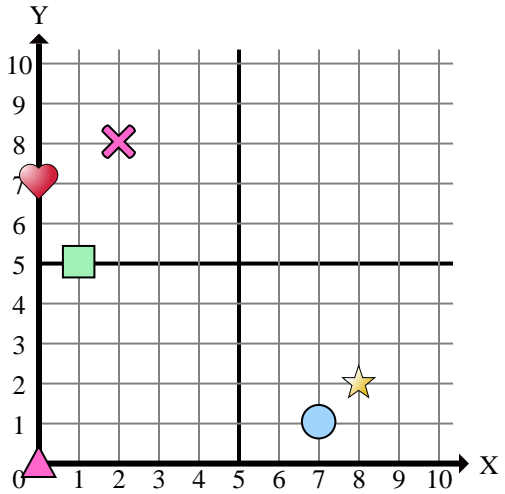

D.

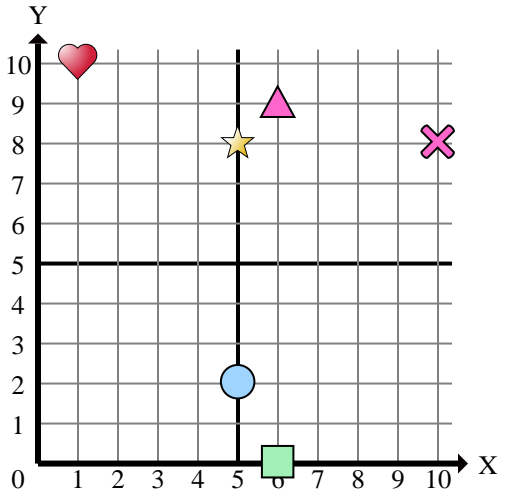

1) Which coordinate plane has a shape at (0 , 5)?

2) Which coordinate plane has a shape at (2 , 0)?

3) Which coordinate plane has a shape at (5 , 5)?

4) Which coordinate plane has a shape at (3 , 9)?

5) Which coordinate plane has a shape at (0 , 7)?

6) Which coordinate plane has a shape at (6 , 9)?

7) Which coordinate plane has a shape at (6 , 5)?

8) Which coordinate plane has a shape at (8 , 2)?

9) Which coordinate plane has a shape at (5 , 8)?

10) Which coordinate plane has a shape at (9 , 10)?

11) Which coordinate plane has a shape at (0 , 0)?

12) Which coordinate plane has a shape at (2 , 4)?

13) Which coordinate plane has a shape at (0 , 10)?

14) Which coordinate plane has a shape at (6 , 0)?

15) Which coordinate plane has a shape at (10 , 8)?

Answers

1. _____
2. _____
3. _____
4. _____
5. _____
6. _____
7. _____
8. _____
9. _____
10. _____
11. _____
12. _____
13. _____
14. _____
15. _____

1-10	93	87	80	73	67	60	53	47	40	33
11-15	27	20	13	7	0					

Reading Coordinate Planes

Name: **Answer Key**

Determine which coordinate plane answers each question.

A.

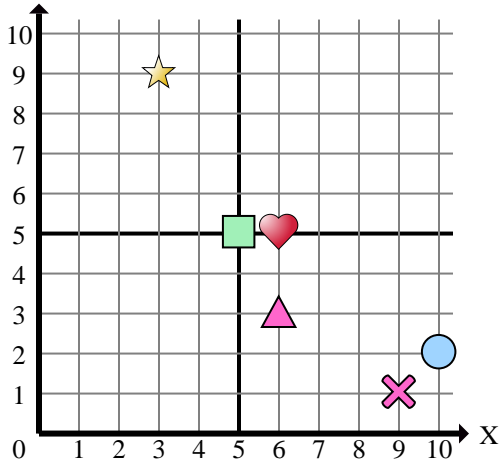

B.

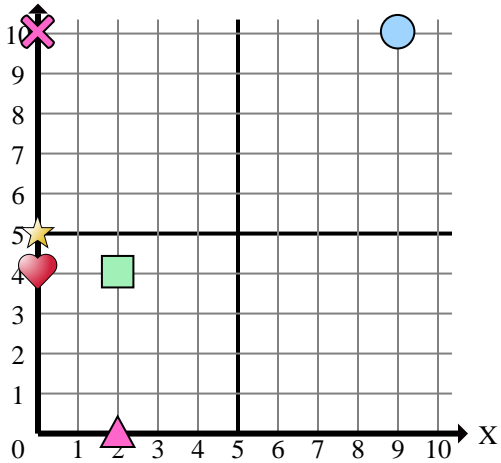

C.

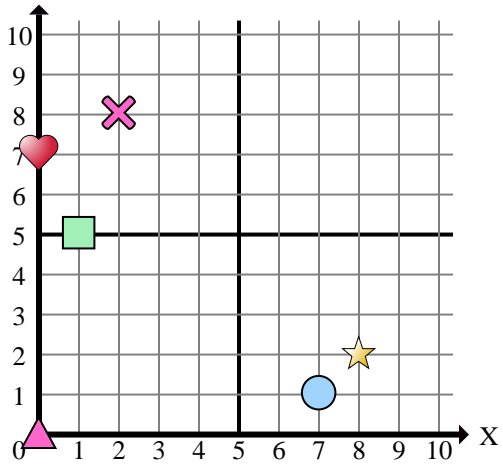

D.

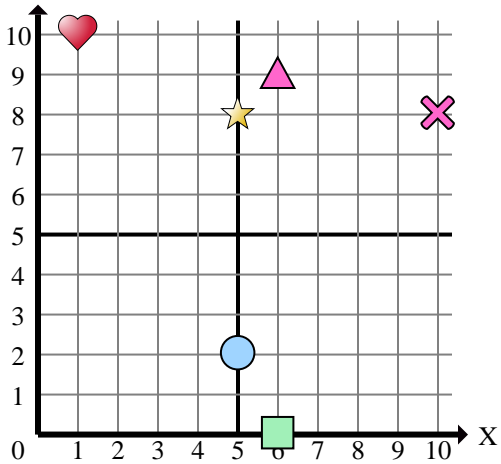

1) Which coordinate plane has a shape at (0 , 5)?

2) Which coordinate plane has a shape at (2 , 0)?

3) Which coordinate plane has a shape at (5 , 5)?

4) Which coordinate plane has a shape at (3 , 9)?

5) Which coordinate plane has a shape at (0 , 7)?

6) Which coordinate plane has a shape at (6 , 9)?

7) Which coordinate plane has a shape at (6 , 5)?

8) Which coordinate plane has a shape at (8 , 2)?

9) Which coordinate plane has a shape at (5 , 8)?

10) Which coordinate plane has a shape at (9 , 10)?

11) Which coordinate plane has a shape at (0 , 0)?

12) Which coordinate plane has a shape at (2 , 4)?

13) Which coordinate plane has a shape at (0 , 10)?

14) Which coordinate plane has a shape at (6 , 0)?

15) Which coordinate plane has a shape at (10 , 8)?

Answers

1. B
2. B
3. A
4. A
5. C
6. D
7. A
8. C
9. D
10. B
11. C
12. B
13. B
14. D
15. D

1-10	93	87	80	73	67	60	53	47	40	33
11-15	27	20	13	7	0					