Partitioning and Labeling Numberline Fractions

Name:

Solve each problem.

1)

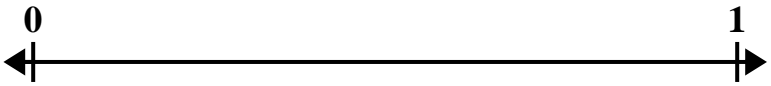

Partition into 4 equal pieces and label each partition.

2)

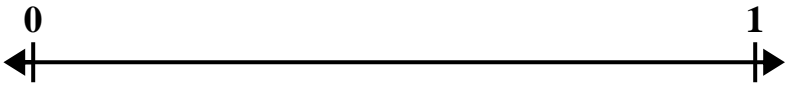

Partition into 8 equal pieces and label each partition.

3)

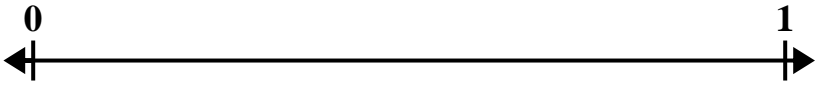

Partition into 6 equal pieces and label each partition.

4)

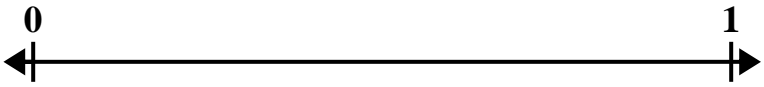

Partition into 3 equal pieces and label each partition.

5)

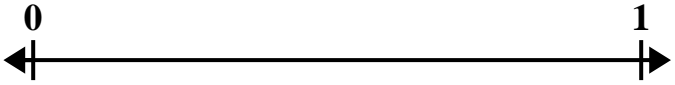

Partition into 2 equal pieces and label each partition.

Partitioning and Labeling Numberline Fractions Name: **Answer Key**

Solve each problem.

1)

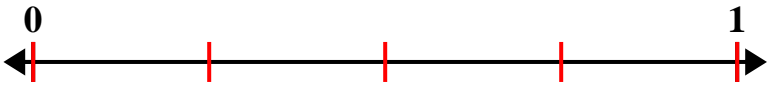

Partition into 4 equal pieces and label each partition.

2)

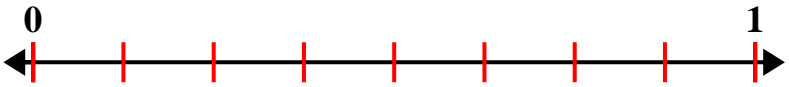

Partition into 8 equal pieces and label each partition.

3)

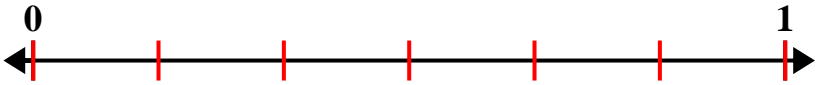

Partition into 6 equal pieces and label each partition.

4)

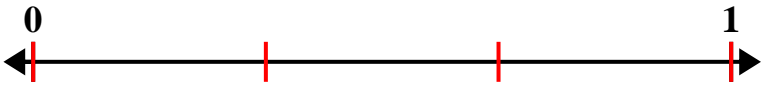

Partition into 3 equal pieces and label each partition.

5)

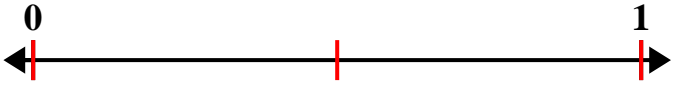

Partition into 2 equal pieces and label each partition.