# Dividing Unit Fractions with a Numberline

Name:

**Use the numberline to solve each problem. The first is marked for you.**

**1)**

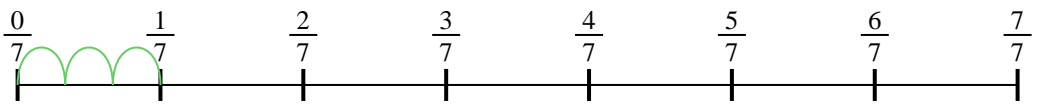

$\frac{1}{7} \div 3$

**2)**

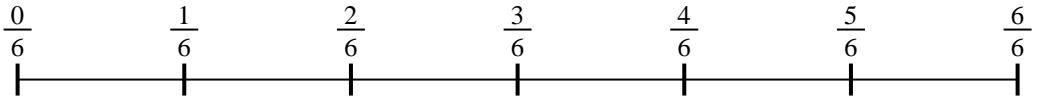

$\frac{1}{6} \div 5$

**3)**

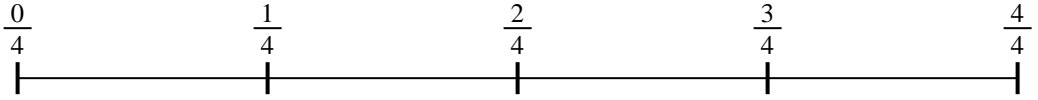

$\frac{1}{4} \div 3$

**4)**

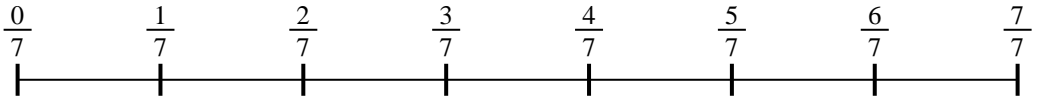

$\frac{1}{7} \div 2$

**5)**

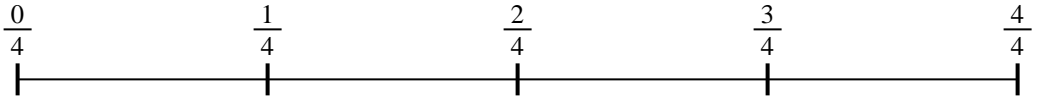

$\frac{1}{4} \div 5$

**6)**

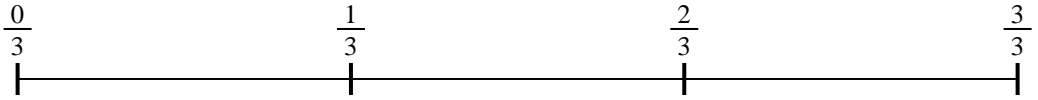

$\frac{1}{3} \div 6$

**7)**

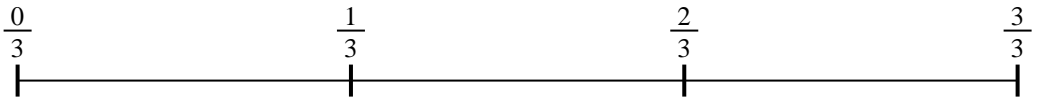

$\frac{1}{3} \div 4$

**8)**

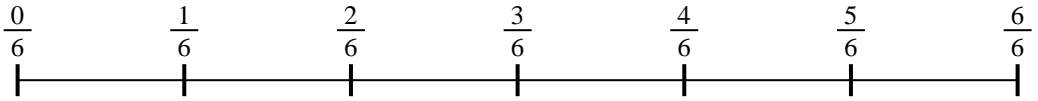

$\frac{1}{6} \div 3$

**9)**

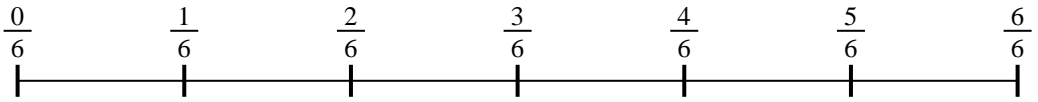

$\frac{1}{6} \div 2$

## Answers

1. _____
2. _____
3. _____
4. _____
5. _____
6. _____
7. _____
8. _____
9. _____



| 1-9 | 89 | 78 | 67 | 56 | 44 | 33 | 22 | 11 | 0 |
|---|---|---|---|---|---|---|---|---|---|

Dividing Unit Fractions with a Numberline Name: **Answer Key**

**Use the numberline to solve each problem. The first is marked for you.**

**1)**

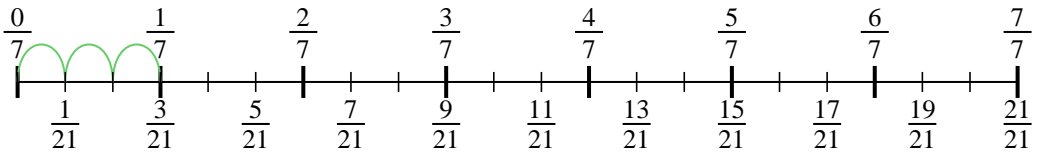

$\frac{1}{7} \div 3$

**2)**

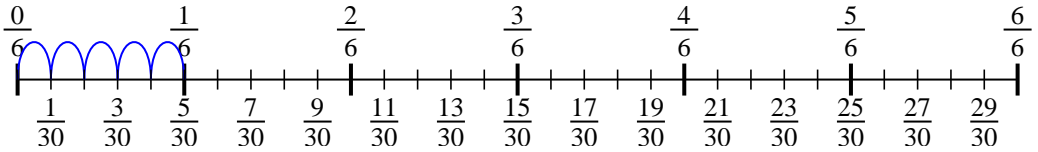

$\frac{1}{6} \div 5$

**3)**

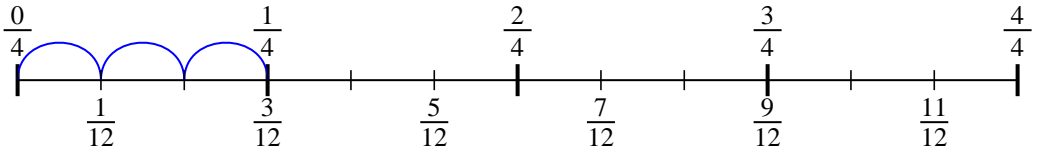

$\frac{1}{4} \div 3$

**4)**

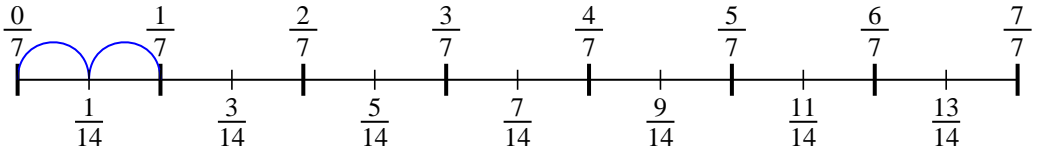

$\frac{1}{7} \div 2$

**5)**

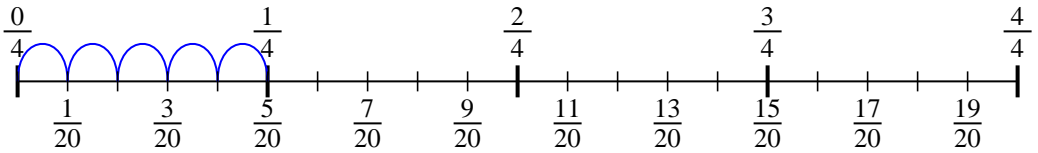

$\frac{1}{4} \div 5$

**6)**

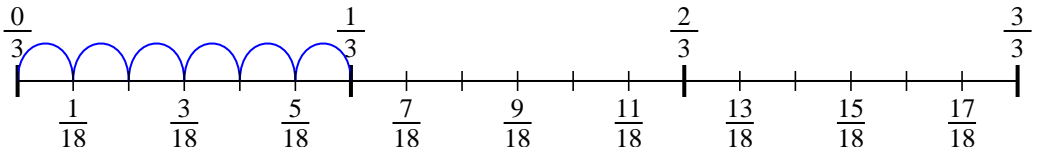

$\frac{1}{3} \div 6$

**7)**

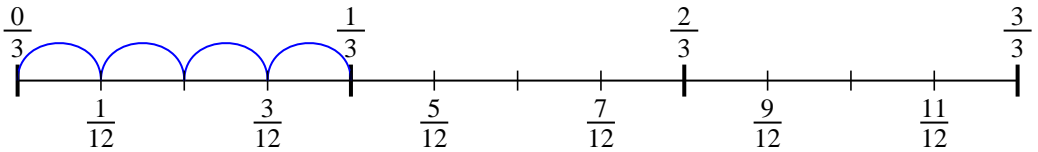

$\frac{1}{3} \div 4$

**8)**

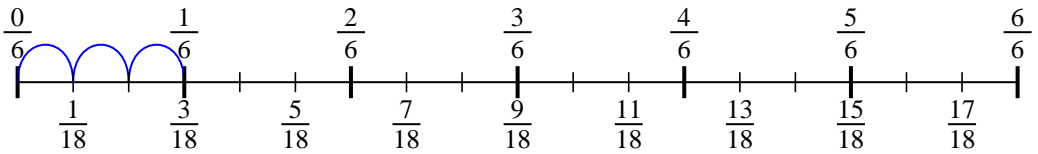

$\frac{1}{6} \div 3$

**9)**

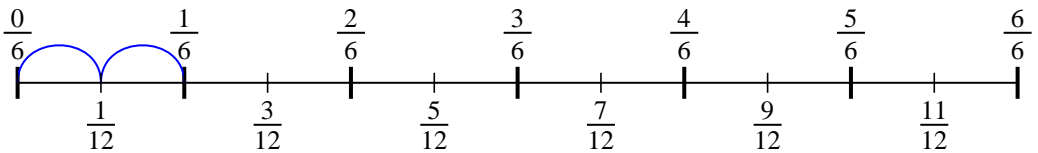

$\frac{1}{6} \div 2$

## Answers

1. $\frac{1}{21}$
2. $\frac{1}{30}$
3. $\frac{1}{12}$
4. $\frac{1}{14}$
5. $\frac{1}{20}$
6. $\frac{1}{18}$
7. $\frac{1}{12}$
8. $\frac{1}{18}$
9. $\frac{1}{12}$



| 1-9 | 89 | 78 | 67 | 56 | 44 | 33 | 22 | 11 | 0 |
|---|---|---|---|---|---|---|---|---|---|

# Dividing Unit Fractions with a Numberline

Name:

**Use the numberline to solve each problem. The first is marked for you.**

| | | | |
|---|---|---|---|
| $1/30$ | $1/12$ | $1/12$ | $1/20$ |
| $1/21$ | $1/18$ | $1/18$ | $1/12$ |
| $1/14$ | | | |

**1)**

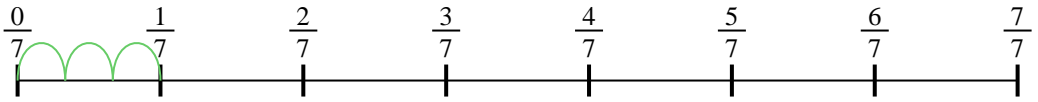

$1/7 \div 3$

**2)**

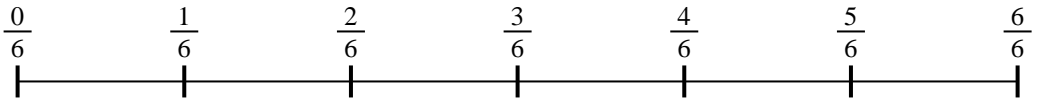

$1/6 \div 5$

**3)**

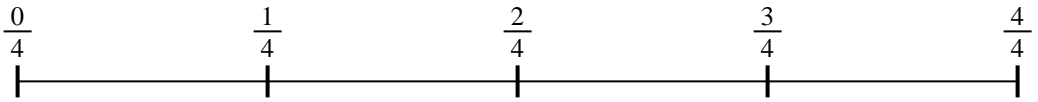

$1/4 \div 3$

**4)**

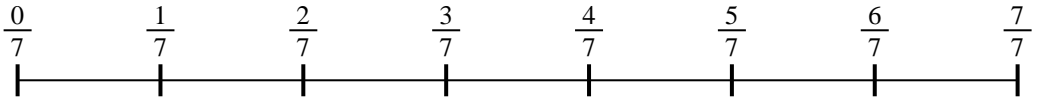

$1/7 \div 2$

**5)**

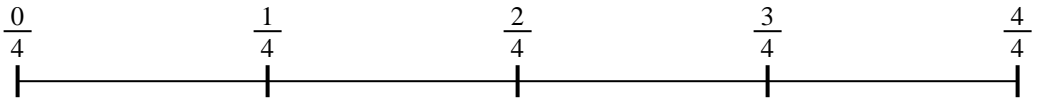

$1/4 \div 5$

**6)**

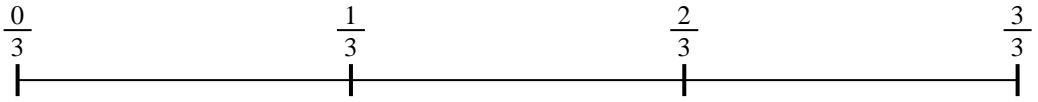

$1/3 \div 6$

**7)**

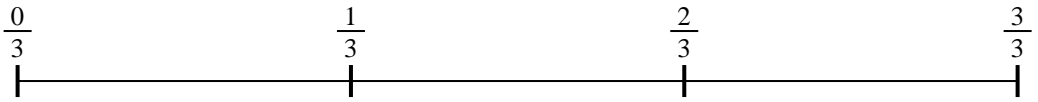

$1/3 \div 4$

**8)**

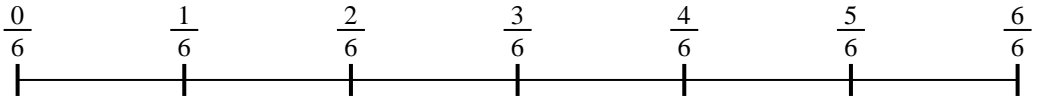

$1/6 \div 3$

**9)**

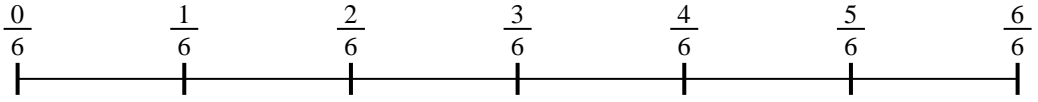

$1/6 \div 2$

## Answers

1. _____
2. _____
3. _____
4. _____
5. _____
6. _____
7. _____
8. _____
9. _____



| 1-9 | 89 | 78 | 67 | 56 | 44 | 33 | 22 | 11 | 0 |
|---|---|---|---|---|---|---|---|---|---|