Fractions to Whole Numbers

Name:

Solve each problem.

1) Mark the location of $^{3}/_{3}$

0 1

2) Mark the location of $^{1}/_{3}$

0 1

3) Mark the location of $^{1}/_{7}$

0 1

4) Mark the location of $^{0}/_{7}$

0 1

5) Mark the location of $^{5}/_{8}$

0 1

6) Mark the location of $^{3}/_{4}$

0 1

7) Mark the location of $^{4}/_{8}$

0 1

8) Mark the location of $^{2}/_{7}$

0 1

9) Mark the location of $^{1}/_{5}$

0 1

10) Mark the location of $^{2}/_{2}$

0 1

11) Mark the location of $^{5}/_{7}$

0 1

12) Mark the location of $^{7}/_{8}$

0 1

13) Mark the location of $^{2}/_{4}$

0 1

14) Mark the location of $^{1}/_{4}$

0 1

15) Mark the location of $^{8}/_{8}$

0 1

16) Mark the location of $^{2}/_{6}$

0 1

1-10	94	88	81	75	69	63	56	50	44	38
11-16	31	25	19	13	6	0				

Fractions to Whole Numbers Name: **Answer Key**

Solve each problem.

1)

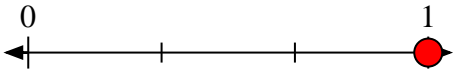

Mark the location of $^{3}/_{3}$

2)

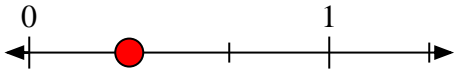

Mark the location of $^{1}/_{3}$

3)

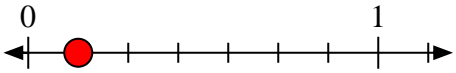

Mark the location of $^{1}/_{7}$

4)

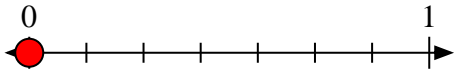

Mark the location of $^{0}/_{7}$

5)

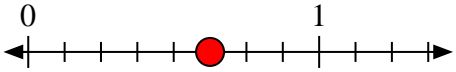

Mark the location of $^{5}/_{8}$

6)

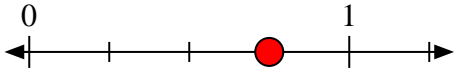

Mark the location of $^{3}/_{4}$

7)

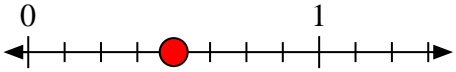

Mark the location of $^{4}/_{8}$

8)

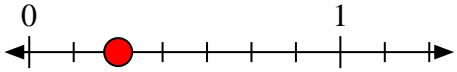

Mark the location of $^{2}/_{7}$

9)

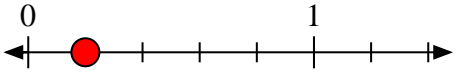

Mark the location of $^{1}/_{5}$

10)

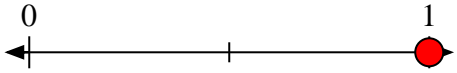

Mark the location of $^{2}/_{2}$

11)

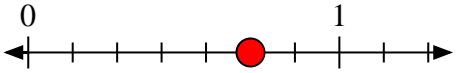

Mark the location of $^{5}/_{7}$

12)

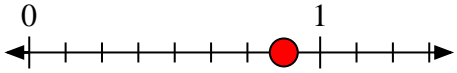

Mark the location of $^{7}/_{8}$

13)

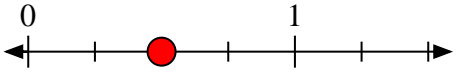

Mark the location of $^{2}/_{4}$

14)

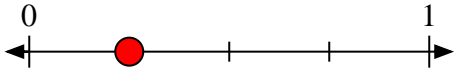

Mark the location of $^{1}/_{4}$

15)

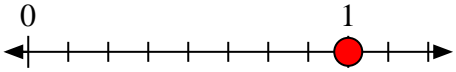

Mark the location of $^{8}/_{8}$

16)

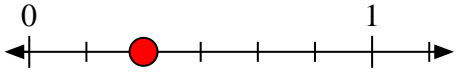

Mark the location of $^{2}/_{6}$

1-10	94	88	81	75	69	63	56	50	44	38
11-16	31	25	19	13	6	0				