Solve each problem.

1)

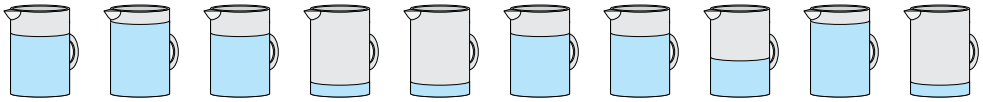

The pitchers below have different amounts of water in them.

$\frac{5}{7}$ $\frac{6}{7}$ $\frac{5}{7}$ $\frac{1}{7}$ $\frac{1}{7}$ $\frac{5}{7}$ $\frac{5}{7}$ $\frac{3}{7}$ $\frac{6}{7}$ $\frac{1}{7}$

If you were to redistribute the water so that each pitcher had the same amount, how much would be in each?

2)

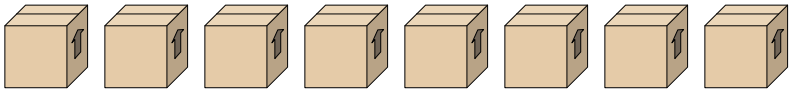

Look at the weight of the boxes below.

$\frac{5}{8}$ $\frac{1}{8}$ $\frac{4}{8}$ $\frac{6}{8}$ $\frac{2}{8}$ $\frac{3}{8}$ $\frac{7}{8}$ $\frac{6}{8}$

If you were to redistribute the material in the boxes so that each box had the same weight, how much would each weigh?

3)

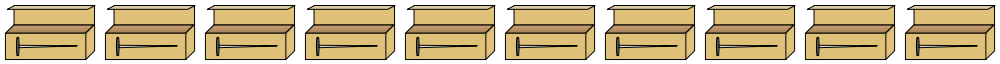

A builder had several boxes of nails that were partially full.

$\frac{2}{8}$ $\frac{4}{8}$ $\frac{7}{8}$ $\frac{4}{8}$ $\frac{5}{8}$ $\frac{4}{8}$ $\frac{7}{8}$ $\frac{2}{8}$ $\frac{2}{8}$ $\frac{2}{8}$

If he reorganized the nails so each box had the same quantity, how full would each box be?

4)

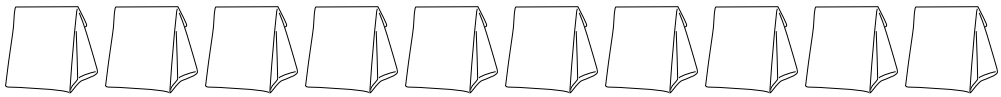

The bags of candy below are fractions of a pound.

$\frac{3}{4}$ $\frac{1}{4}$ $\frac{1}{4}$ $\frac{3}{4}$ $\frac{1}{4}$ $\frac{1}{4}$ $\frac{2}{4}$ $\frac{1}{4}$ $\frac{2}{4}$ $\frac{3}{4}$

If you were to redistribute the candy so that each bag had the same amount, how much would be in each?

5)

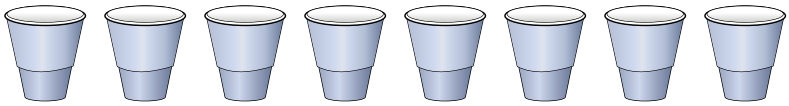

At a party, cups were filled with different amounts of soda.

$\frac{6}{7}$ $\frac{6}{7}$ $\frac{1}{7}$ $\frac{2}{7}$ $\frac{4}{7}$ $\frac{1}{7}$ $\frac{4}{7}$ $\frac{5}{7}$

If the soda had been poured into the cups evenly, how much would be in each cup?

Answers

1. _____
2. _____
3. _____
4. _____
5. _____

1-5	80	60	40	20	0

Solve each problem.

1)

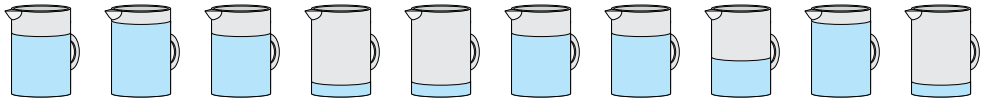

The pitchers below have different amounts of water in them.

$\frac{5}{7}$ $\frac{6}{7}$ $\frac{5}{7}$ $\frac{1}{7}$ $\frac{1}{7}$ $\frac{5}{7}$ $\frac{5}{7}$ $\frac{3}{7}$ $\frac{6}{7}$ $\frac{1}{7}$

If you were to redistribute the water so that each pitcher had the same amount, how much would be in each?

2)

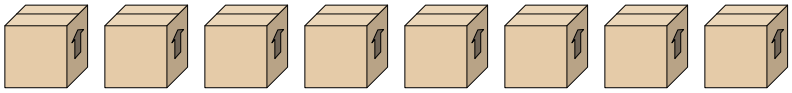

Look at the weight of the boxes below.

$\frac{5}{8}$ $\frac{1}{8}$ $\frac{4}{8}$ $\frac{6}{8}$ $\frac{2}{8}$ $\frac{3}{8}$ $\frac{7}{8}$ $\frac{6}{8}$

If you were to redistribute the material in the boxes so that each box had the same weight, how much would each weigh?

3)

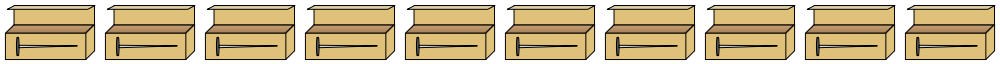

A builder had several boxes of nails that were partially full.

$\frac{2}{8}$ $\frac{4}{8}$ $\frac{7}{8}$ $\frac{4}{8}$ $\frac{5}{8}$ $\frac{4}{8}$ $\frac{7}{8}$ $\frac{2}{8}$ $\frac{2}{8}$ $\frac{2}{8}$

If he reorganized the nails so each box had the same quantity, how full would each box be?

4)

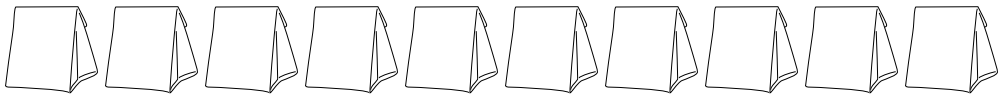

The bags of candy below are fractions of a pound.

$\frac{3}{4}$ $\frac{1}{4}$ $\frac{1}{4}$ $\frac{3}{4}$ $\frac{1}{4}$ $\frac{1}{4}$ $\frac{2}{4}$ $\frac{1}{4}$ $\frac{2}{4}$ $\frac{3}{4}$

If you were to redistribute the candy so that each bag had the same amount, how much would be in each?

5)

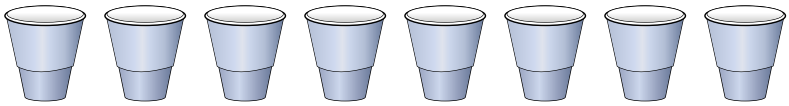

At a party, cups were filled with different amounts of soda.

$\frac{6}{7}$ $\frac{6}{7}$ $\frac{1}{7}$ $\frac{2}{7}$ $\frac{4}{7}$ $\frac{1}{7}$ $\frac{4}{7}$ $\frac{5}{7}$

If the soda had been poured into the cups evenly, how much would be in each cup?

Answers

1. $\frac{38}{70} = \frac{19}{35}$
2. $\frac{34}{64} = \frac{17}{32}$
3. $\frac{39}{80}$
4. $\frac{18}{40} = \frac{9}{20}$
5. $\frac{29}{56}$

1-5	80	60	40	20	0