# Matching Addition

Name:

**Express the visual problem as an equation with answer.**

1) 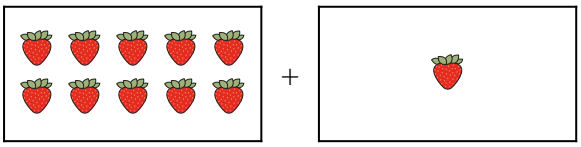

2) 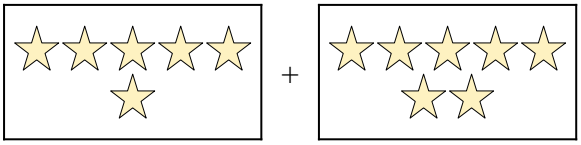

3) 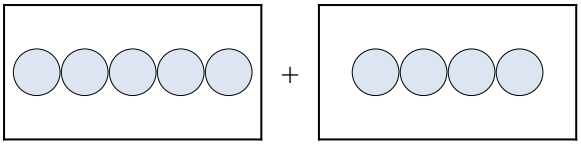

4) 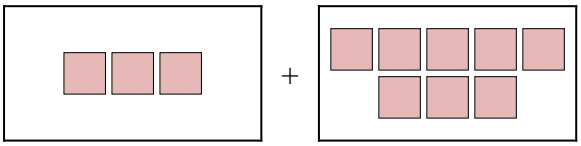

5) 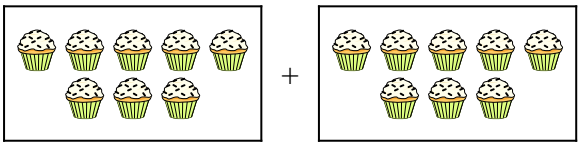

6) 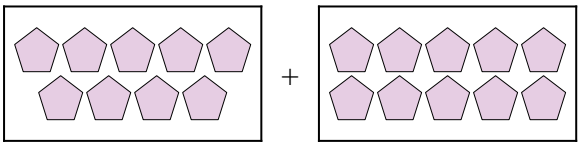

7) 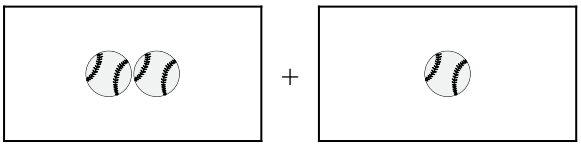

8) 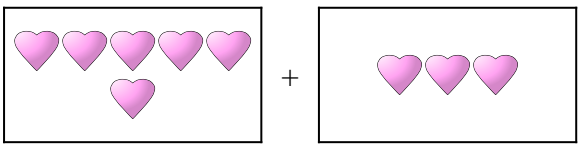

9) 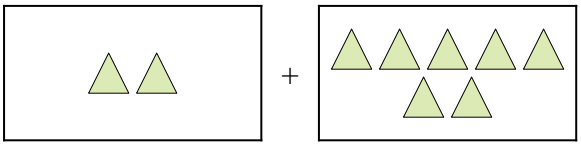

10) 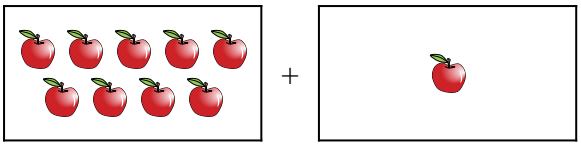

## Answers

1. _____
2. _____
3. _____
4. _____
5. _____
6. _____
7. _____
8. _____
9. _____
10. _____



| 1-10 | 90 | 80 | 70 | 60 | 50 | 40 | 30 | 20 | 10 | 0 |
|---|---|---|---|---|---|---|---|---|---|---|

Matching Addition

Name: **Answer Key**

**Express the visual problem as an equation with answer.**

1) 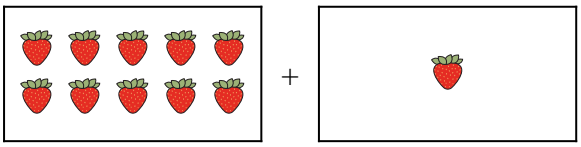

2) 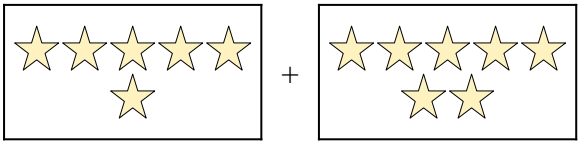

3) 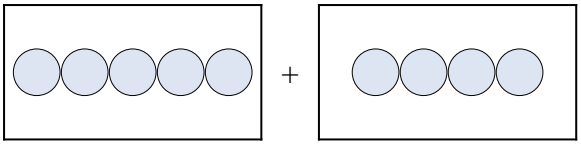

4) 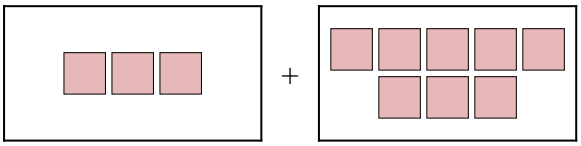

5) 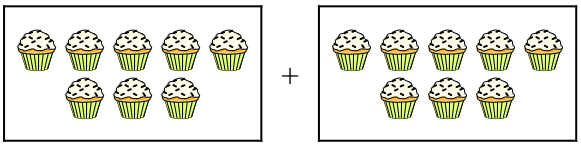

6) 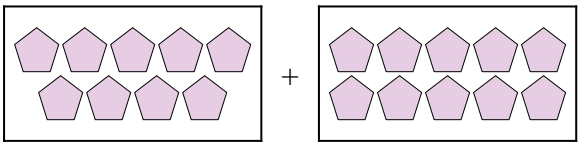

7) 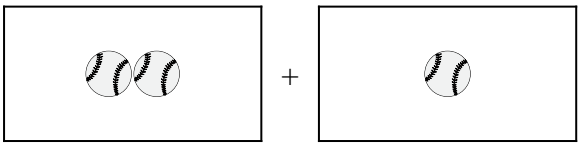

8) 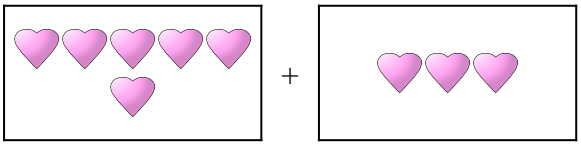

9) 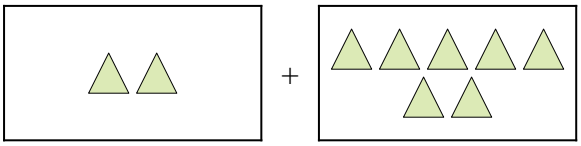

10) 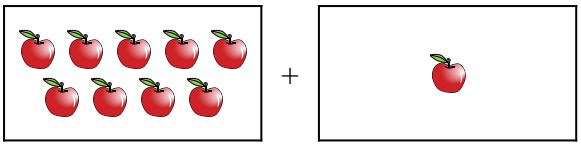

**Answers**

1. 10 + 1 = 11
2. 6 + 7 = 13
3. 5 + 4 = 9
4. 3 + 8 = 11
5. 8 + 8 = 16
6. 9 + 10 = 19
7. 2 + 1 = 3
8. 6 + 3 = 9
9. 2 + 7 = 9
10. 9 + 1 = 10



| 1-10 | 90 | 80 | 70 | 60 | 50 | 40 | 30 | 20 | 10 | 0 |
|---|---|---|---|---|---|---|---|---|---|---|