Matching Addition

Name:

Express the visual problem as an equation with answer.

1) 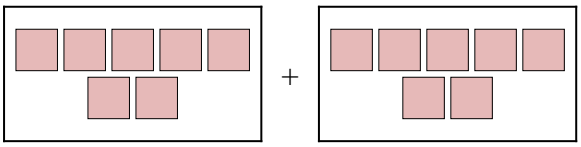

2) 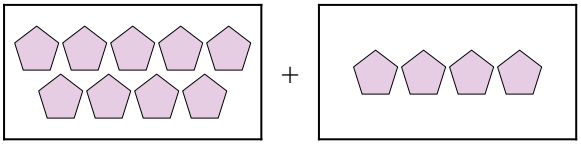

3) 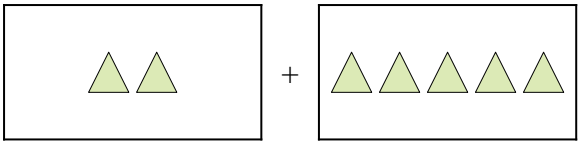

4) 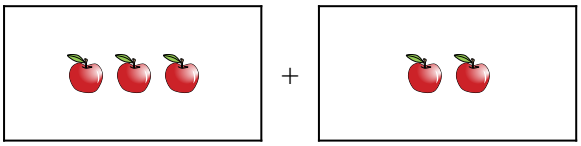

5) 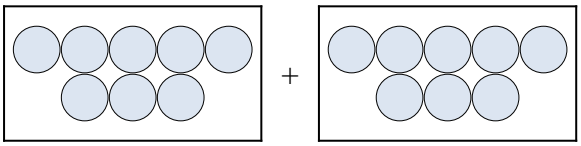

6) 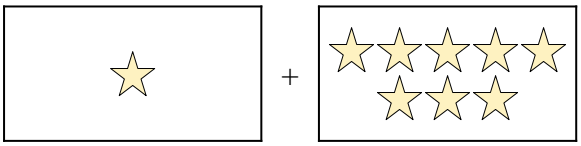

7) 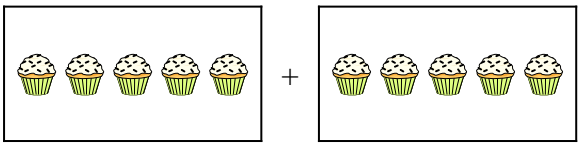

8) 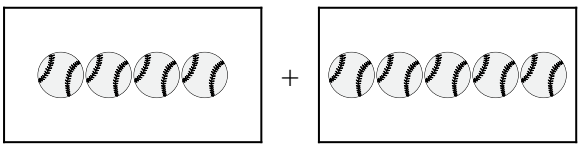

9) 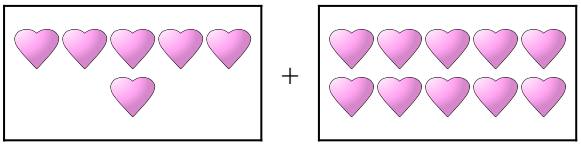

10) 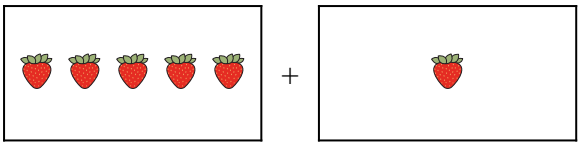

Answers

1. _____
2. _____
3. _____
4. _____
5. _____
6. _____
7. _____
8. _____
9. _____
10. _____

1-10	90	80	70	60	50	40	30	20	10	0

Matching Addition

Name: **Answer Key**

Express the visual problem as an equation with answer.

1) 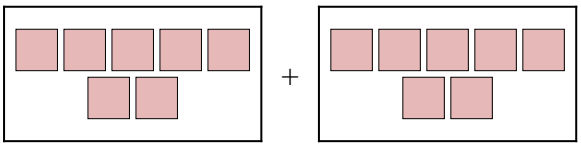

2) 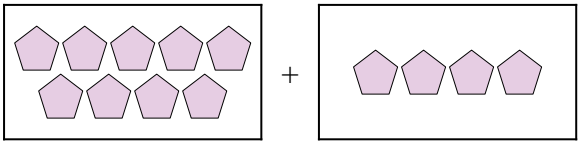

3) 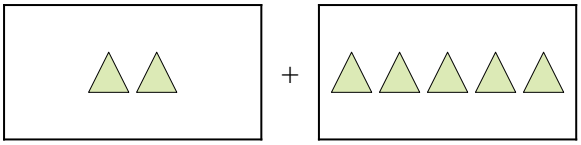

4) 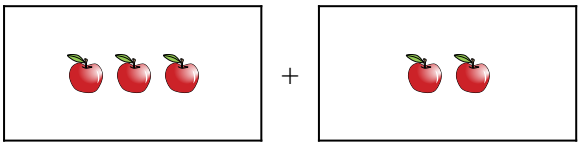

5) 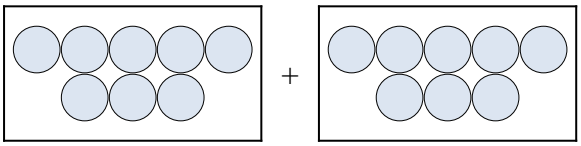

6) 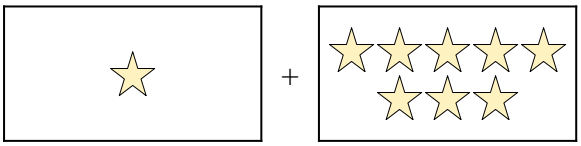

7) 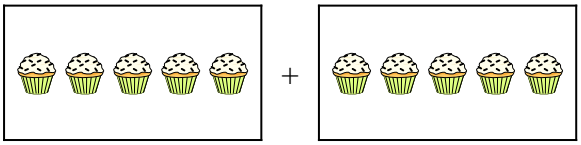

8) 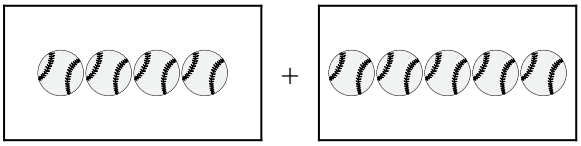

9) 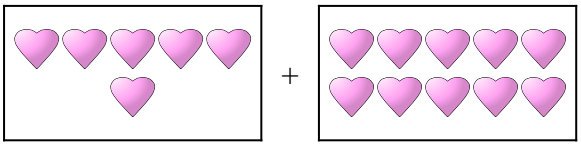

10) 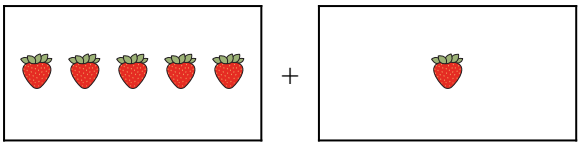

Answers

1. 7 + 7 = 14
2. 9 + 4 = 13
3. 2 + 5 = 7
4. 3 + 2 = 5
5. 8 + 8 = 16
6. 1 + 8 = 9
7. 5 + 5 = 10
8. 4 + 5 = 9
9. 6 + 10 = 16
10. 5 + 1 = 6