Adding Decimals with a Number Line

Name:

Use the number line to solve each problem.

1)

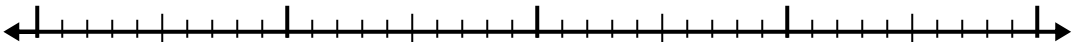

4.4 + 2.6 =

2)

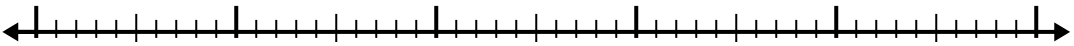

3.5 + 2.7 =

3)

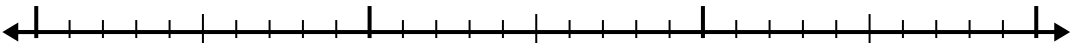

1.3 + 1.2 =

4)

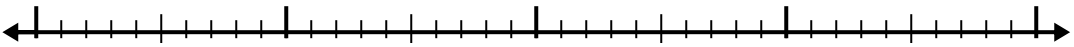

3.3 + 1.9 =

5)

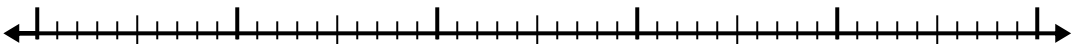

8.9 + 3.4 =

6)

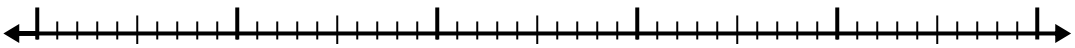

8.3 + 2.7 =

7)

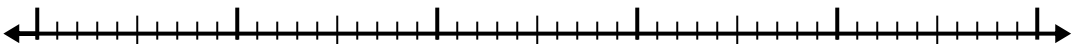

5.3 + 2.7 =

8)

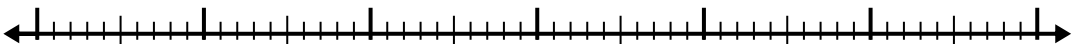

1.9 + 3.1 =

9)

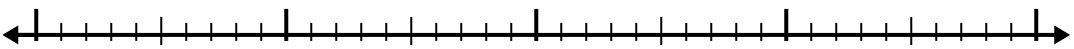

8.6 + 2.3 =

10)

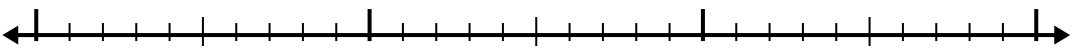

4 + 1.1 =

Answers

1. _____
2. _____
3. _____
4. _____
5. _____
6. _____
7. _____
8. _____
9. _____
10. _____

1-10	90	80	70	60	50	40	30	20	10	0

Adding Decimals with a Number Line

Name: **Answer Key**

Use the number line to solve each problem.

1)

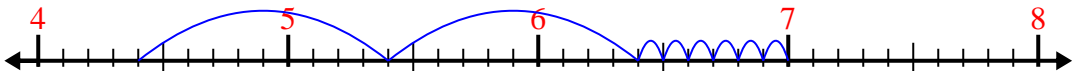

4.4 + 2.6 =

2)

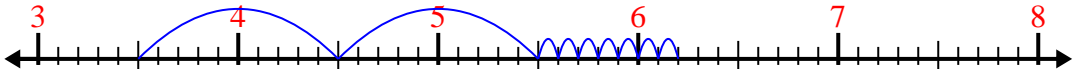

3.5 + 2.7 =

3)

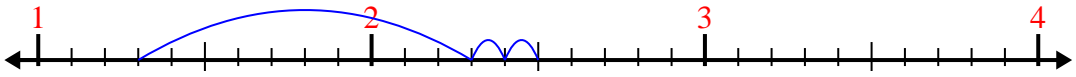

1.3 + 1.2 =

4)

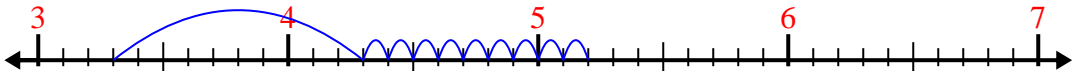

3.3 + 1.9 =

5)

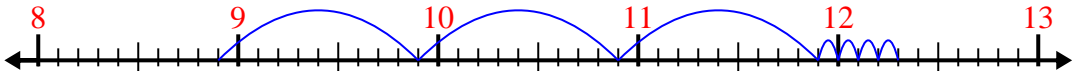

8.9 + 3.4 =

6)

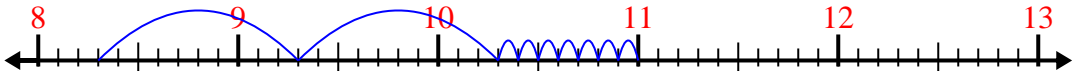

8.3 + 2.7 =

7)

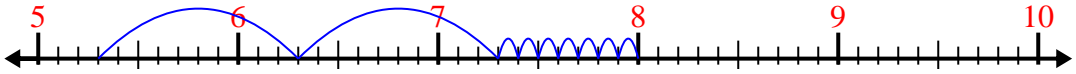

5.3 + 2.7 =

8)

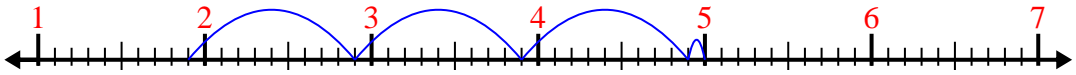

1.9 + 3.1 =

9)

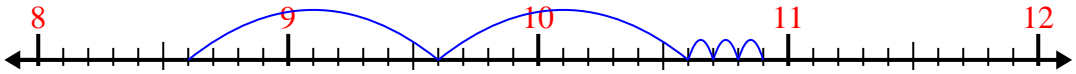

8.6 + 2.3 =

10)

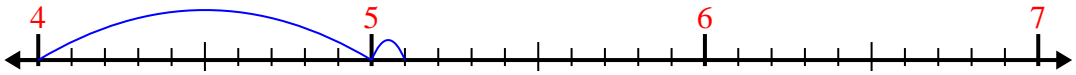

4 + 1.1 =

Answers

1. **7.0**
2. **6.2**
3. **2.5**
4. **5.2**
5. **12.3**
6. **11.0**
7. **8.0**
8. **5.0**
9. **10.9**
10. **5.1**

1-10	90	80	70	60	50	40	30	20	10	0