Finding Area of Triangles

Name:

Find the area of the triangle. Round your answer to the nearest 10th.

1)

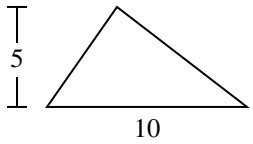

2)

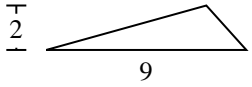

3)

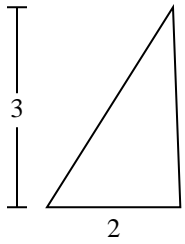

4)

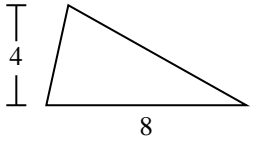

5)

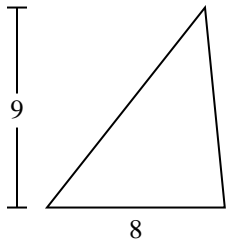

6)

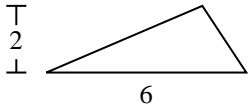

7)

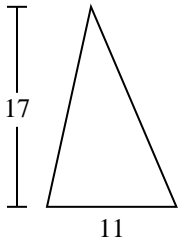

8)

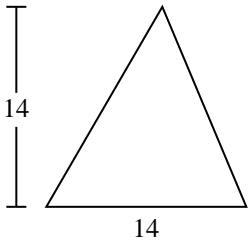

9)

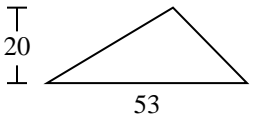

10)

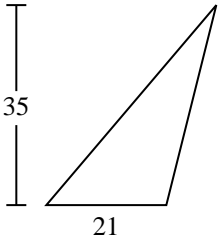

Answers

1. _____
2. _____
3. _____
4. _____
5. _____
6. _____
7. _____
8. _____
9. _____
10. _____

1-10	90	80	70	60	50	40	30	20	10	0

Finding Area of Triangles

Name: **Answer Key**

Find the area of the triangle. Round your answer to the nearest 10th.

1)

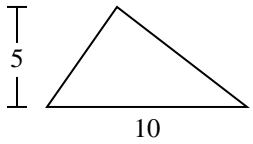

2)

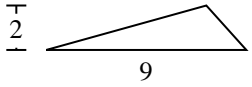

3)

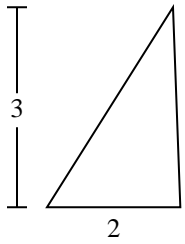

4)

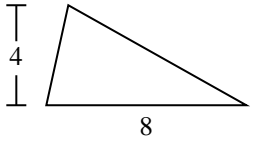

5)

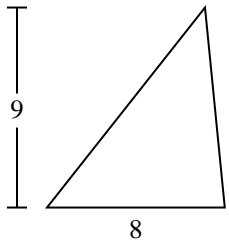

6)

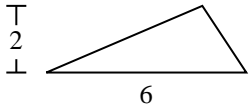

7)

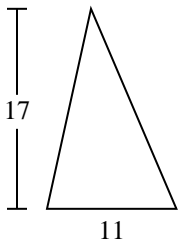

8)

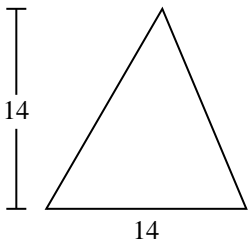

9)

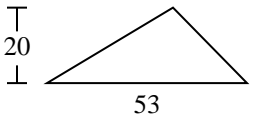

10)

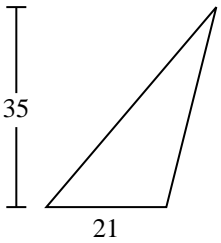

Answers

1. 25
2. 9
3. 3
4. 16
5. 36
6. 6
7. 93.5
8. 98
9. 530
10. 367.5

1-10	90	80	70	60	50	40	30	20	10	0

Finding Area of Triangles

Name:

Find the area of the triangle. Round your answer to the nearest 10th.

93.5	98	530	25	9
6	36	16	3	

1)

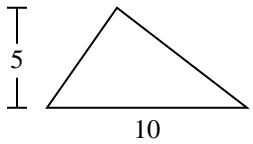

2)

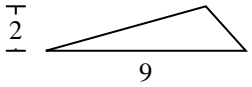

3)

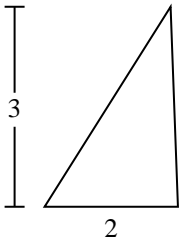

4)

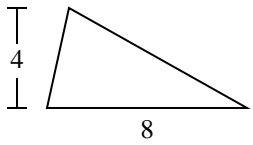

5)

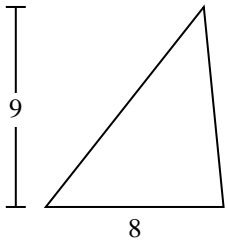

6)

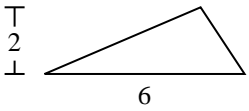

7)

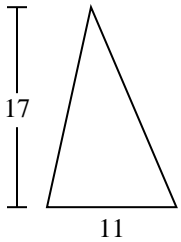

8)

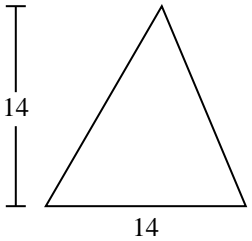

9)

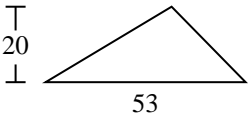

Answers

1. _____
2. _____
3. _____
4. _____
5. _____
6. _____
7. _____
8. _____
9. _____

1-9	89	78	67	56	44	33	22	11	0

Finding Area of Triangles

Name:

Find the area of the triangle. Round your answer to the nearest 10th.

1)

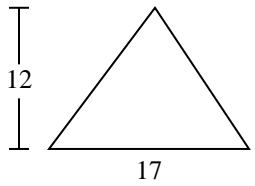

2)

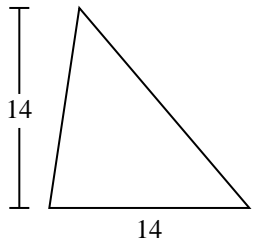

3)

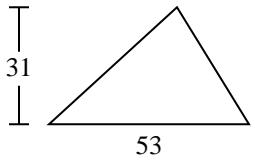

4)

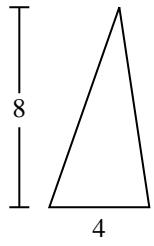

5)

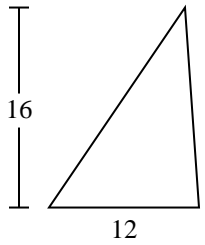

6)

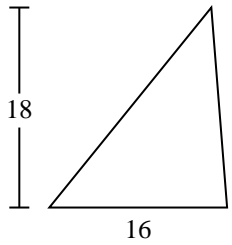

7)

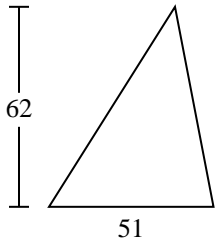

8)

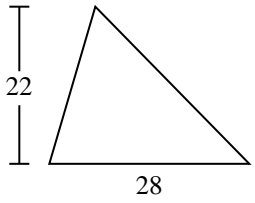

9)

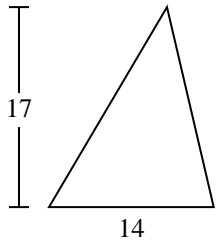

10)

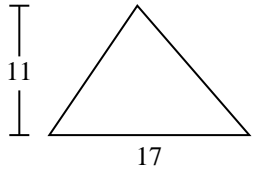

Answers

1. _____
2. _____
3. _____
4. _____
5. _____
6. _____
7. _____
8. _____
9. _____
10. _____

1-10	90	80	70	60	50	40	30	20	10	0

Finding Area of Triangles

Name: **Answer Key**

Find the area of the triangle. Round your answer to the nearest 10th.

1)

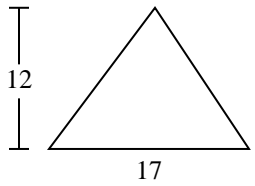

2)

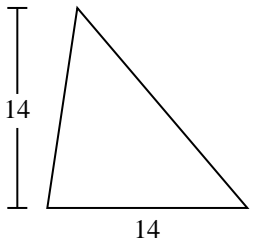

3)

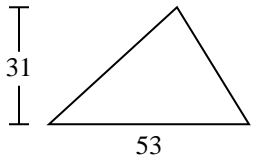

4)

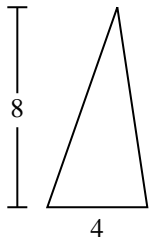

5)

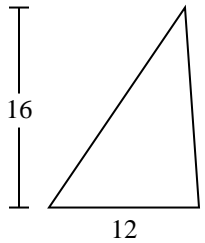

6)

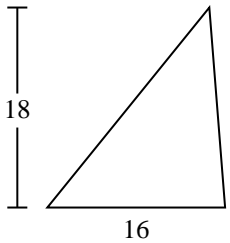

7)

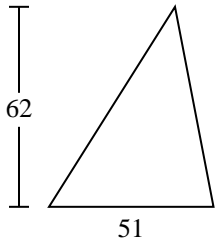

8)

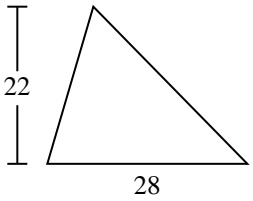

9)

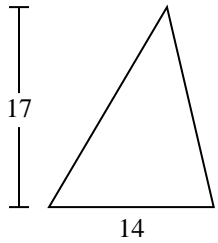

10)

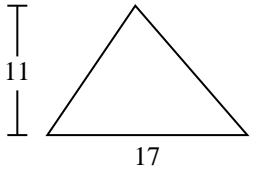

Answers

1. **102**
2. **98**
3. **821.5**
4. **16**
5. **96**
6. **144**
7. **1,581**
8. **308**
9. **119**
10. **93.5**

1-10	90	80	70	60	50	40	30	20	10	0

Finding Area of Triangles

Name:

Find the area of the triangle. Round your answer to the nearest 10th.

102	1,581	308	144	16
119	821.5	98	96	

1)

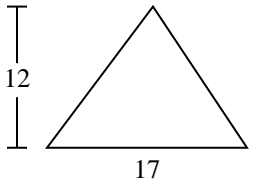

2)

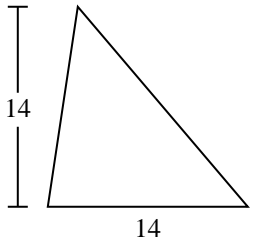

3)

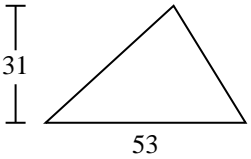

4)

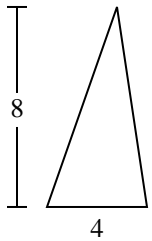

5)

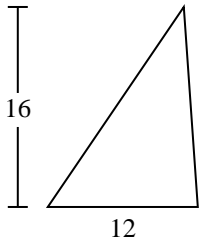

6)

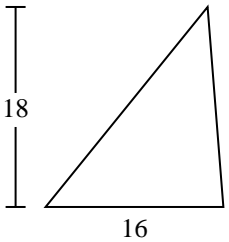

7)

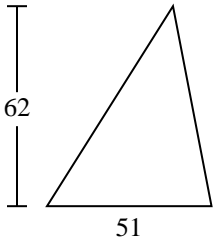

8)

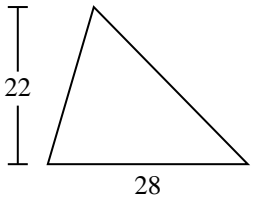

9)

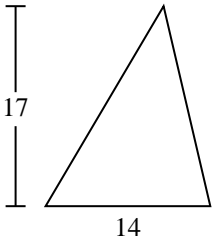

Answers

1. _____
2. _____
3. _____
4. _____
5. _____
6. _____
7. _____
8. _____
9. _____

1-9	89	78	67	56	44	33	22	11	0

Finding Area of Triangles

Name:

Find the area of the triangle. Round your answer to the nearest 10th.

1)

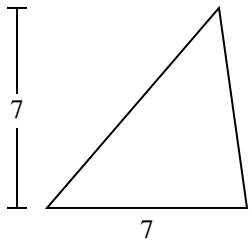

2)

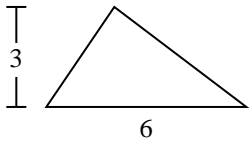

3)

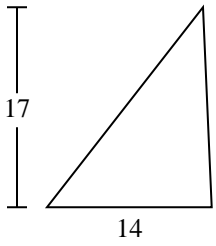

4)

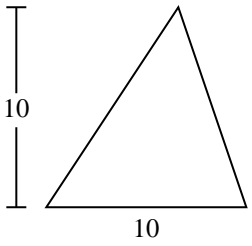

5)

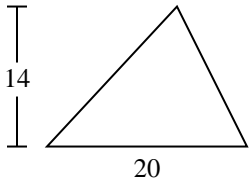

6)

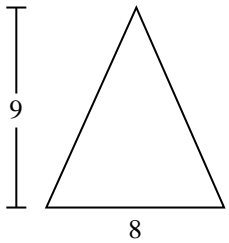

7)

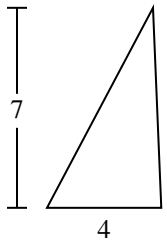

8)

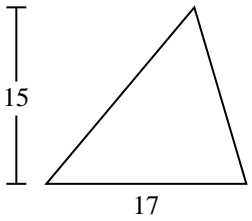

9)

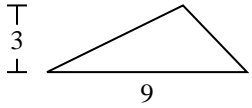

10)

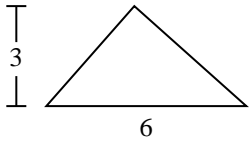

Answers

1. _____
2. _____
3. _____
4. _____
5. _____
6. _____
7. _____
8. _____
9. _____
10. _____

1-10	90	80	70	60	50	40	30	20	10	0

Finding Area of Triangles

Name: **Answer Key**

Find the area of the triangle. Round your answer to the nearest 10th.

1)

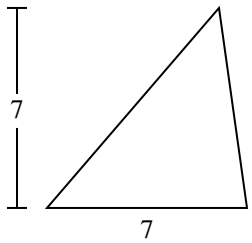

2)

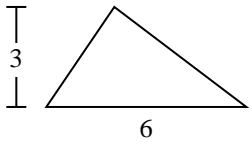

3)

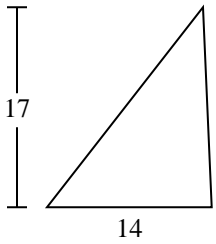

4)

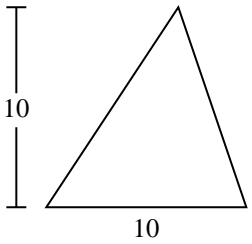

5)

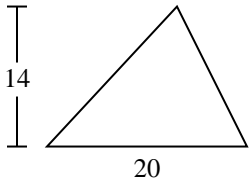

6)

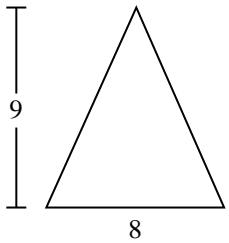

7)

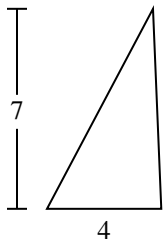

8)

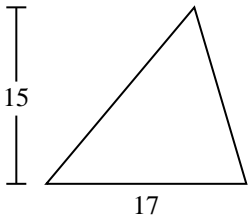

9)

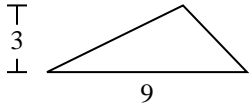

10)

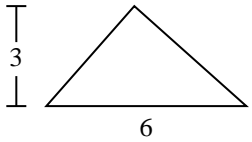

Answers

1. **24.5**
2. **9**
3. **119**
4. **50**
5. **140**
6. **36**
7. **14**
8. **127.5**
9. **13.5**
10. **9**

1-10	90	80	70	60	50	40	30	20	10	0

Finding Area of Triangles

Name:

Find the area of the triangle. Round your answer to the nearest 10th.

127.5	13.5	119	140	14
24.5	9	36	50	

1)

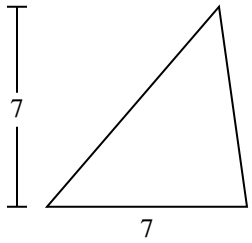

2)

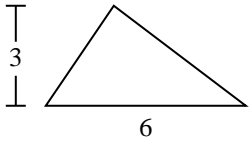

3)

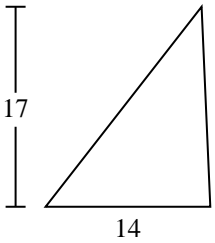

4)

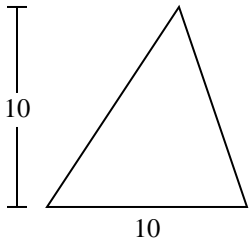

5)

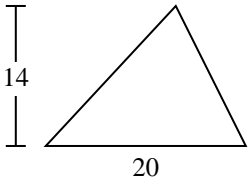

6)

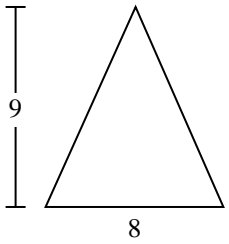

7)

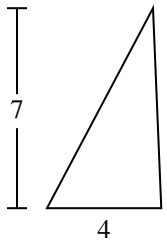

8)

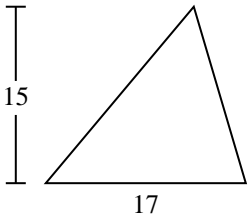

9)

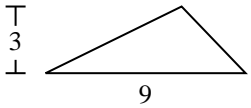

Answers

1. _____
2. _____
3. _____
4. _____
5. _____
6. _____
7. _____
8. _____
9. _____

Finding Area of Triangles Name:

Find the area of the triangle. Round your answer to the nearest 10th.

1)

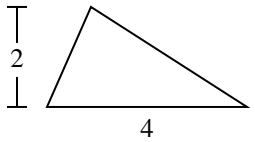

2)

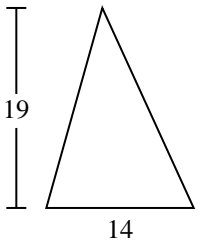

3)

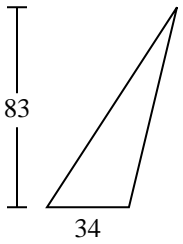

4)

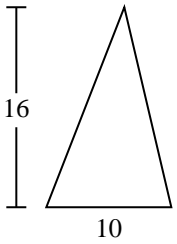

5)

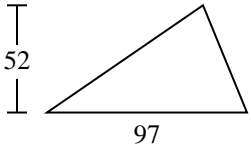

6)

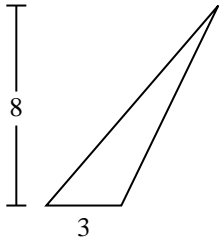

7)

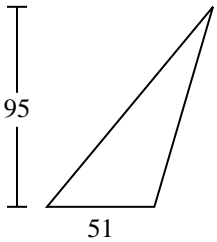

8)

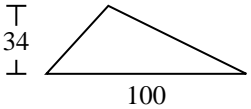

9)

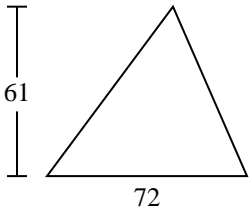

10)

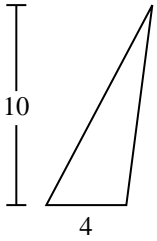

Answers

1. _____
2. _____
3. _____
4. _____
5. _____
6. _____
7. _____
8. _____
9. _____
10. _____

1-10	90	80	70	60	50	40	30	20	10	0

Finding Area of Triangles

Name: **Answer Key**

Find the area of the triangle. Round your answer to the nearest 10th.

1)

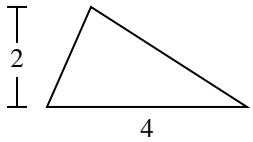

2)

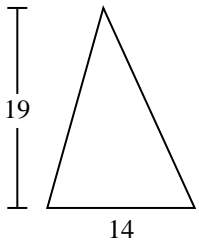

3)

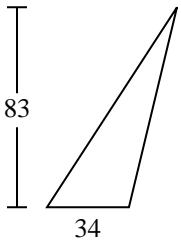

4)

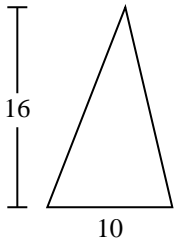

5)

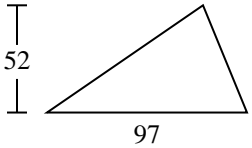

6)

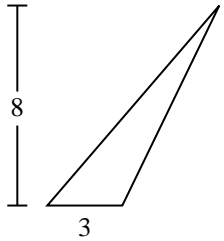

7)

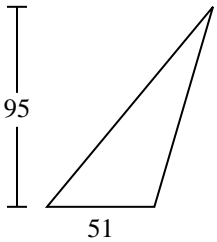

8)

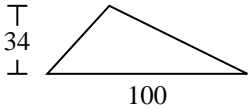

9)

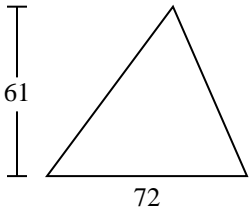

10)

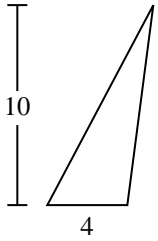

Answers

1. **4**
2. **133**
3. **1,411**
4. **80**
5. **2,522**
6. **12**
7. **2,422.5**
8. **1,700**
9. **2,196**
10. **20**

1-10	90	80	70	60	50	40	30	20	10	0

Finding Area of Triangles

Name:

Find the area of the triangle. Round your answer to the nearest 10th.

133	4	1,411	2,522	2,196
1,700	2,422.5	80	12	

1)

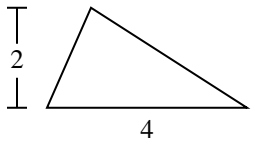

2)

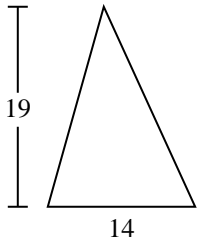

3)

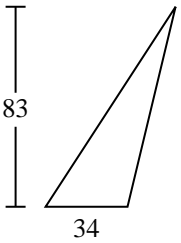

4)

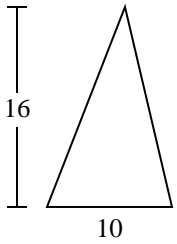

5)

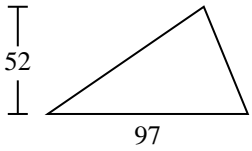

6)

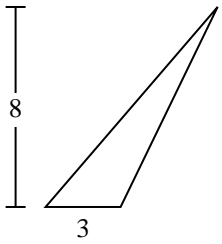

7)

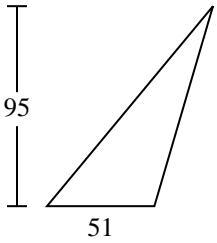

8)

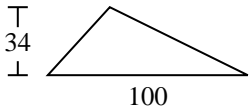

9)

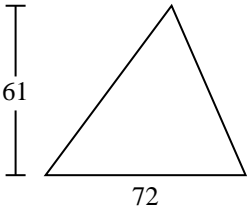

Answers

1. _____
2. _____
3. _____
4. _____
5. _____
6. _____
7. _____
8. _____
9. _____

1-9	89	78	67	56	44	33	22	11	0

Finding Area of Triangles Name:

Find the area of the triangle. Round your answer to the nearest 10th.

1)

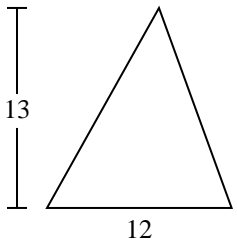

2)

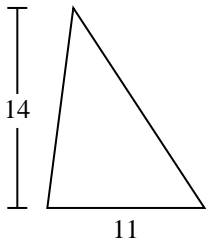

3)

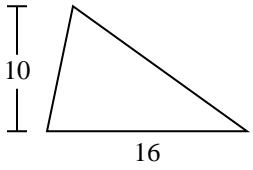

4)

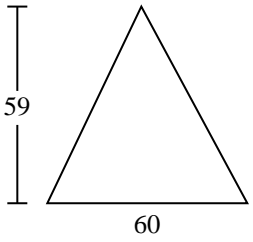

5)

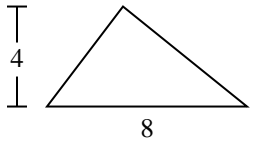

6)

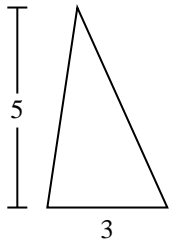

7)

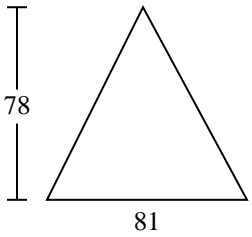

8)

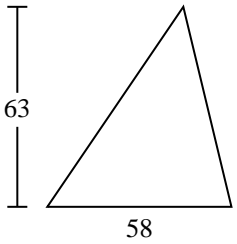

9)

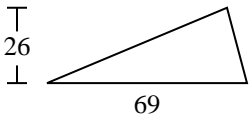

10)

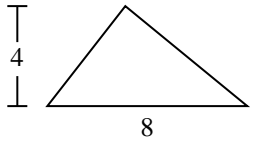

Answers

1. _____
2. _____
3. _____
4. _____
5. _____
6. _____
7. _____
8. _____
9. _____
10. _____

1-10	90	80	70	60	50	40	30	20	10	0

Finding Area of Triangles

Name: **Answer Key**

Find the area of the triangle. Round your answer to the nearest 10th.

1)

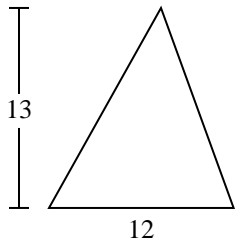

2)

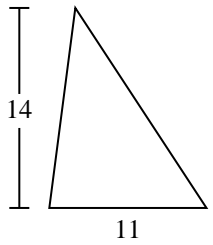

3)

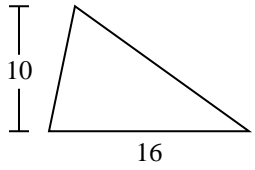

4)

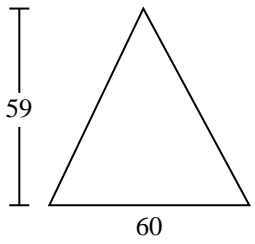

5)

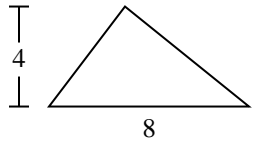

6)

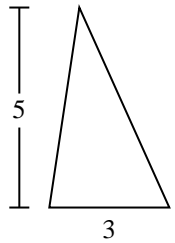

7)

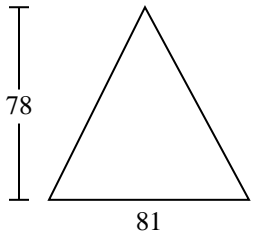

8)

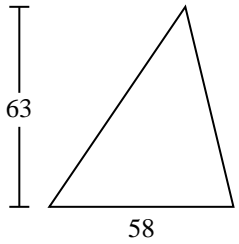

9)

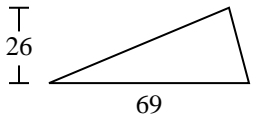

10)

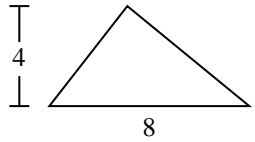

Answers

1. **78**
2. **77**
3. **80**
4. **1,770**
5. **16**
6. **7.5**
7. **3,159**
8. **1,827**
9. **897**
10. **16**

1-10	90	80	70	60	50	40	30	20	10	0

Finding Area of Triangles

Name:

Find the area of the triangle. Round your answer to the nearest 10th.

1,827	1,770	7.5	78	3,159
80	77	897	16	

1)

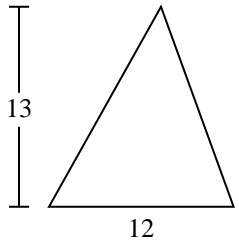

2)

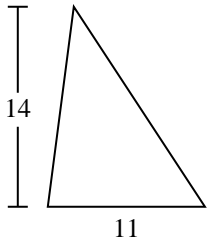

3)

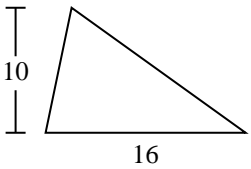

4)

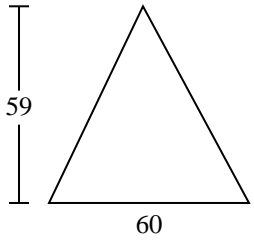

5)

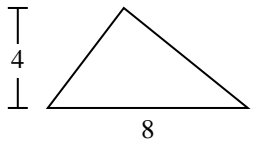

6)

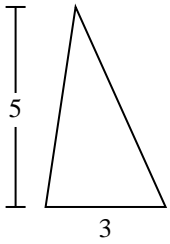

7)

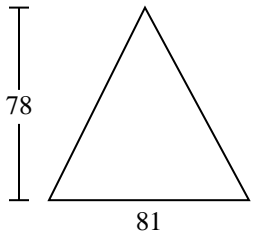

8)

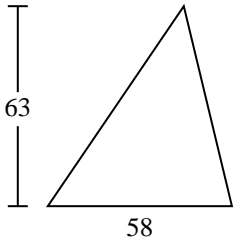

9)

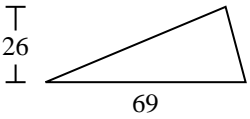

Answers

1. _____
2. _____
3. _____
4. _____
5. _____
6. _____
7. _____
8. _____
9. _____

1-9	89	78	67	56	44	33	22	11	0

Finding Area of Triangles Name:

Find the area of the triangle. Round your answer to the nearest 10th.

1)

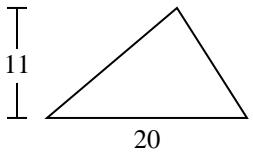

2)

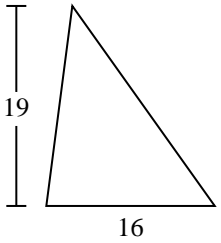

3)

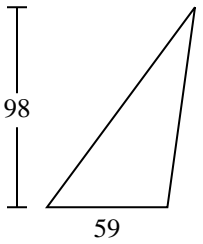

4)

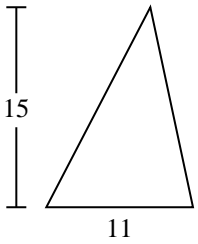

5)

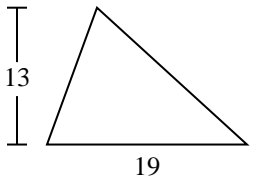

6)

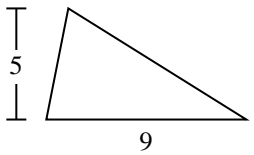

7)

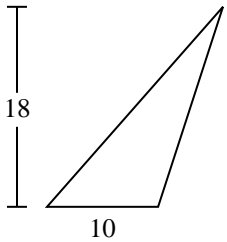

8)

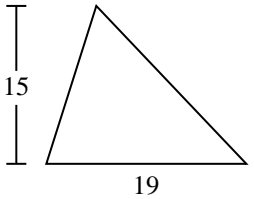

9)

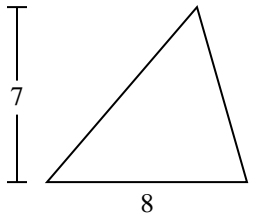

10)

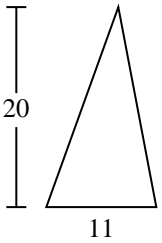

Answers

1. _____
2. _____
3. _____
4. _____
5. _____
6. _____
7. _____
8. _____
9. _____
10. _____

1-10	90	80	70	60	50	40	30	20	10	0

Finding Area of Triangles

Name: **Answer Key**

Find the area of the triangle. Round your answer to the nearest 10th.

1)

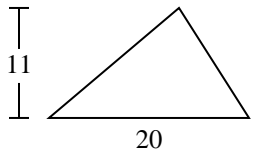

2)

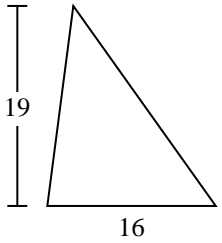

3)

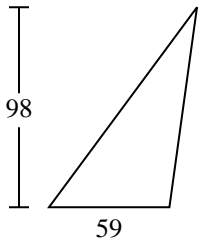

4)

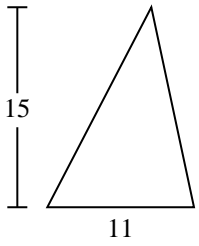

5)

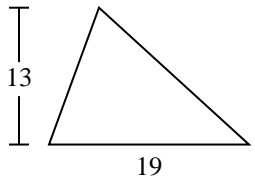

6)

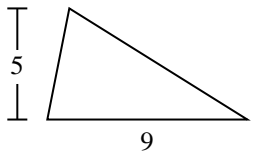

7)

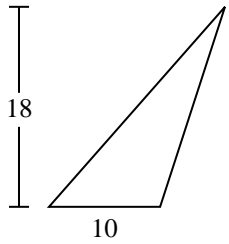

8)

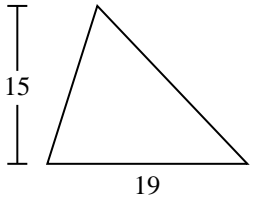

9)

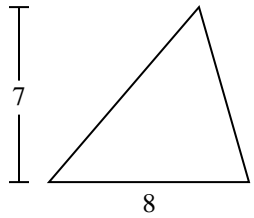

10)

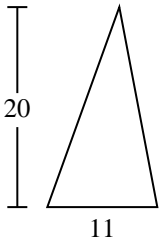

Answers

1. **110**
2. **152**
3. **2,891**
4. **82.5**
5. **123.5**
6. **22.5**
7. **90**
8. **142.5**
9. **28**
10. **110**

1-10	90	80	70	60	50	40	30	20	10	0

Finding Area of Triangles

Name:

Find the area of the triangle. Round your answer to the nearest 10th.

22.5	152	28	90	142.5
123.5	2,891	82.5	110	

1)

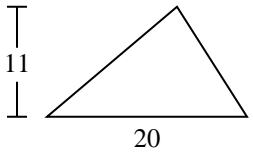

2)

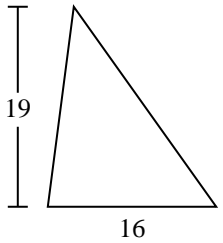

3)

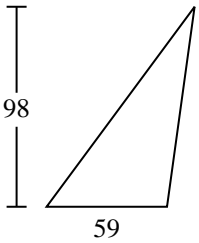

4)

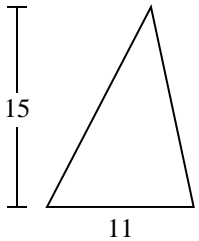

5)

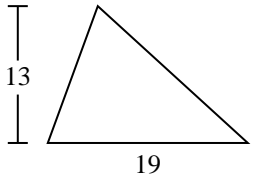

6)

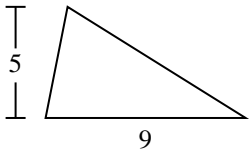

7)

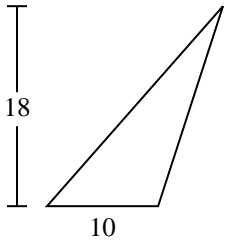

8)

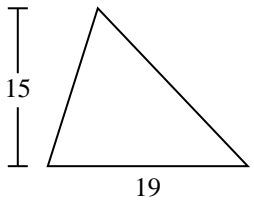

9)

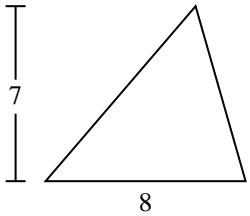

Answers

1. _____
2. _____
3. _____
4. _____
5. _____
6. _____
7. _____
8. _____
9. _____

1-9	89	78	67	56	44	33	22	11	0

Finding Area of Triangles

Name:

Find the area of the triangle. Round your answer to the nearest 10th.

1)

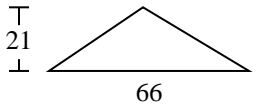

2)

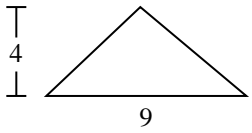

3)

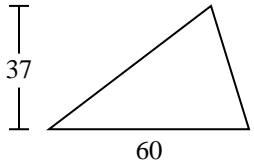

4)

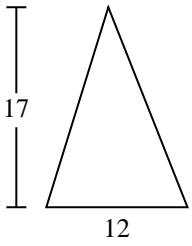

5)

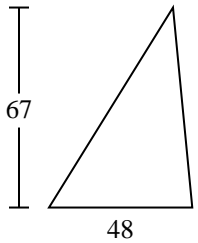

6)

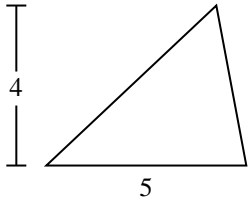

7)

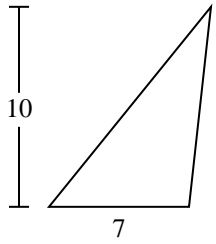

8)

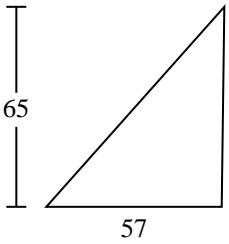

9)

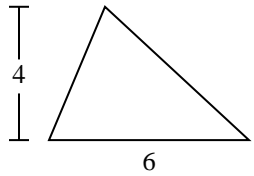

10)

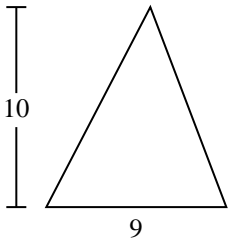

Answers

1. _____
2. _____
3. _____
4. _____
5. _____
6. _____
7. _____
8. _____
9. _____
10. _____

1-10	90	80	70	60	50	40	30	20	10	0

Finding Area of Triangles

Name: **Answer Key**

Find the area of the triangle. Round your answer to the nearest 10th.

1)

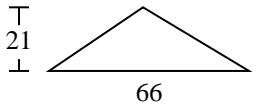

2)

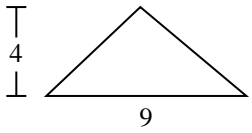

3)

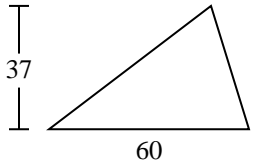

4)

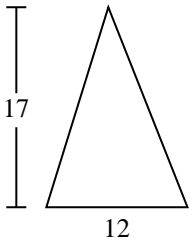

5)

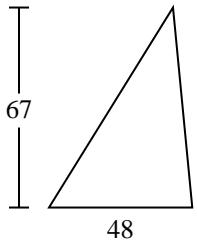

6)

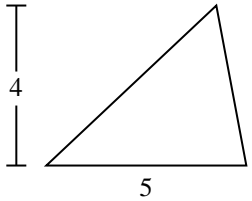

7)

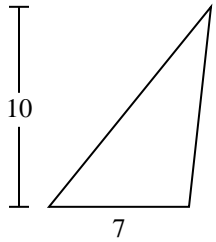

8)

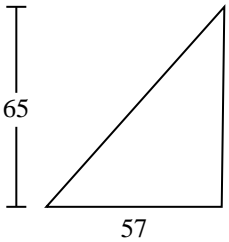

9)

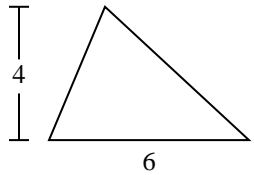

10)

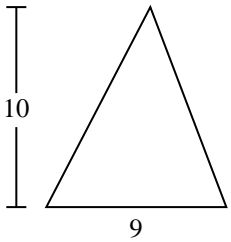

Answers

1. 693
2. 18
3. 1,110
4. 102
5. 1,608
6. 10
7. 35
8. 1,852.5
9. 12
10. 45

1-10	90	80	70	60	50	40	30	20	10	0

Finding Area of Triangles

Name:

Find the area of the triangle. Round your answer to the nearest 10th.

1,110	693	102	1,852.5	10
18	12	1,608	35	

1)

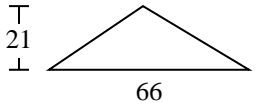

2)

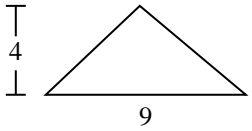

3)

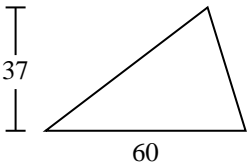

4)

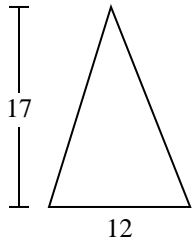

5)

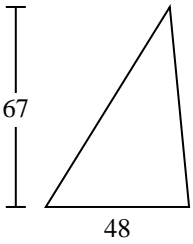

6)

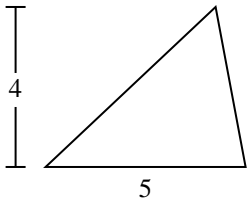

7)

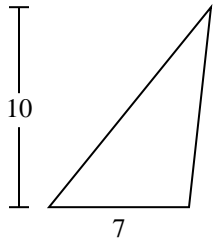

8)

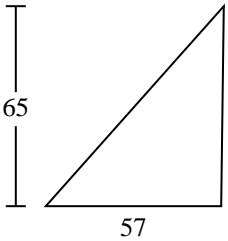

9)

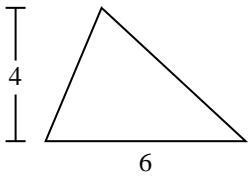

Answers

1. _____
2. _____
3. _____
4. _____
5. _____
6. _____
7. _____
8. _____
9. _____

1-9	89	78	67	56	44	33	22	11	0

Finding Area of Triangles Name:

Find the area of the triangle. Round your answer to the nearest 10th.

1)

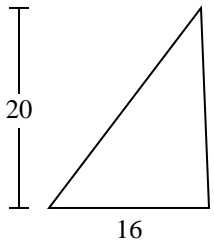

2)

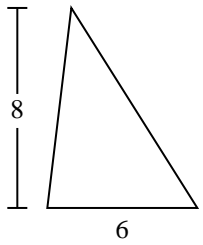

3)

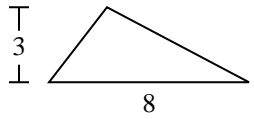

4)

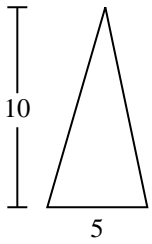

5)

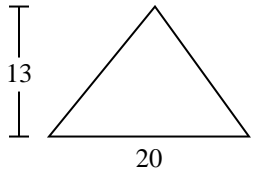

6)

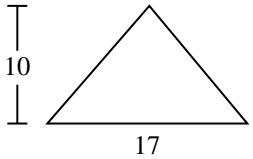

7)

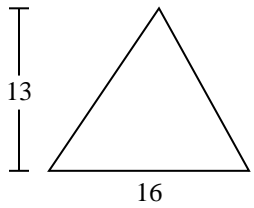

8)

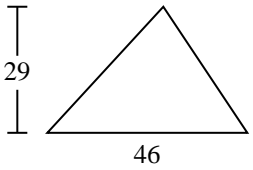

9)

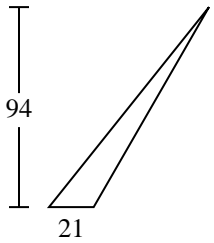

10)

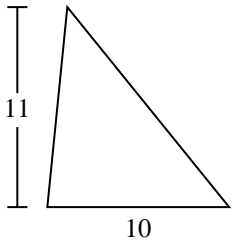

Answers

1. _____
2. _____
3. _____
4. _____
5. _____
6. _____
7. _____
8. _____
9. _____
10. _____

1-10	90	80	70	60	50	40	30	20	10	0

Finding Area of Triangles

Name: **Answer Key**

Find the area of the triangle. Round your answer to the nearest 10th.

1)

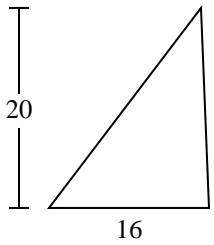

2)

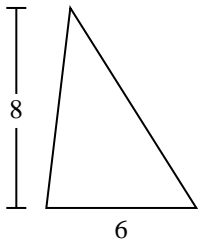

3)

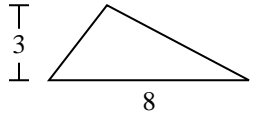

4)

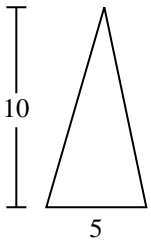

5)

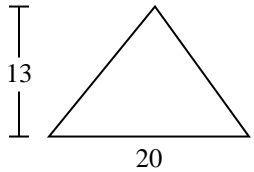

6)

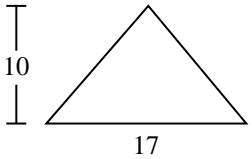

7)

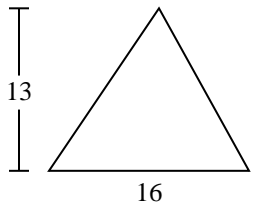

8)

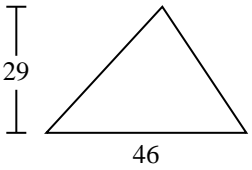

9)

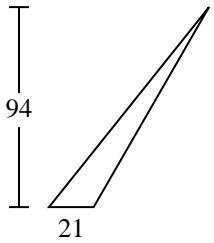

10)

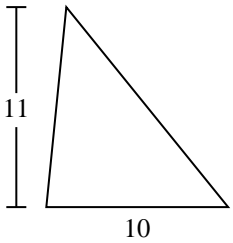

Answers

1. **160**
2. **24**
3. **12**
4. **25**
5. **130**
6. **85**
7. **104**
8. **667**
9. **987**
10. **55**

1-10	90	80	70	60	50	40	30	20	10	0

Finding Area of Triangles

Name:

Find the area of the triangle. Round your answer to the nearest 10th.

25	160	85	24	667
987	104	12	130	

1)

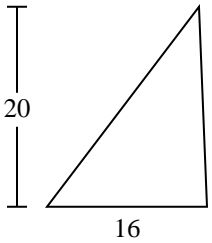

2)

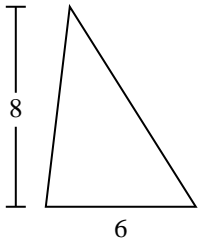

3)

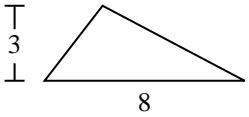

4)

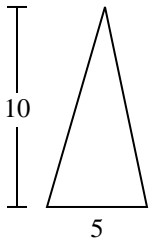

5)

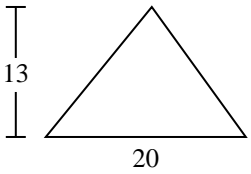

6)

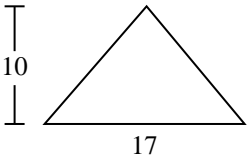

7)

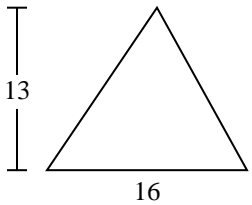

8)

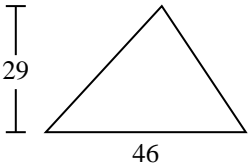

9)

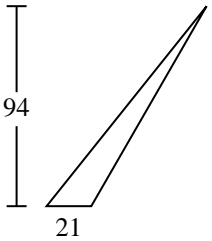

Answers

1. _____
2. _____
3. _____
4. _____
5. _____
6. _____
7. _____
8. _____
9. _____

1-9	89	78	67	56	44	33	22	11	0

Finding Area of Triangles

Name:

Find the area of the triangle. Round your answer to the nearest 10th.

1)

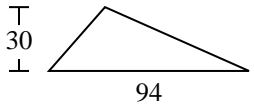

2)

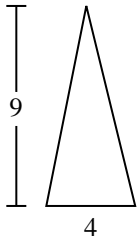

3)

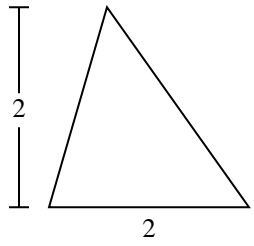

4)

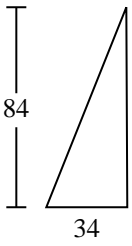

5)

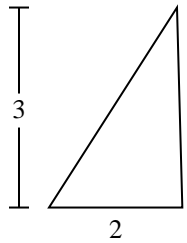

6)

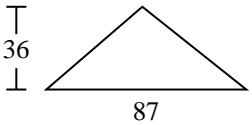

7)

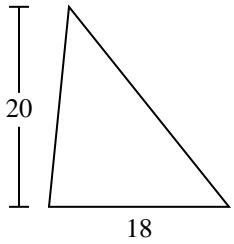

8)

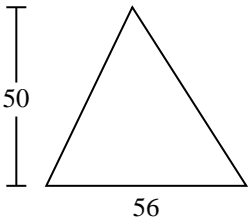

9)

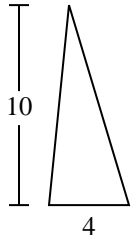

10)

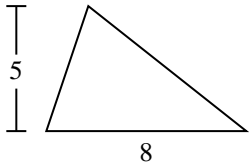

Answers

1. _____
2. _____
3. _____
4. _____
5. _____
6. _____
7. _____
8. _____
9. _____
10. _____

1-10	90	80	70	60	50	40	30	20	10	0

Finding Area of Triangles

Name: **Answer Key**

Find the area of the triangle. Round your answer to the nearest 10th.

1)

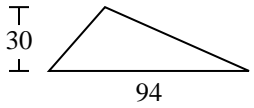

2)

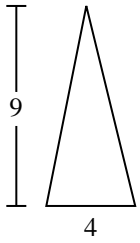

3)

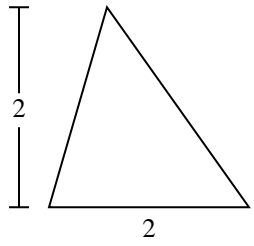

4)

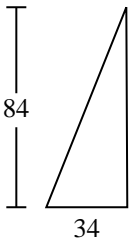

5)

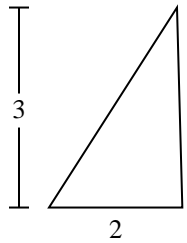

6)

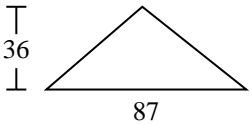

7)

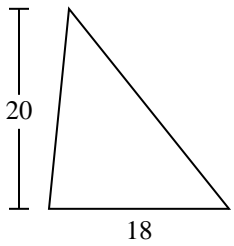

8)

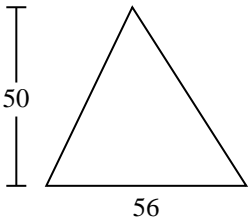

9)

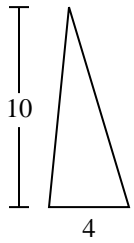

10)

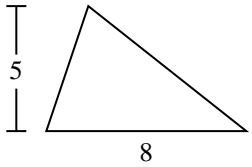

Answers

1. **1,410**
2. **18**
3. **2**
4. **1,428**
5. **3**
6. **1,566**
7. **180**
8. **1,400**
9. **20**
10. **20**

1-10	90	80	70	60	50	40	30	20	10	0

Finding Area of Triangles

Name:

Find the area of the triangle. Round your answer to the nearest 10th.

180	1,428	18	1,566	1,400
3	2	20	1,410	

1)

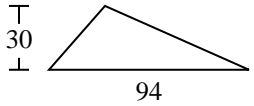

2)

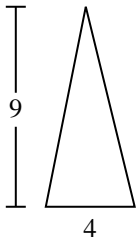

3)

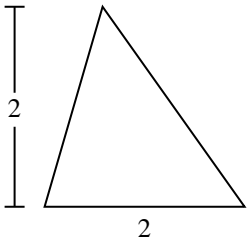

4)

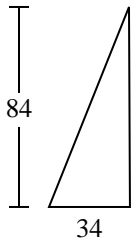

5)

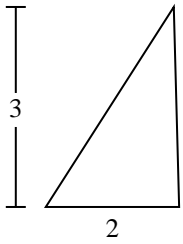

6)

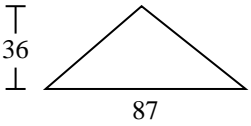

7)

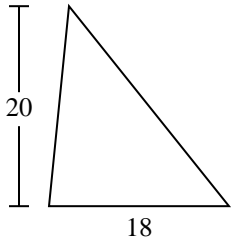

8)

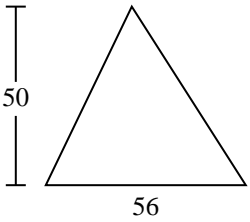

9)

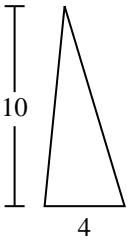

Answers

1. _____
2. _____
3. _____
4. _____
5. _____
6. _____
7. _____
8. _____
9. _____

1-9	89	78	67	56	44	33	22	11	0

Finding Area of Triangles

Name:

Find the area of the triangle. Round your answer to the nearest 10th.

1)

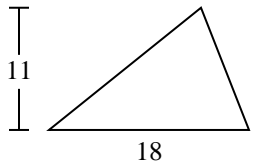

2)

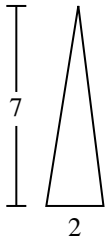

3)

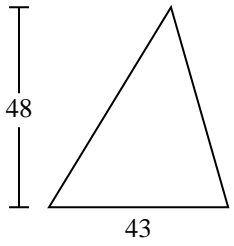

4)

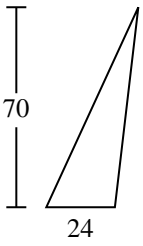

5)

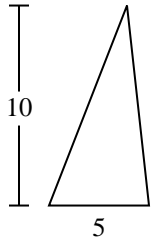

6)

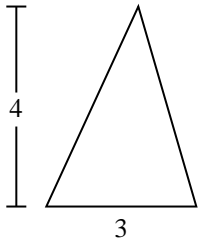

7)

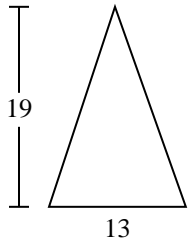

8)

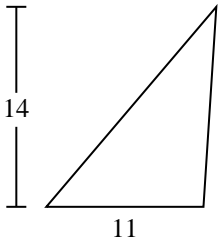

9)

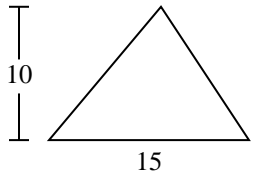

10)

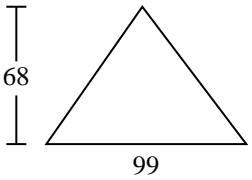

Answers

1. _____
2. _____
3. _____
4. _____
5. _____
6. _____
7. _____
8. _____
9. _____
10. _____

1-10	90	80	70	60	50	40	30	20	10	0

Finding Area of Triangles

Name: **Answer Key**

Find the area of the triangle. Round your answer to the nearest 10th.

1)

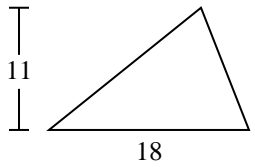

2)

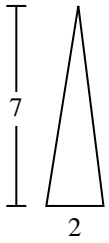

3)

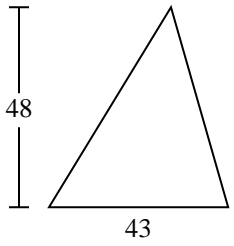

4)

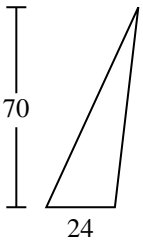

5)

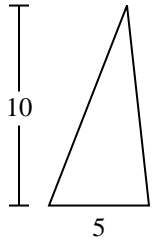

6)

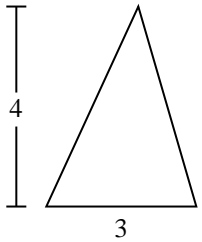

7)

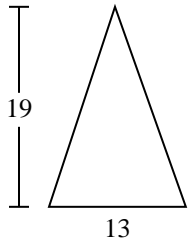

8)

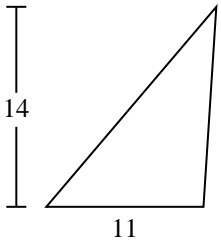

9)

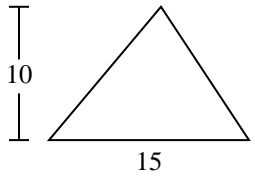

10)

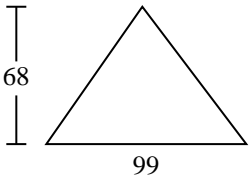

Answers

1. **99**
2. **7**
3. **1,032**
4. **840**
5. **25**
6. **6**
7. **123.5**
8. **77**
9. **75**
10. **3,366**

1-10	90	80	70	60	50	40	30	20	10	0

Finding Area of Triangles

Name:

Find the area of the triangle. Round your answer to the nearest 10th.

77	6	99	1,032	25
840	75	123.5	7	

1)

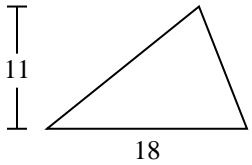

2)

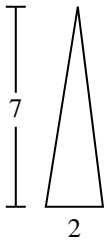

3)

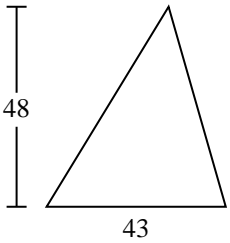

4)

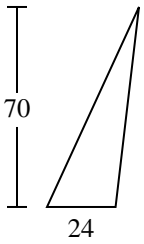

5)

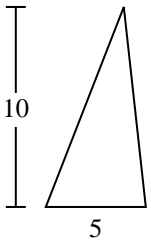

6)

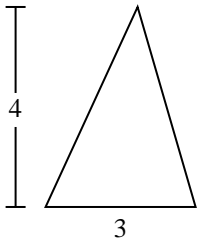

7)

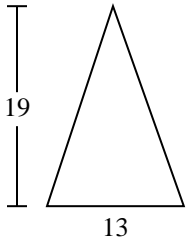

8)

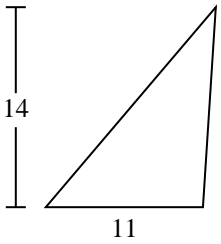

9)

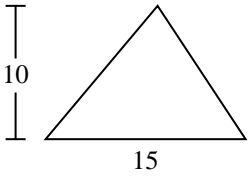

Answers

1. _____
2. _____
3. _____
4. _____
5. _____
6. _____
7. _____
8. _____
9. _____

1-9	89	78	67	56	44	33	22	11	0