Division With Tape Diagram

Name:

Solve each problem.

1)

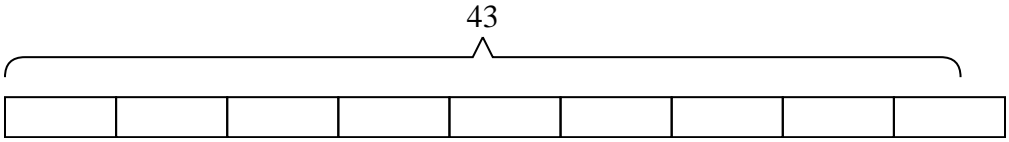

A flash drive could hold {five} gigs of data. If you needed to store {forty-three} gigs, how many flash drive would you need?

2)

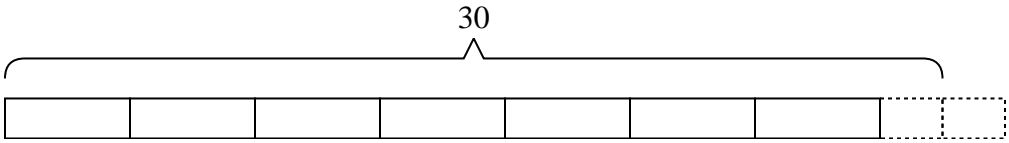

Rachel had {thirty} pennies. She wanted to place the pennies into {four} stacks, with the same amount in each stack. How many more pennies would she need so all the stacks would be equal?

3)

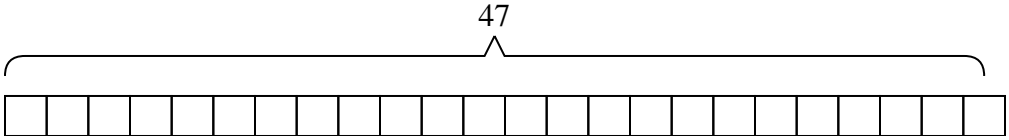

A truck can hold {two} boxes. If you needed to move {forty-seven} boxes across town, how many trips would you need to make?

4)

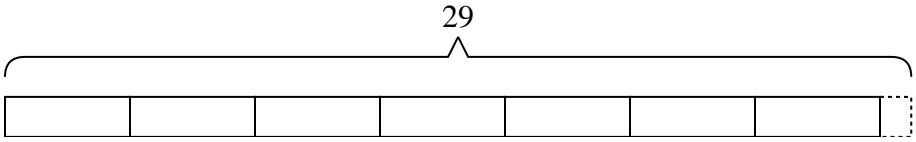

The roller coaster at the state fair costs {four} tickets per ride. If you had {twenty-nine} tickets, how many tickets would you have left if you rode it as many times as you could?

5)

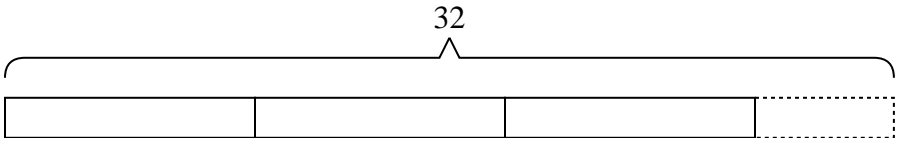

An industrial machine can make {thirty-two} crayons a day. If each box of crayons has {nine} crayons in it, how many full boxes does the machine make a day?

6)

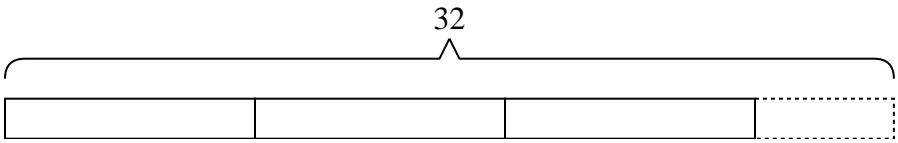

A baker had {nine} boxes for donuts. He ended up making {thirty-two} donuts and splitting them evenly between the boxes. How many extra donuts did he end up with?

Answers

1. _____
2. _____
3. _____
4. _____
5. _____
6. _____

1-6	83	67	50	33	17	0

Division With Tape Diagram

Name: **Answer Key**

Solve each problem.

1)

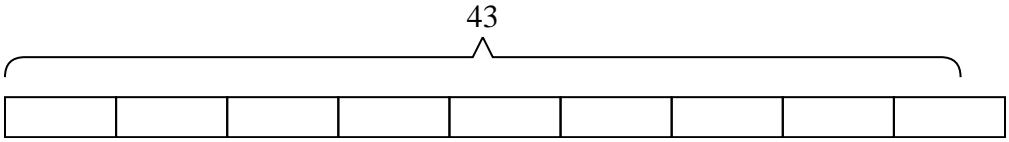

A flash drive could hold {five} gigs of data. If you needed to store {forty-three} gigs, how many flash drive would you need?

2)

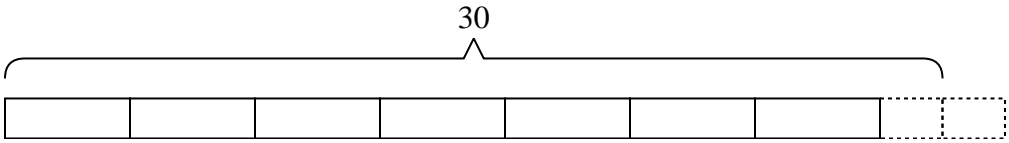

Rachel had {thirty} pennies. She wanted to place the pennies into {four} stacks, with the same amount in each stack. How many more pennies would she need so all the stacks would be equal?

3)

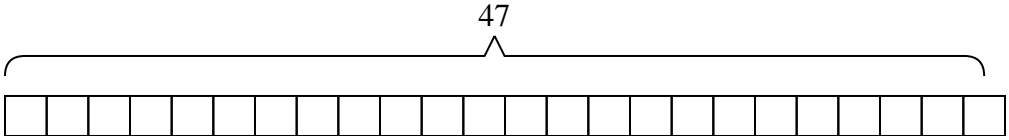

A truck can hold {two} boxes. If you needed to move {forty-seven} boxes across town, how many trips would you need to make?

4)

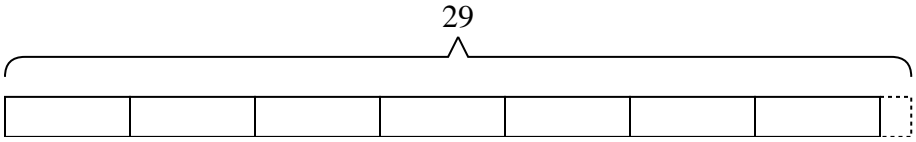

The roller coaster at the state fair costs {four} tickets per ride. If you had {twenty-nine} tickets, how many tickets would you have left if you rode it as many times as you could?

5)

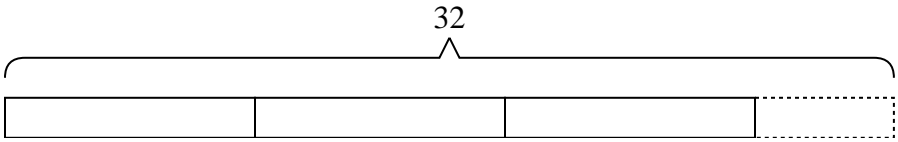

An industrial machine can make {thirty-two} crayons a day. If each box of crayons has {nine} crayons in it, how many full boxes does the machine make a day?

6)

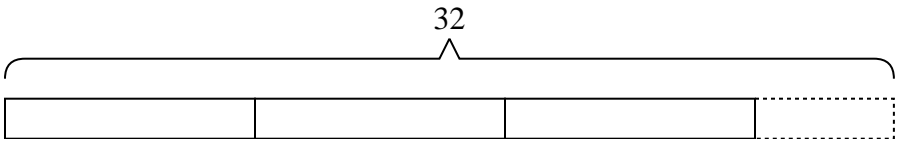

A baker had {nine} boxes for donuts. He ended up making {thirty-two} donuts and splitting them evenly between the boxes. How many extra donuts did he end up with?

Answers

1. **9**
2. **2**
3. **24**
4. **1**
5. **3**
6. **5**

1-6	83	67	50	33	17	0