# Addition With Tape Diagram

Name:

**Solve each problem.**

**1)** Bianca had 49 sheets of paper in her desk and 23 more in her backpack. How many did she have total?

**2)** Luke collected 14 cans to recycle on Monday and 47 more on Tuesday. How many cans did Luke collect all together?

**3)** Katie received 24 text messages before noon and another 28 after noon. How many text messages did Katie receive total?

**4)** Carol had 18 DS games and her friend had 44 games. How many do they have total?

**5)** A restaurant sold 25 sodas in the morning and 42 in the afternoon. How many sodas did they sell total?

**6)** On Facebook Olivia had 20 photos of her friends and 32 photos of her family. How many photos did she have total?

**7)** A clown gave away 43 balloons to girls and 45 balloons to boys. How many balloons did he give away total?

**Answers**

1. _____
2. _____
3. _____
4. _____
5. _____
6. _____
7. _____

| 1-7 | 86 | 71 | 57 | 43 | 29 | 14 | 0 |
|---|---|---|---|---|---|---|---|

Addition With Tape Diagram

Name: **Answer Key**

**Solve each problem.**

**1)**

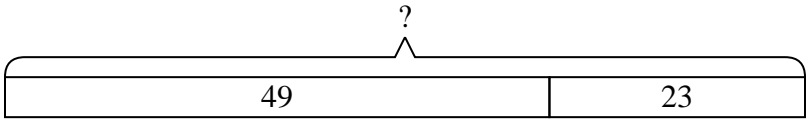

Bianca had 49 sheets of paper in her desk and 23 more in her backpack. How many did she have total?

**2)**

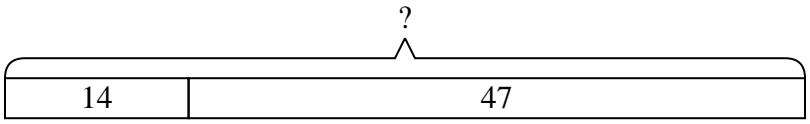

Luke collected 14 cans to recycle on Monday and 47 more on Tuesday. How many cans did Luke collect all together?

**3)**

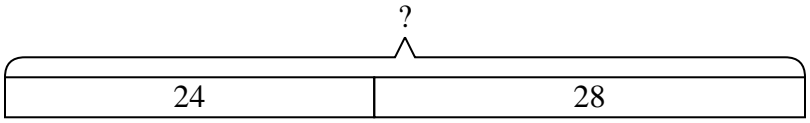

Katie received 24 text messages before noon and another 28 after noon. How many text messages did Katie receive total?

**4)**

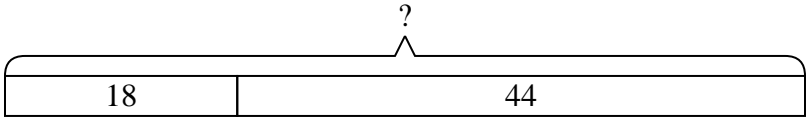

Carol had 18 DS games and her friend had 44 games. How many do they have total?

**5)**

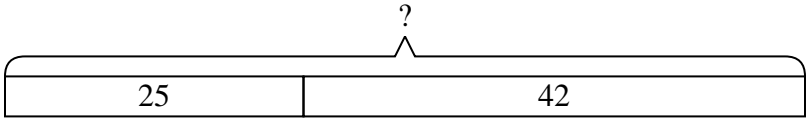

A restaurant sold 25 sodas in the morning and 42 in the afternoon. How many sodas did they sell total?

**6)**

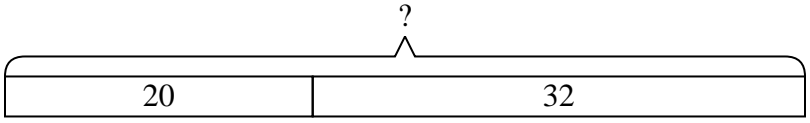

On Facebook Olivia had 20 photos of her friends and 32 photos of her family. How many photos did she have total?

**7)**

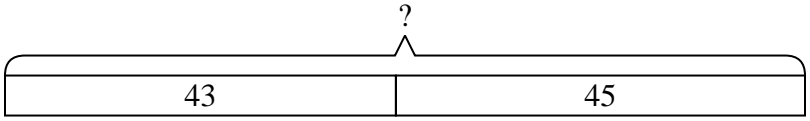

A clown gave away 43 balloons to girls and 45 balloons to boys. How many balloons did he give away total?

**Answers**

1. **72**
2. **61**
3. **52**
4. **62**
5. **67**
6. **52**
7. **88**



| 1-7 | 86 | 71 | 57 | 43 | 29 | 14 | 0 |
|---|---|---|---|---|---|---|---|