Addition With Tape Diagram

Name:

Solve each problem.

1) Amy picked up 46 pieces of paper from the floor. If Dave picked up 30 pieces, how many did they pick up total?

2) Sam had 16 books. During the book fair he bought 19 more. How many books did Sam have total?

3) For a party George spent 19 dollars on food and 47 dollars on drinks. How much did George spend total?

4) Paige had 20 pieces of candy. Her friend gave her 38 more pieces. How many pieces of candy did Paige have total?

5) Tom had $14. Later he sold some of his old toys and got another $34. How much money does he have total?

6) Janet spent 47 minutes drawing at school and 20 minutes drawing at home. How many minutes total did she spend drawing?

7) Frank had 31 dollars saved up. After doing some chores his mother gave him another 43 dollars. How much money does he have total?

Answers

1. _____
2. _____
3. _____
4. _____
5. _____
6. _____
7. _____

1-7	86	71	57	43	29	14	0

Addition With Tape Diagram

Name: **Answer Key**

Solve each problem.

1)

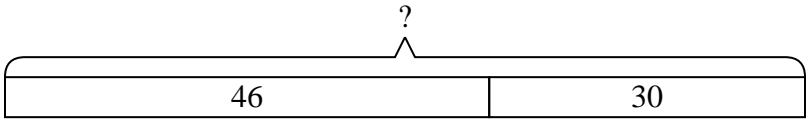

Amy picked up 46 pieces of paper from the floor. If Dave picked up 30 pieces, how many did they pick up total?

2)

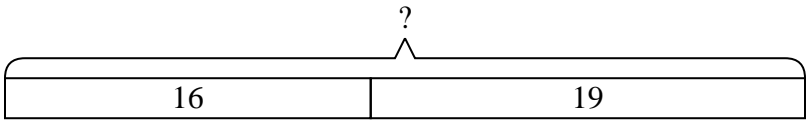

Sam had 16 books. During the book fair he bought 19 more. How many books did Sam have total?

3)

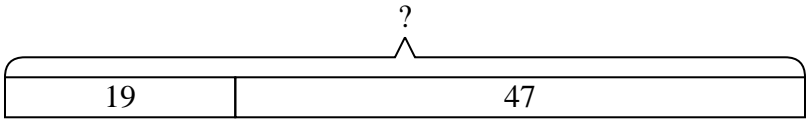

For a party George spent 19 dollars on food and 47 dollars on drinks. How much did George spend total?

4)

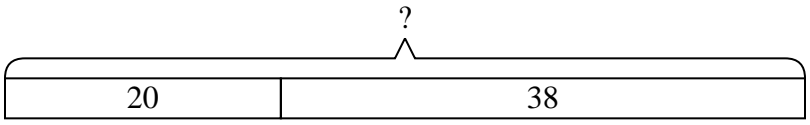

Paige had 20 pieces of candy. Her friend gave her 38 more pieces. How many pieces of candy did Paige have total?

5)

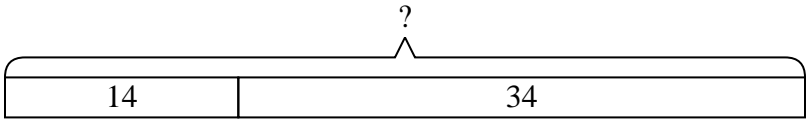

Tom had $14. Later he sold some of his old toys and got another $34. How much money does he have total?

6)

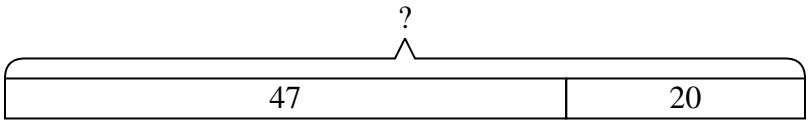

Janet spent 47 minutes drawing at school and 20 minutes drawing at home. How many minutes total did she spend drawing?

7)

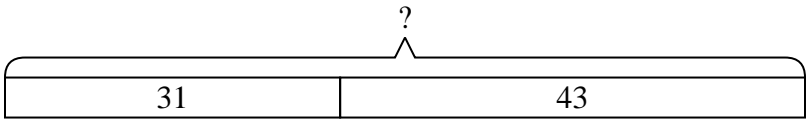

Frank had 31 dollars saved up. After doing some chores his mother gave him another 43 dollars. How much money does he have total?

Answers

1. **76**
2. **35**
3. **66**
4. **58**
5. **48**
6. **67**
7. **74**

1-7	86	71	57	43	29	14	0