Addition With Tape Diagram

Name:

Solve each problem.

1) In the first half of a trivia game John scored 26 points. In the second half he scored 28 points. How many points did he score total?

2) Kristine had $25 and Tiffany had $30. If they combined their money, how much would they have?

3) A fast food restaurant sold 22 small hotdogs and 42 large hotdogs. How many hotdogs did they sell total?

4) A pet store had 36 birds that talked and 50 that didn't. How many birds did the pet store have total?

5) Cody owned 29 baseball cards. For his birthday he got 39 more. How many cards does Cody have total?

6) Kaleb had 36 dollars saved up. After doing some chores his mother gave him another 23 dollars. How much money does he have total?

7) Maria had 19 books. If she bought 39 more at a yard sale how many would she have total?

Answers

1. _____
2. _____
3. _____
4. _____
5. _____
6. _____
7. _____

1-7	86	71	57	43	29	14	0

Addition With Tape Diagram

Name: **Answer Key**

Solve each problem.

1)

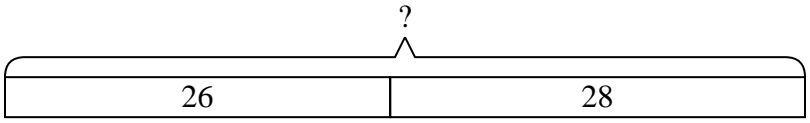

In the first half of a trivia game John scored 26 points. In the second half he scored 28 points. How many points did he score total?

2)

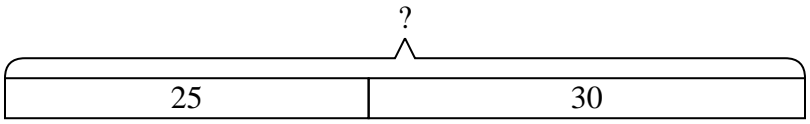

Kristine had $25 and Tiffany had $30. If they combined their money, how much would they have?

3)

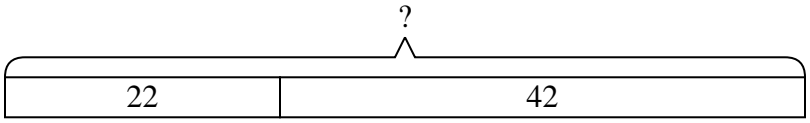

A fast food restaurant sold 22 small hotdogs and 42 large hotdogs. How many hotdogs did they sell total?

4)

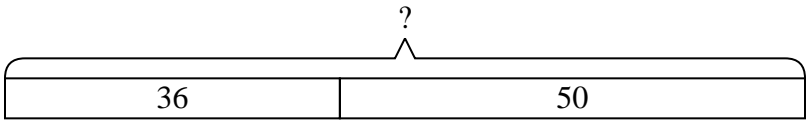

A pet store had 36 birds that talked and 50 that didn't. How many birds did the pet store have total?

5)

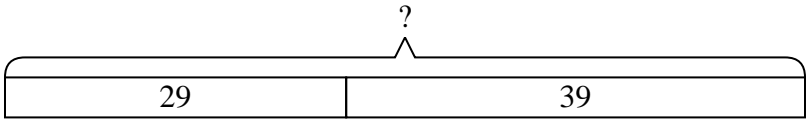

Cody owned 29 baseball cards. For his birthday he got 39 more. How many cards does Cody have total?

6)

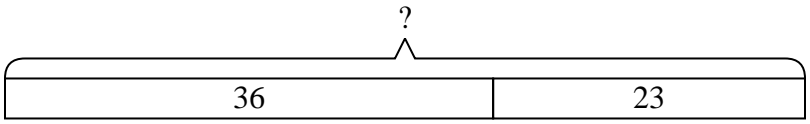

Kaleb had 36 dollars saved up. After doing some chores his mother gave him another 23 dollars. How much money does he have total?

7)

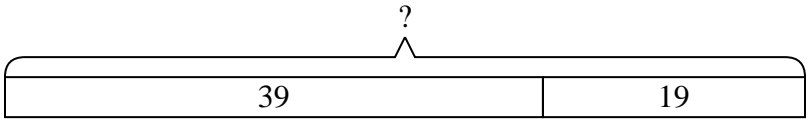

Maria had 19 books. If she bought 39 more at a yard sale how many would she have total?

Answers

1. **54**
2. **55**
3. **64**
4. **86**
5. **68**
6. **59**
7. **58**

1-7	86	71	57	43	29	14	0