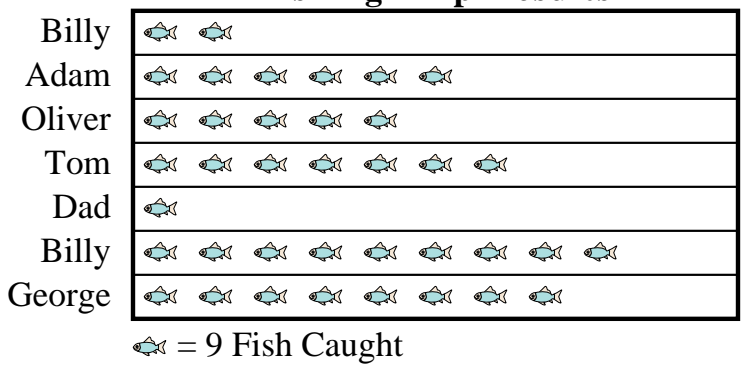

Adam's father took Adam and 5 friends on a fishing trip. They recorded the number of fish they caught using the pictograph below.

Fishing Trip Results

1) Who caught more fish, Billy or Adam?

2) How many fish did Oliver catch?

3) Who caught the most fish?

4) Who caught the fewest fish?

5) Who caught exactly 63 fish?

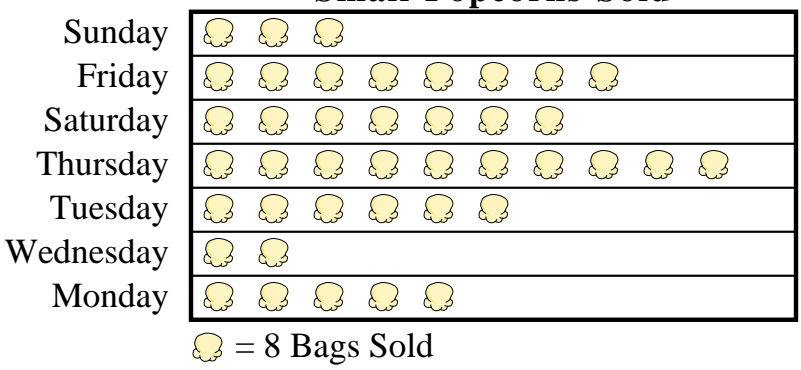

A movie theater was tracking the number of small popcorns they sold each day. They organized the information in the pictograph below.

Small Popcorns Sold

6) Which day did they sell exactly 80 bags?

7) Which day did they sell the most popcorn?

8) Which day did they sell more popcorn, Sunday or Friday?

9) How many bags did they sell on Saturday?

10) Which day did they sell the least amount of popcorn?

Answers

1. _____
2. _____
3. _____
4. _____
5. _____
6. _____
7. _____
8. _____
9. _____
10. _____

1-10	90	80	70	60	50	40	30	20	10	0

Name: **Answer Key**

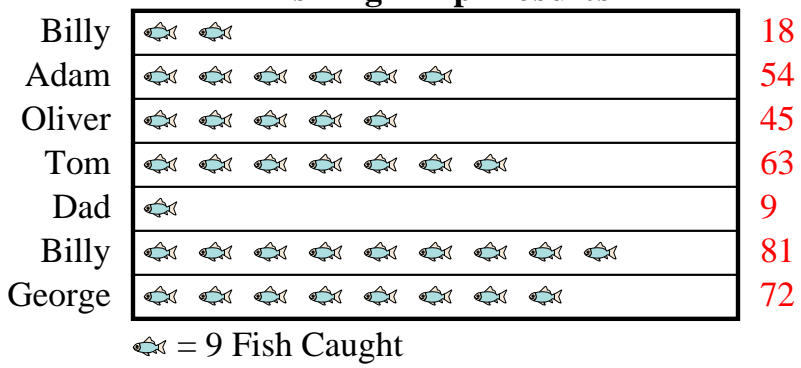

Adam's father took Adam and 5 friends on a fishing trip. They recorded the number of fish they caught using the pictograph below.

Fishing Trip Results

1) Who caught more fish, Billy or Adam?

2) How many fish did Oliver catch?

3) Who caught the most fish?

4) Who caught the fewest fish?

5) Who caught exactly 63 fish?

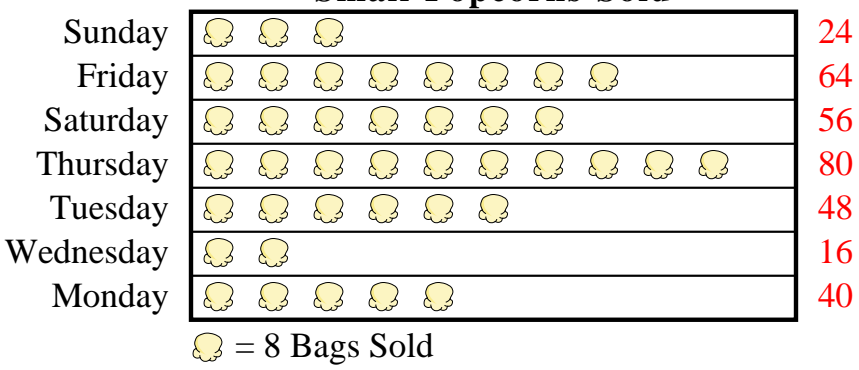

A movie theater was tracking the number of small popcorns they sold each day. They organized the information in the pictograph below.

Small Popcorns Sold

6) Which day did they sell exactly 80 bags?

7) Which day did they sell the most popcorn?

8) Which day did they sell more popcorn, Sunday or Friday?

9) How many bags did they sell on Saturday?

10) Which day did they sell the least amount of popcorn?

Answers

1. **Billy**
2. **45**
3. **Billy**
4. **Dad**
5. **Tom**
6. **Thursday**
7. **Thursday**
8. **Friday**
9. **56**
10. **Wednesday**

1-10	90	80	70	60	50	40	30	20	10	0