Matching Pictographs to Charts Name:

Determine which pictograph best represents the information in the chart.

1)

Year	Snow Days
1991	2
1992	6
1993	3
1994	10
1995	5

2)

Year	Snow Days
1991	7
1992	8
1993	10
1994	4
1995	5

3)

Year	Snow Days
1991	2
1992	7
1993	6
1994	10
1995	4

4)

Year	Snow Days
1991	7
1992	10
1993	3
1994	2
1995	8

5)

Year	Snow Days
1991	6
1992	9
1993	1
1994	8
1995	4

6)

Year	Snow Days
1991	9
1992	10
1993	1
1994	2
1995	6

A.

Year	Snow Days
1991	☂☂☂☂☂☂☂
1992	☂☂☂☂☂☂☂☂☂☂
1993	☂☂☂
1994	☂☂
1995	☂☂☂☂☂☂☂☂

Each ☂ = 1 day of snow

B.

Year	Snow Days
1991	☂☂☂☂☂☂☂☂☂
1992	☂☂☂☂☂☂☂☂☂☂
1993	☂
1994	☂☂
1995	☂☂☂☂☂☂

Each ☂ = 1 day of snow

C.

Year	Snow Days
1991	☂☂
1992	☂☂☂☂☂☂
1993	☂☂☂
1994	☂☂☂☂☂☂☂☂☂☂
1995	☂☂☂☂☂

Each ☂ = 1 day of snow

D.

Year	Snow Days
1991	☂☂☂☂☂☂
1992	☂☂☂☂☂☂☂☂☂
1993	☂
1994	☂☂☂☂☂☂☂☂
1995	☂☂☂☂

Each ☂ = 1 day of snow

E.

Year	Snow Days
1991	☂☂☂☂☂☂☂
1992	☂☂☂☂☂☂☂☂
1993	☂☂☂☂☂☂☂☂☂☂
1994	☂☂☂☂
1995	☂☂☂☂☂

Each ☂ = 1 day of snow

F.

Year	Snow Days
1991	☂☂
1992	☂☂☂☂☂☂☂
1993	☂☂☂☂☂☂
1994	☂☂☂☂☂☂☂☂☂☂
1995	☂☂☂☂

Each ☂ = 1 day of snow

Answers

1. _____
2. _____
3. _____
4. _____
5. _____
6. _____

1-6	83	67	50	33	17	0

Matching Pictographs to Charts

Name: **Answer Key**

Determine which pictograph best represents the information in the chart.

1)

Year	Snow Days
1991	2
1992	6
1993	3
1994	10
1995	5

2)

Year	Snow Days
1991	7
1992	8
1993	10
1994	4
1995	5

3)

Year	Snow Days
1991	2
1992	7
1993	6
1994	10
1995	4

4)

Year	Snow Days
1991	7
1992	10
1993	3
1994	2
1995	8

5)

Year	Snow Days
1991	6
1992	9
1993	1
1994	8
1995	4

6)

Year	Snow Days
1991	9
1992	10
1993	1
1994	2
1995	6

A.

Year	Snow Days
1991	☂☂☂☂☂☂☂
1992	☂☂☂☂☂☂☂☂☂☂
1993	☂☂☂
1994	☂☂
1995	☂☂☂☂☂☂☂☂

Each ☂ = 1 day of snow

B.

Year	Snow Days
1991	☂☂☂☂☂☂☂☂☂
1992	☂☂☂☂☂☂☂☂☂☂
1993	☂
1994	☂☂
1995	☂☂☂☂☂☂

Each ☂ = 1 day of snow

C.

Year	Snow Days
1991	☂☂
1992	☂☂☂☂☂☂
1993	☂☂☂
1994	☂☂☂☂☂☂☂☂☂☂
1995	☂☂☂☂☂

Each ☂ = 1 day of snow

D.

Year	Snow Days
1991	☂☂☂☂☂☂
1992	☂☂☂☂☂☂☂☂☂
1993	☂
1994	☂☂☂☂☂☂☂☂
1995	☂☂☂☂

Each ☂ = 1 day of snow

E.

Year	Snow Days
1991	☂☂☂☂☂☂☂
1992	☂☂☂☂☂☂☂☂
1993	☂☂☂☂☂☂☂☂☂☂
1994	☂☂☂☂
1995	☂☂☂☂☂

Each ☂ = 1 day of snow

F.

Year	Snow Days
1991	☂☂
1992	☂☂☂☂☂☂☂
1993	☂☂☂☂☂☂
1994	☂☂☂☂☂☂☂☂☂☂
1995	☂☂☂☂

Each ☂ = 1 day of snow

Answers

1. C
2. E
3. F
4. A
5. D
6. B

1-6	83	67	50	33	17	0