Filling in NumberLines

Name:

Fill in the blanks on the number line. Each numberline increments by 1.

1)

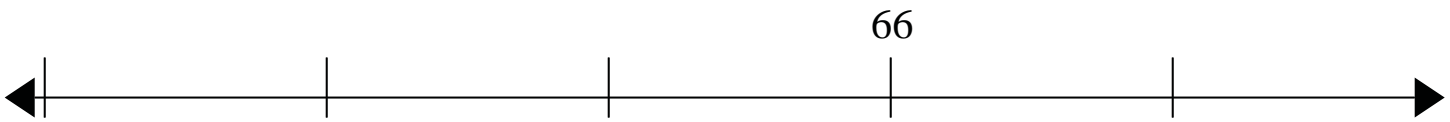

2)

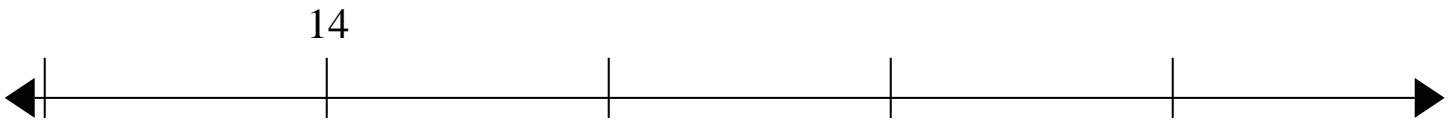

3)

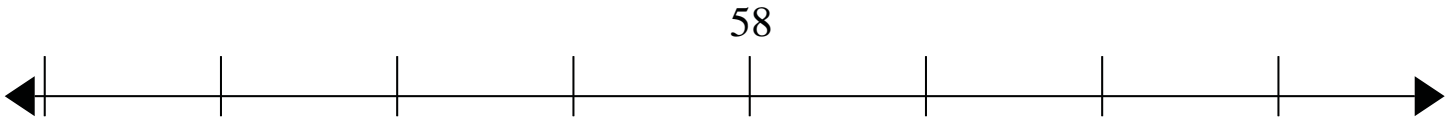

4)

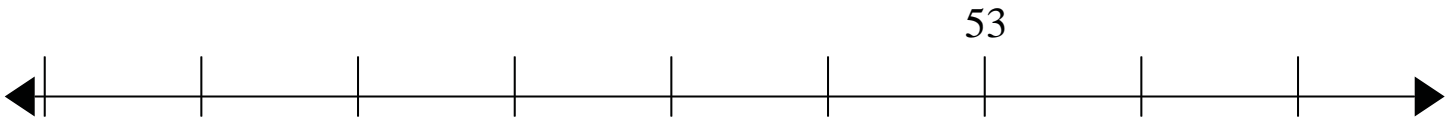

5)

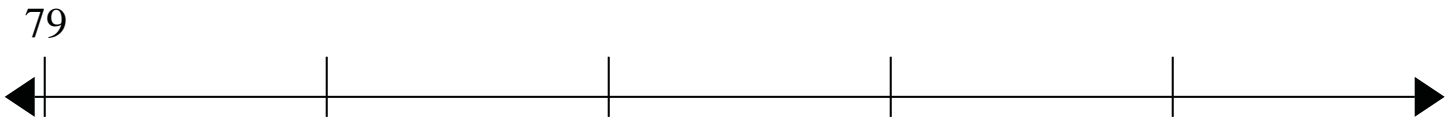

6)

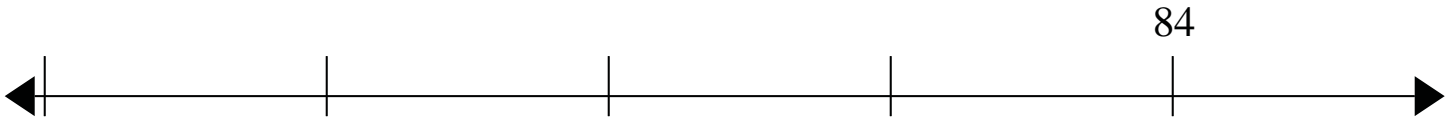

7)

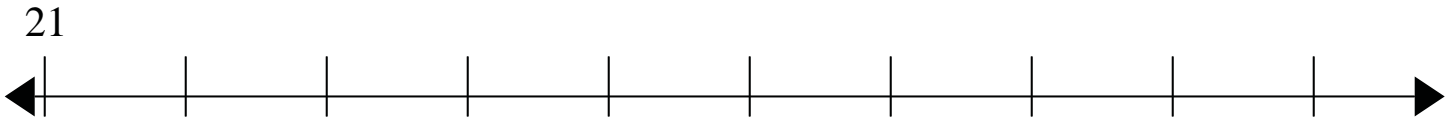

8)

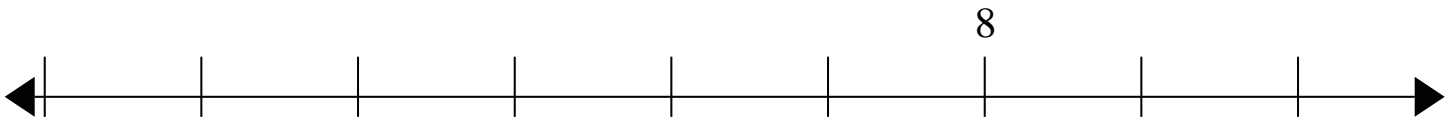

9)

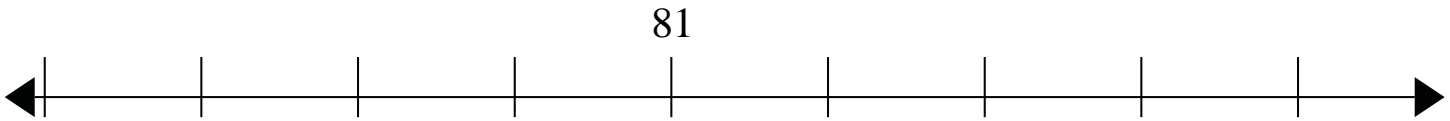

10)

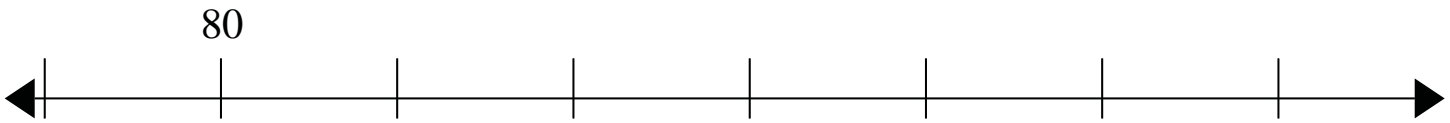

1-10	90	80	70	60	50	40	30	20	10	0

Filling in NumberLines

Name: **Answer Key**

Fill in the blanks on the number line. Each numberline increments by 1.

1) 63 64 65 66 67

2) 13 14 15 16 17

3) 54 55 56 57 58 59 60 61

4) 47 48 49 50 51 52 53 54 55

5) 79 80 81 82 83

6) 80 81 82 83 84

7) 21 22 23 24 25 26 27 28 29 30

8) 2 3 4 5 6 7 8 9 10

9) 77 78 79 80 81 82 83 84 85

10) 79 80 81 82 83 84 85 86

1-10	90	80	70	60	50	40	30	20	10	0