Filling in NumberLines Name:

**Fill in the blanks on the number line. Each numberline increments by 1.**

**1)**

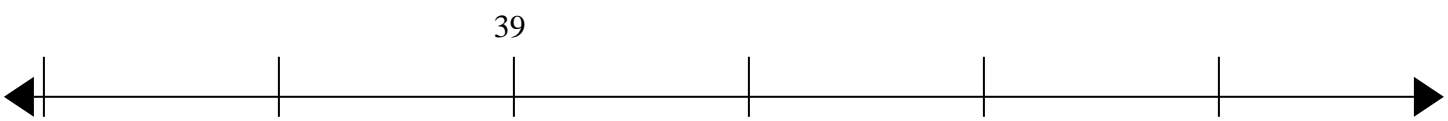


**2)**

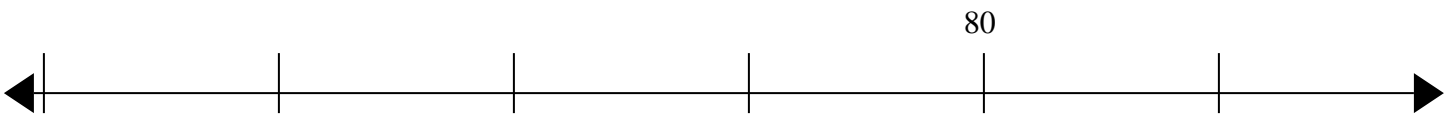


**3)**

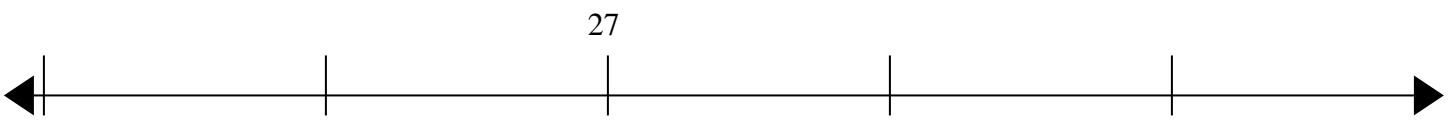


**4)**

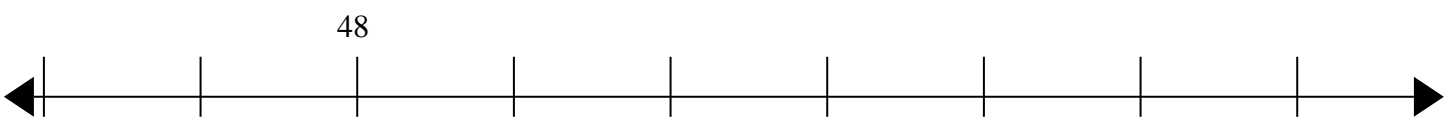


**5)**

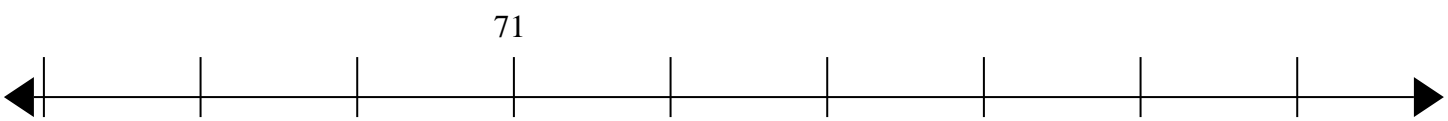


**6)**

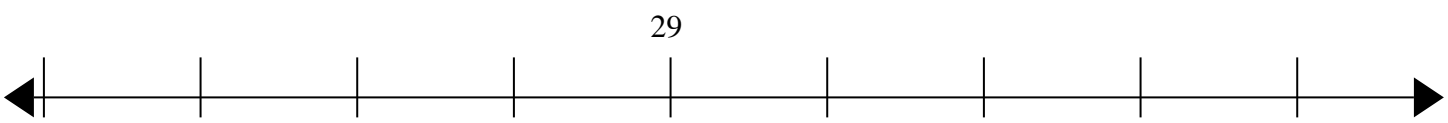


**7)**

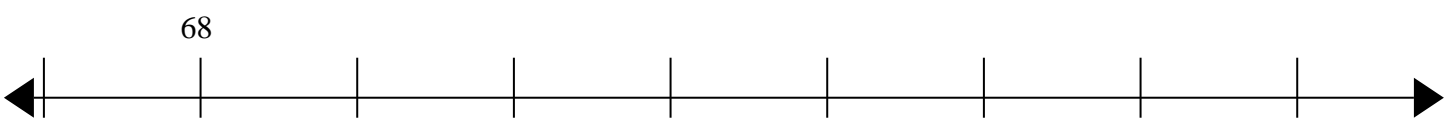


**8)**

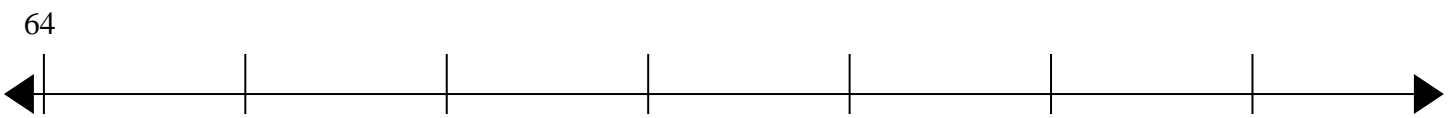


**9)**

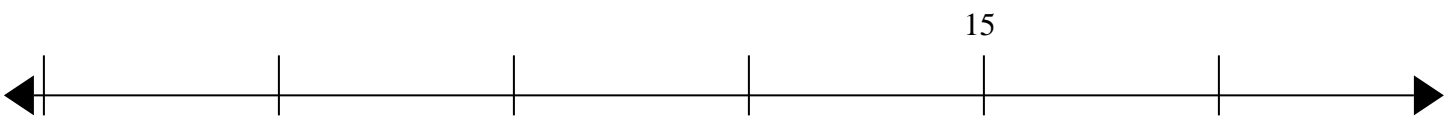


**10)**

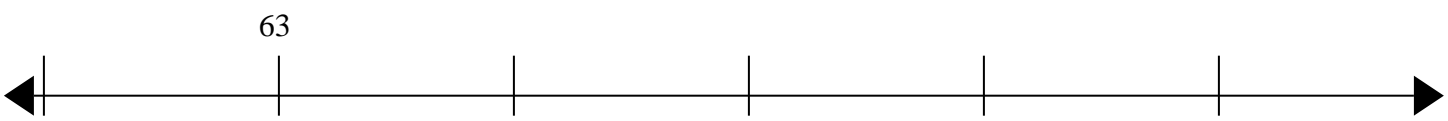




| 1-10 | 90 | 80 | 70 | 60 | 50 | 40 | 30 | 20 | 10 | 0 |
|---|---|---|---|---|---|---|---|---|---|---|

Filling in NumberLines Name: **Answer Key**

**Fill in the blanks on the number line. Each numberline increments by 1.**

**1)** 37 38 39 40 41 42

**2)** 76 77 78 79 80 81

**3)** 25 26 27 28 29

**4)** 46 47 48 49 50 51 52 53 54

**5)** 68 69 70 71 72 73 74 75 76

**6)** 25 26 27 28 29 30 31 32 33

**7)** 67 68 69 70 71 72 73 74 75

**8)** 64 65 66 67 68 69 70

**9)** 11 12 13 14 15 16

**10)** 62 63 64 65 66 67



| 1-10 | 90 | 80 | 70 | 60 | 50 | 40 | 30 | 20 | 10 | 0 |
|---|---|---|---|---|---|---|---|---|---|---|