Finding Even or Odd (Visual)

Name:

Determine if the number of shapes in the box is even or odd.

1)

♥♥♥♥♥♥
♥♥♥♥♥

2)

■■■■■■
■

3)

○○○
○○○
○○○
○○○
○○○

4)

♦♦♦♦
♦♦♦♦
♦♦♦♦
♦

5)

■■■■■■

6)

♫♫♫
♫♫♫
♫♫♫

7)

●●●●●●●
●●●●●●●
●●●●●

8)

○○○○○
○○○○○
○○○○○
○○

9)

ΔΔΔΔΔΔ
ΔΔΔΔΔΔ
ΔΔΔΔΔΔ
ΔΔ

10)

♥♥♥♥♥♥♥
♥♥♥♥♥♥♥
♥♥

Answers

1. _____
2. _____
3. _____
4. _____
5. _____
6. _____
7. _____
8. _____
9. _____
10. _____

1-10	90	80	70	60	50	40	30	20	10	0

Finding Even or Odd (Visual)

Name: **Answer Key**

Determine if the number of shapes in the box is even or odd.

1) ♥♥♥♥♥♥ ♥♥♥♥♥ **11**

2) ■■■■■■ ■ **7**

3) ○○○ ○○○ ○○○ ○○○ ○○○ **15**

4) ♦♦♦♦ ♦♦♦♦ ♦♦♦♦ ♦ **13**

5) ■■■■■■ **6**

6) ♫♫♫ ♫♫♫ ♫♫♫ **9**

7) ●●●●●●● ●●●●●●● ●●●●● **19**

8) ○○○○○ ○○○○○ ○○○○○ ○○ **17**

9) ΔΔΔΔΔΔ ΔΔΔΔΔΔ ΔΔΔΔΔΔ ΔΔ **20**

10) ♥♥♥♥♥♥♥ ♥♥♥♥♥♥♥ ♥♥ **16**

Answers

1. Odd
2. Odd
3. Odd
4. Odd
5. Even
6. Odd
7. Odd
8. Odd
9. Even
10. Even

1-10	90	80	70	60	50	40	30	20	10	0