Finding Even or Odd (Visual)

Name:

Determine if the number of shapes in the box is even or odd.

1) ♦♦♦♦♦♦♦♦
♦♦♦

2) ♥♥♥♥♥
♥♥♥♥♥

3) ○○○○○○
○○

4) ○○○○
○○○○
○○○○
○○○○
○○○○

5) ●●●●●●

6) ♥♥♥♥♥
♥♥♥♥♥
♥♥♥

7) ♫♫♫♫♫
♫♫♫♫♫
♫♫♫♫♫
♫♫♫

8) ■■■■■■■■■■
■■

9) ΔΔΔΔΔΔΔ

10) ΔΔΔΔΔΔΔΔΔΔΔ
ΔΔΔΔΔΔΔ

Answers

1. _____
2. _____
3. _____
4. _____
5. _____
6. _____
7. _____
8. _____
9. _____
10. _____

1-10	90	80	70	60	50	40	30	20	10	0

Finding Even or Odd (Visual)

Name: **Answer Key**

Determine if the number of shapes in the box is even or odd.

1) ♦♦♦♦♦♦♦♦ ♦♦♦ **11**

2) ♥♥♥♥♥ ♥♥♥♥♥ **10**

3) ○○○○○○ ○○ **8**

4) ○○○○ ○○○○ ○○○○ ○○○○ ○○○○ **20**

5) ●●●●●● **6**

6) ♥♥♥♥♥ ♥♥♥♥♥ ♥♥♥ **13**

7) ♫♫♫♫♫ ♫♫♫♫♫ ♫♫♫♫♫ ♫♫♫ **18**

8) ■■■■■■■■■■ ■■ **12**

9) ΔΔΔΔΔΔΔ **7**

10) ΔΔΔΔΔΔΔΔΔΔΔ ΔΔΔΔΔΔΔ **17**

Answers

1. Odd
2. Even
3. Even
4. Even
5. Even
6. Odd
7. Even
8. Even
9. Odd
10. Odd

1-10	90	80	70	60	50	40	30	20	10	0