# Matching Clocks

Name:

**Match the analog clock on the top to the digital clock on the bottom.**

1) 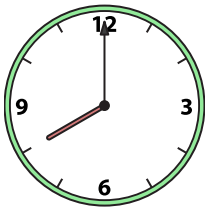
2) 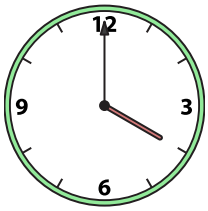
3) 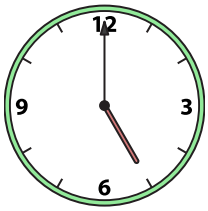
4) 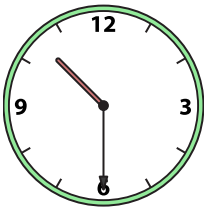

5) 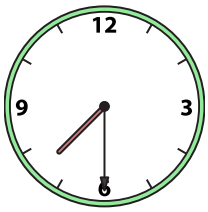
6) 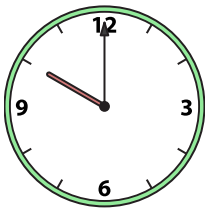
7) 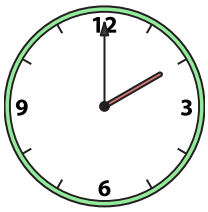
8) 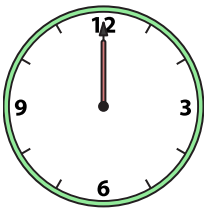

9) 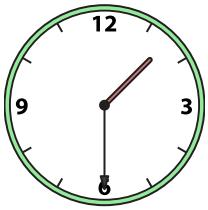
10) 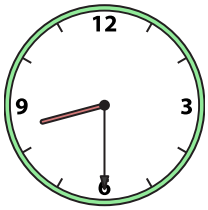
11) 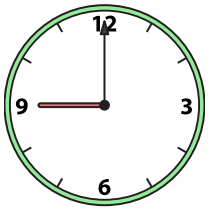
12) 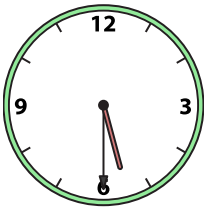

13) 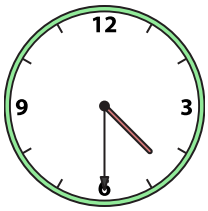
14) 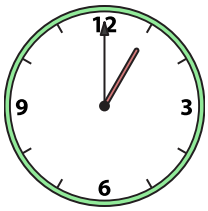
15) 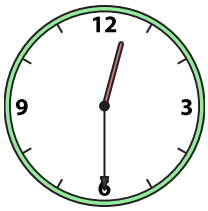
16) 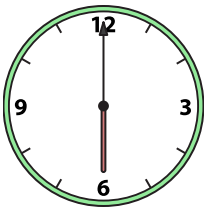

A) 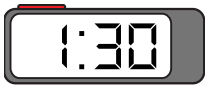

B) 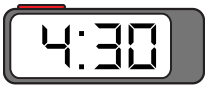

C) 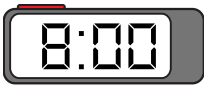

D) 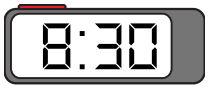


E) 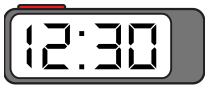

F) 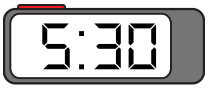

G) 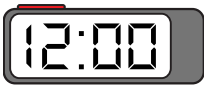

H) 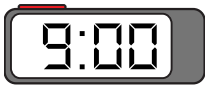


I) 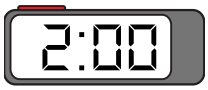

J) 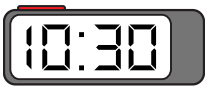

K) 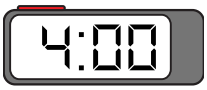

L) 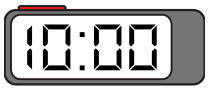


M) 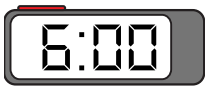

N) 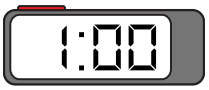

O) 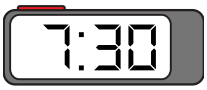

P) 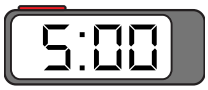


## Answers

1. _____
2. _____
3. _____
4. _____
5. _____
6. _____
7. _____
8. _____
9. _____
10. _____
11. _____
12. _____
13. _____
14. _____
15. _____
16. _____

| | | | | | | | | | | |
|---|---|---|---|---|---|---|---|---|---|---|
| 1-10 | 94 | 88 | 81 | 75 | 69 | 63 | 56 | 50 | 44 | 38 |
| 11-16 | 31 | 25 | 19 | 13 | 6 | 0 | | | | |

# Matching Clocks

Name: **Answer Key**

**Match the analog clock on the top to the digital clock on the bottom.**

1) 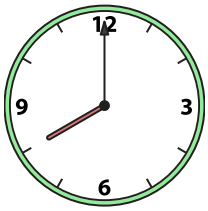
2) 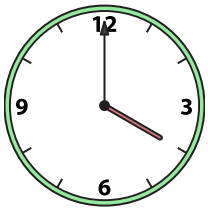
3) 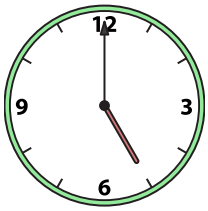
4) 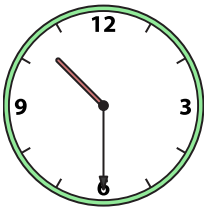

5) 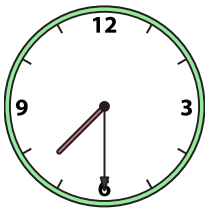
6) 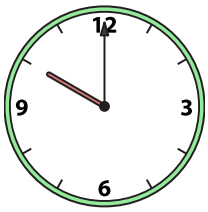
7) 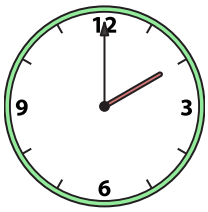
8) 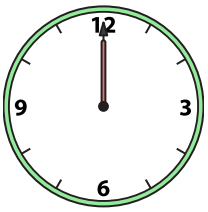

9) 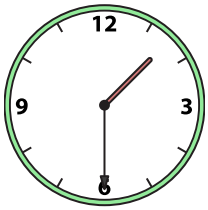
10) 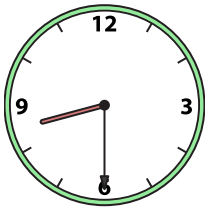
11) 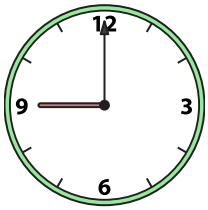
12) 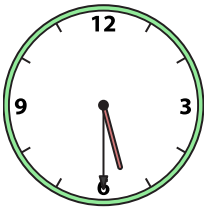

13) 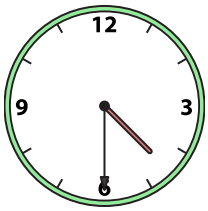
14) 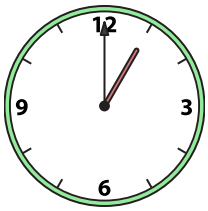
15) 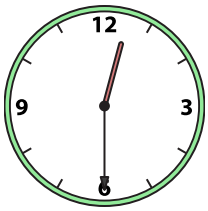
16) 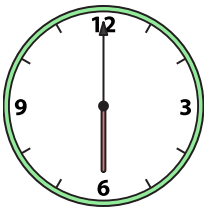

A) 1:30
B) 4:30
C) 8:00
D) 8:30

E) 12:30
F) 5:30
G) 12:00
H) 9:00

I) 2:00
J) 10:30
K) 4:00
L) 10:00

M) 6:00
N) 1:00
O) 7:30
P) 5:00

## Answers

1. C
2. K
3. P
4. J
5. O
6. L
7. I
8. G
9. A
10. D
11. H
12. F
13. B
14. N
15. E
16. M



| | | | | | | | | | | |
|---|---|---|---|---|---|---|---|---|---|---|
| 1-10 | 94 | 88 | 81 | 75 | 69 | 63 | 56 | 50 | 44 | 38 |
| 11-16 | 31 | 25 | 19 | 13 | 6 | 0 | | | | |