Creating Clocks Name:

Draw the hour and minute hand on the clocks so they represent the time shown.

1) 8:35

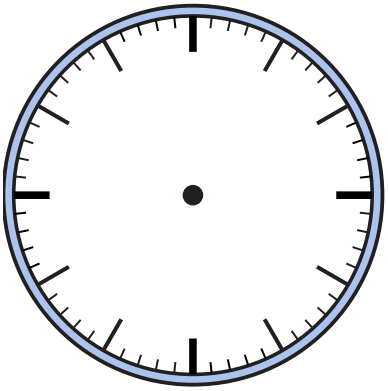

2) 1:40

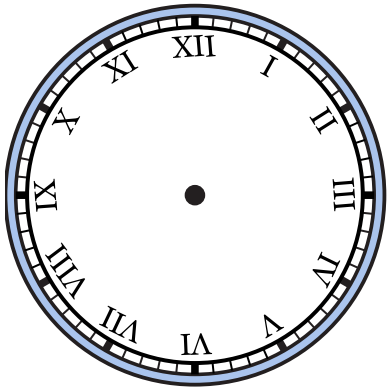

3)

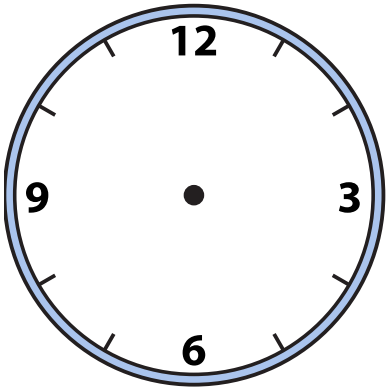

10:20

4) 6:25

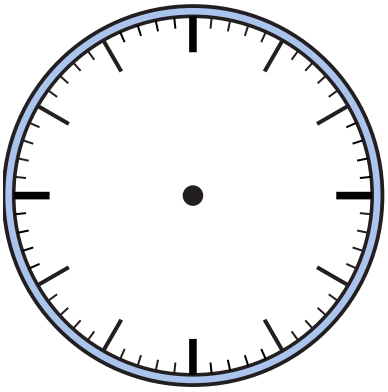

5) 9:10

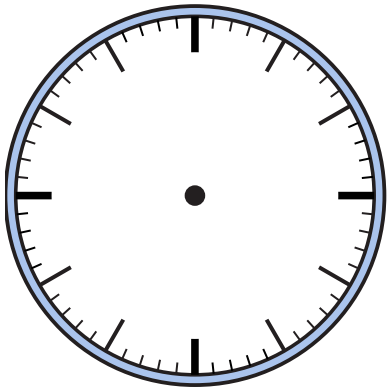

6) 2:50

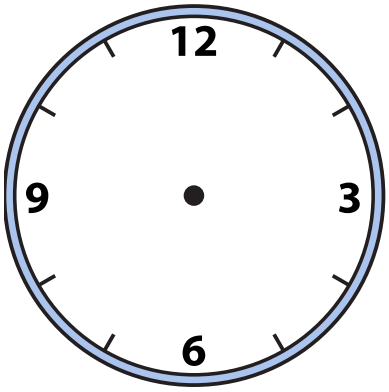

7) 2:00

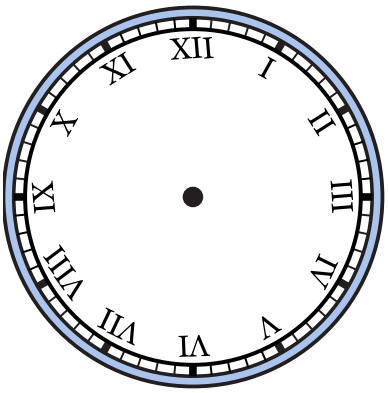

8) 9:15

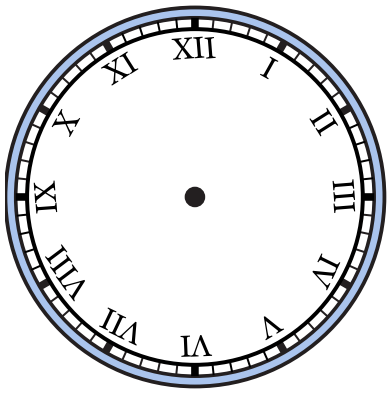

9)

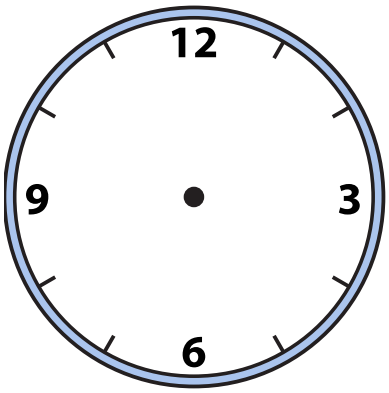

11:10

1-9	89	78	67	56	44	33	22	11	0

Draw the hour and minute hand on the clocks so they represent the time shown.

1) 8:35

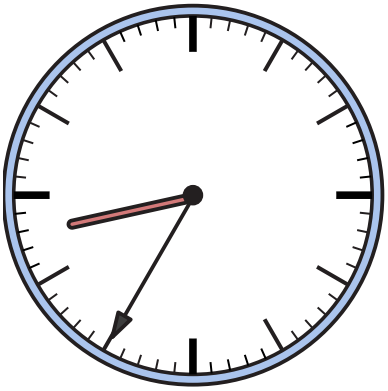

2) 1:40

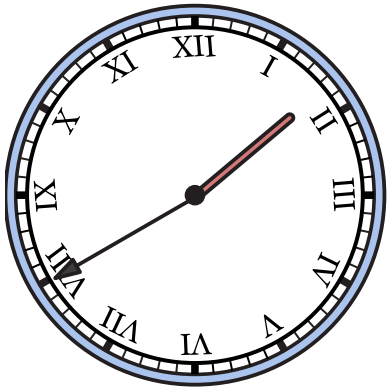

3)

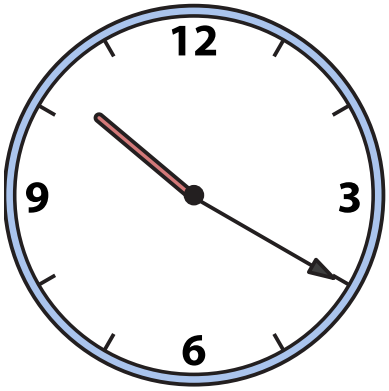

10:20

4) 6:25

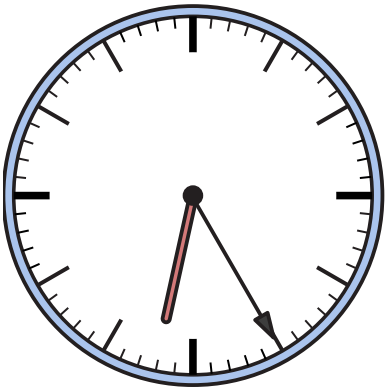

5) 9:10

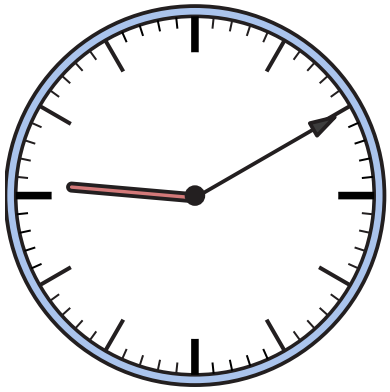

6) 2:50

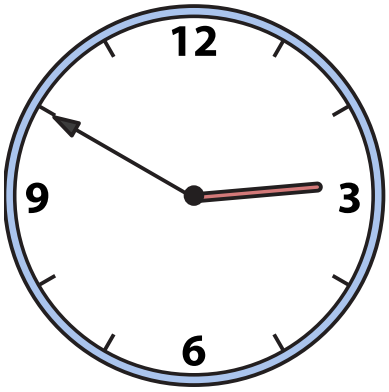

7) 2:00

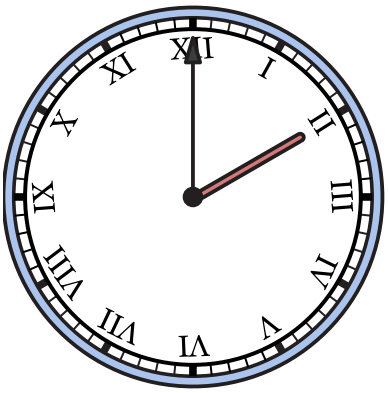

8) 9:15

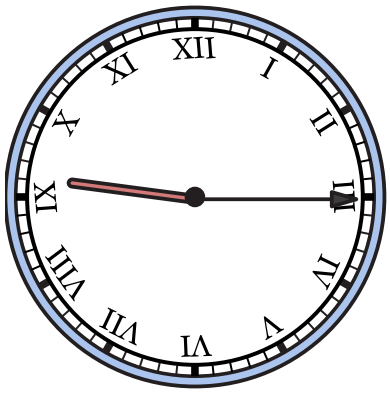

9)

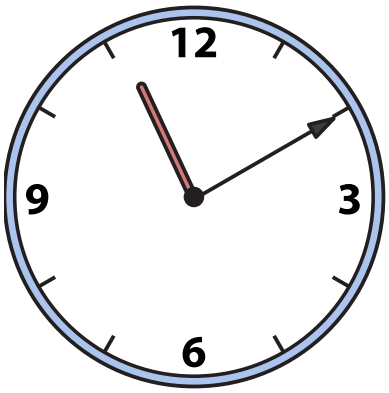

11:10

1-9	89	78	67	56	44	33	22	11	0