Creating Clocks Name:

Draw the hour and minute hand on the clocks so they represent the time shown.

1)

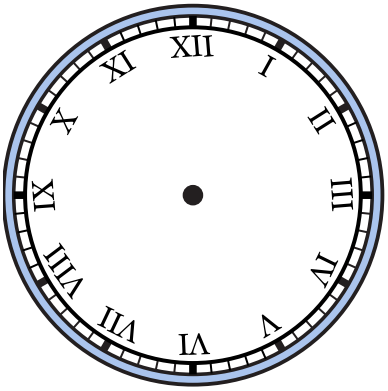

12:45

2) 3:05

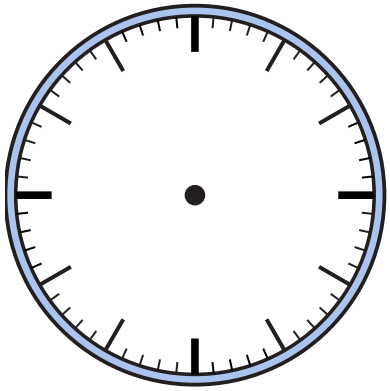

3)

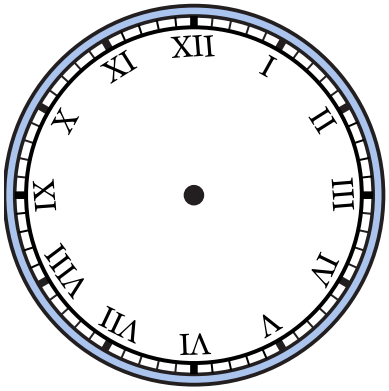

11:40

4)

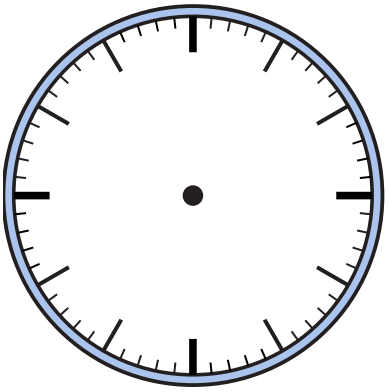

12:10

5)

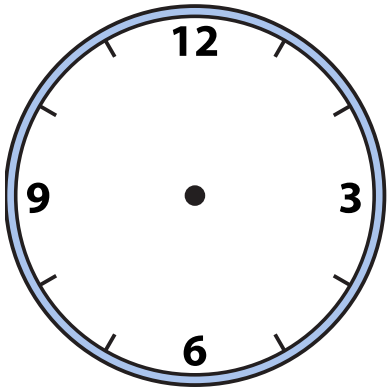

11:25

6) 5:55

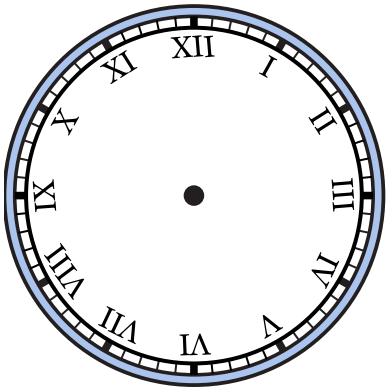

7) 3:00

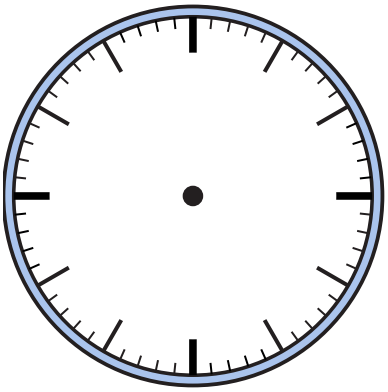

8)

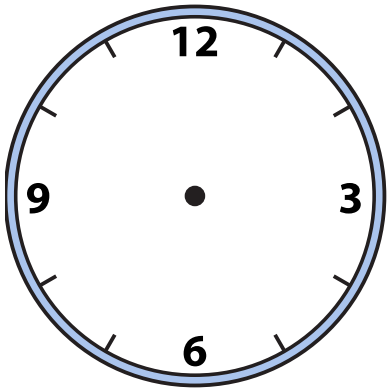

11:10

9) 2:05

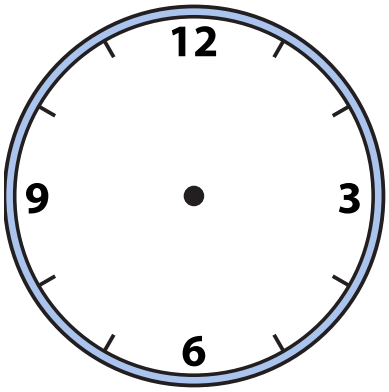

1-9	89	78	67	56	44	33	22	11	0

Creating Clocks

Name: **Answer Key**

Draw the hour and minute hand on the clocks so they represent the time shown.

1)

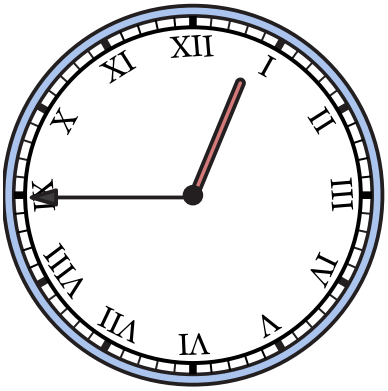

12:45

2) 3:05

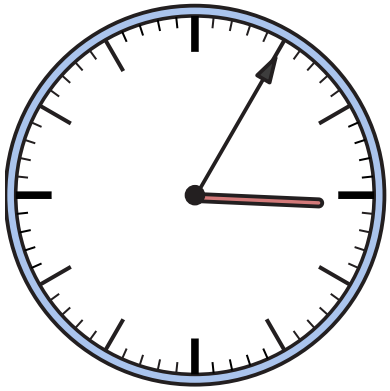

3)

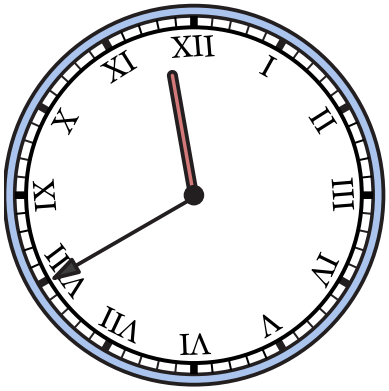

11:40

4)

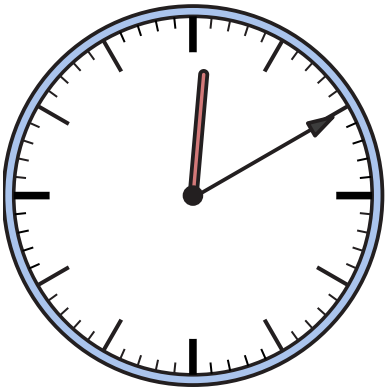

12:10

5)

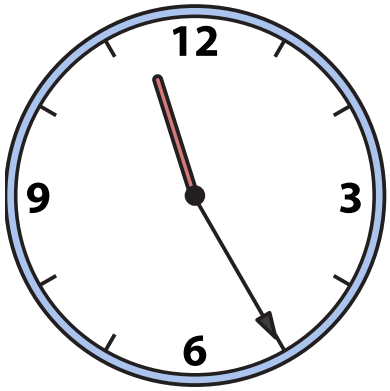

11:25

6) 5:55

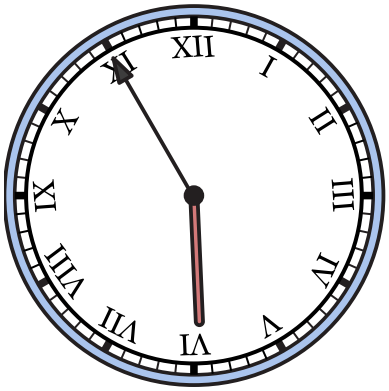

7) 3:00

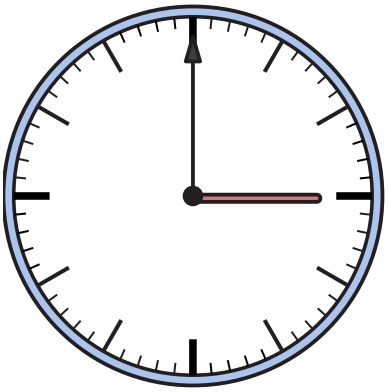

8)

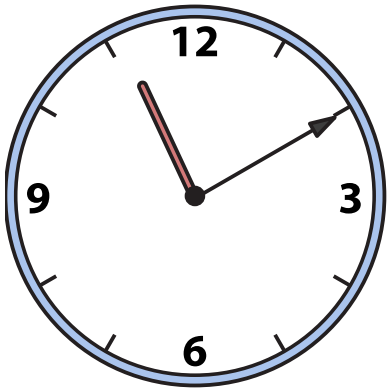

11:10

9) 2:05

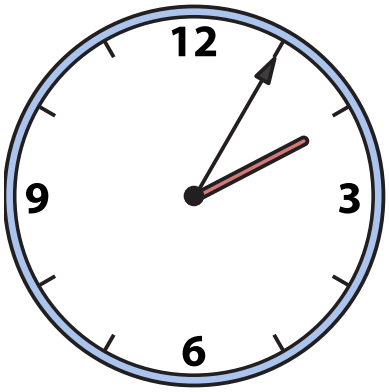

1-9	89	78	67	56	44	33	22	11	0