Creating Clocks Name:

Draw the hour and minute hand on the clocks so they represent the time shown.

1) 3:54

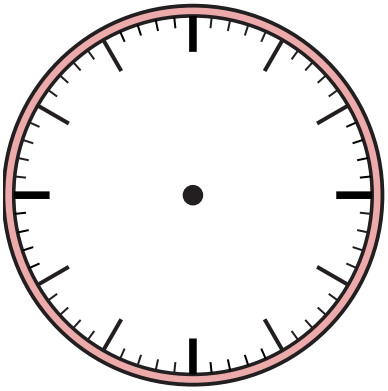

2) 3:11

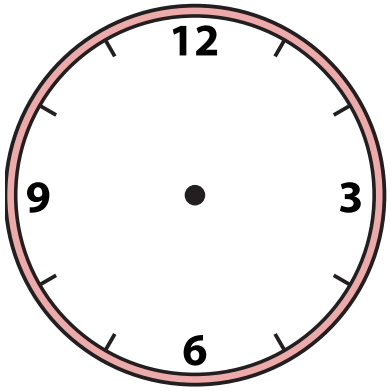

3) 6:06

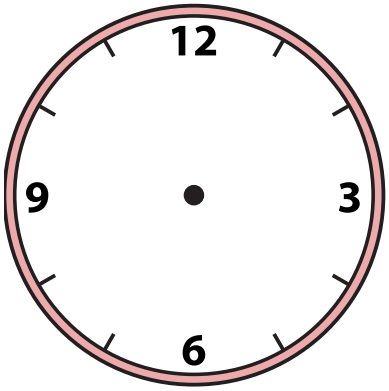

4) 1:21

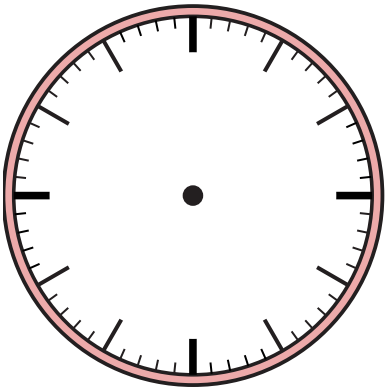

5)

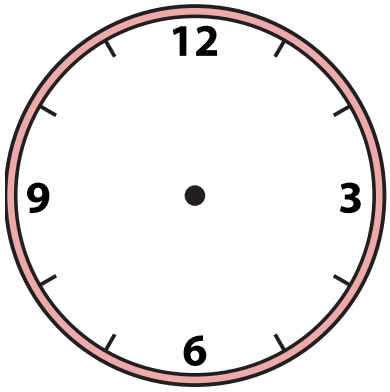

12:02

6) 7:15

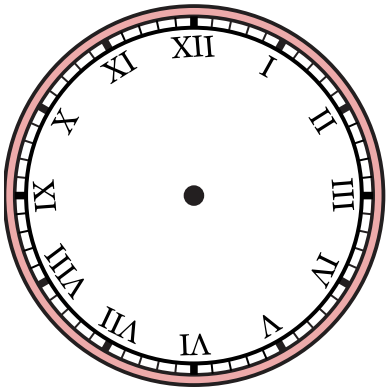

7) 6:03

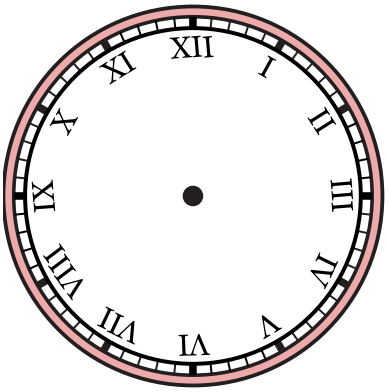

8) 3:59

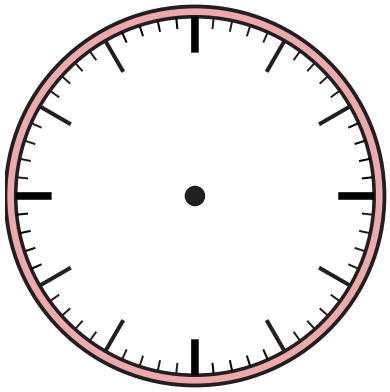

9) 2:59

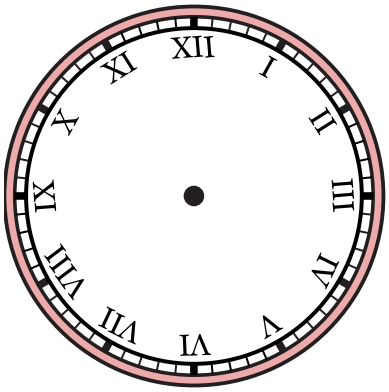

1-9	89	78	67	56	44	33	22	11	0

Creating Clocks

Name: **Answer Key**

Draw the hour and minute hand on the clocks so they represent the time shown.

1) 3:54

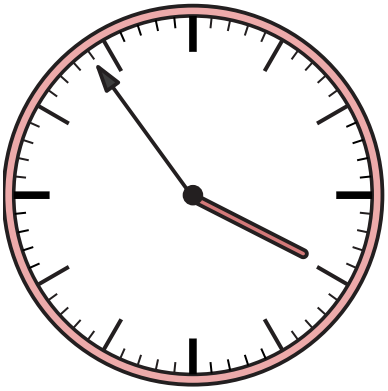

2) 3:11

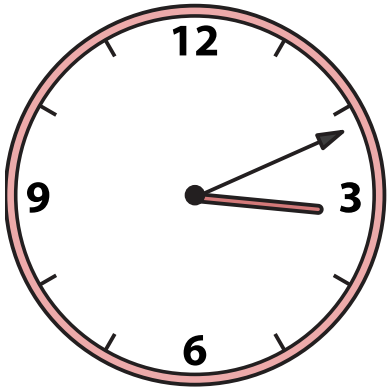

3) 6:06

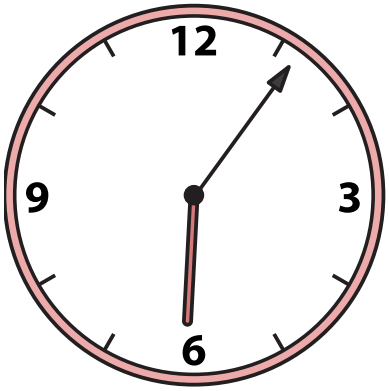

4) 1:21

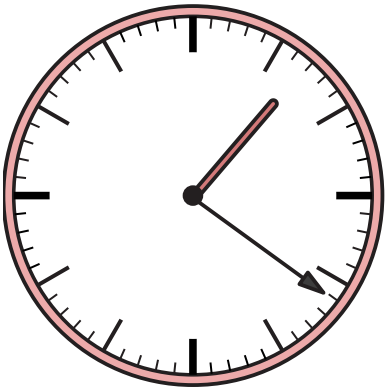

5)

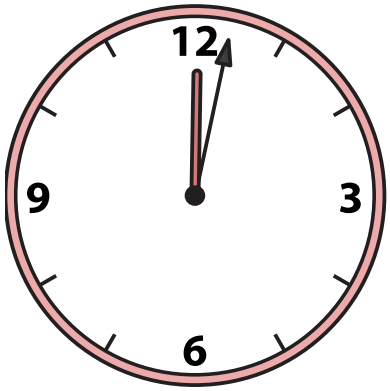

12:02

6) 7:15

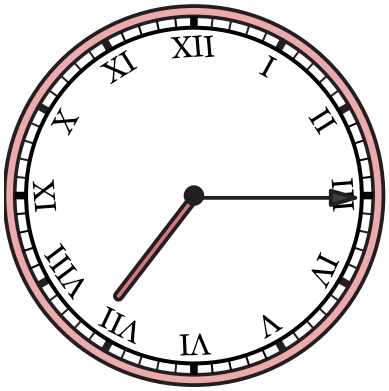

7) 6:03

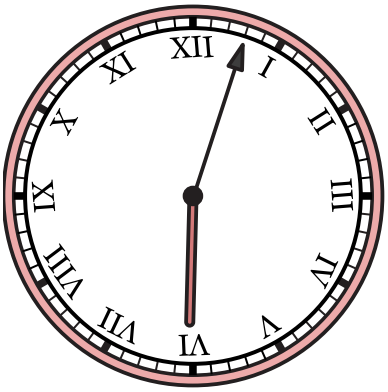

8) 3:59

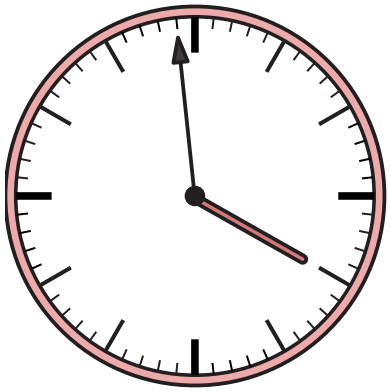

9) 2:59

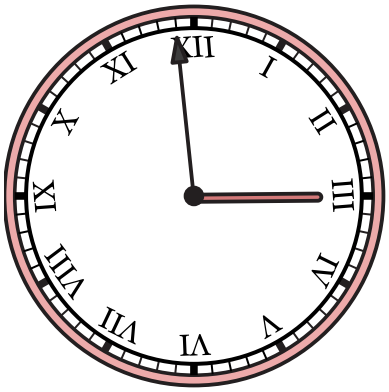

1-9	89	78	67	56	44	33	22	11	0