Creating Clocks Name:

Draw the hour and minute hand on the clocks so they represent the time shown.

1) 8:59

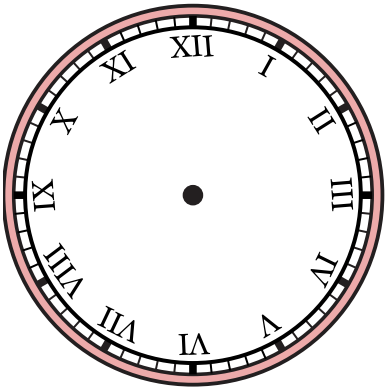

2)

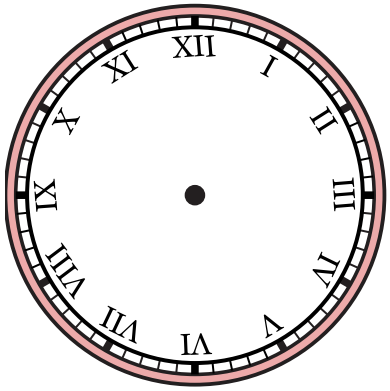

11:24

3) 5:05

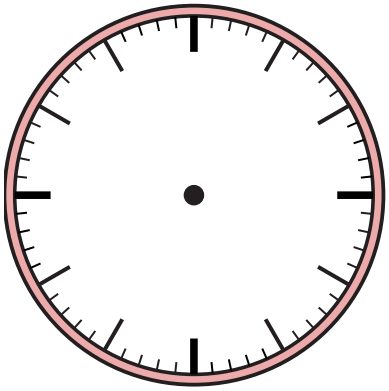

4) 5:44

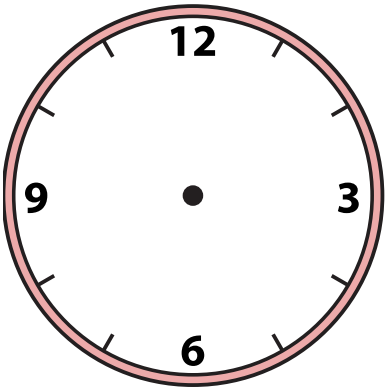

5)

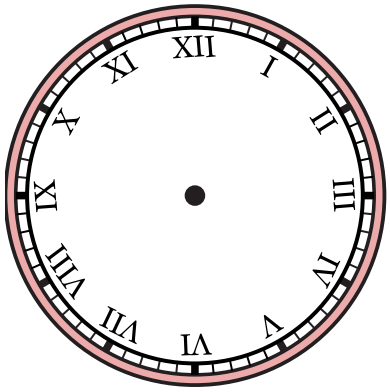

12:26

6) 3:18

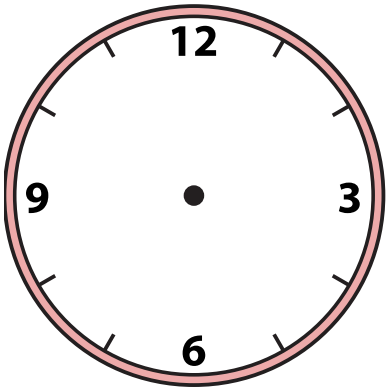

7)

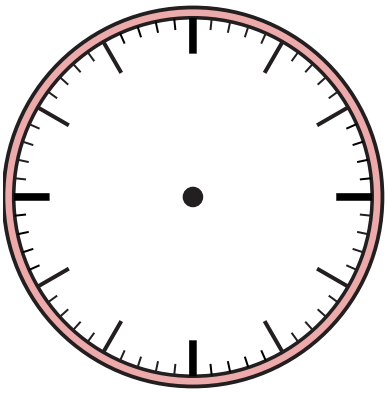

12:21

8) 8:10

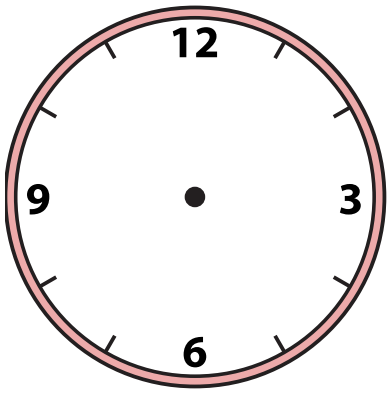

9) 9:42

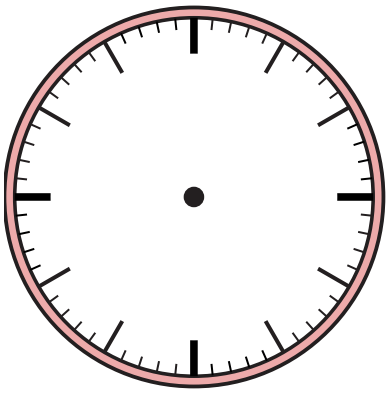

1-9	89	78	67	56	44	33	22	11	0

Creating Clocks

Name: **Answer Key**

Draw the hour and minute hand on the clocks so they represent the time shown.

1) 8:59

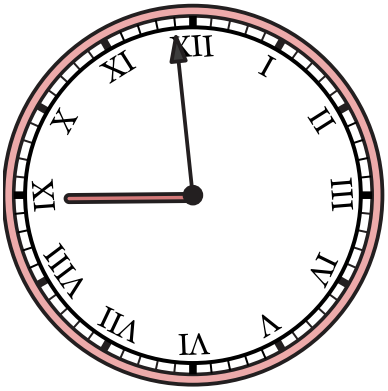

2)

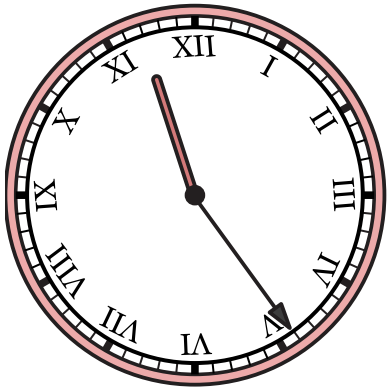

11:24

3) 5:05

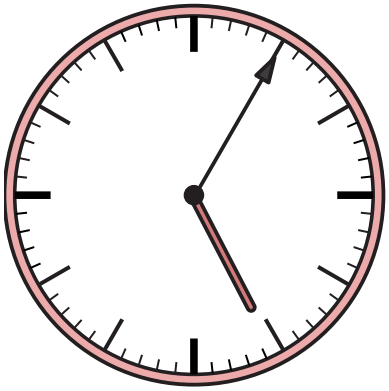

4) 5:44

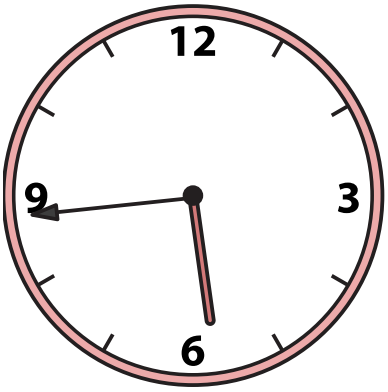

5)

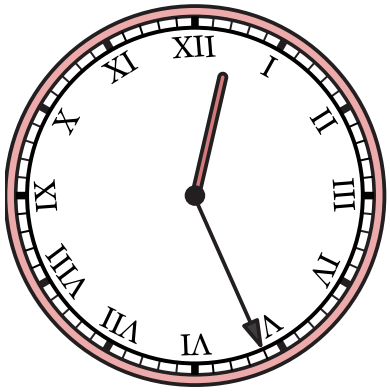

12:26

6) 3:18

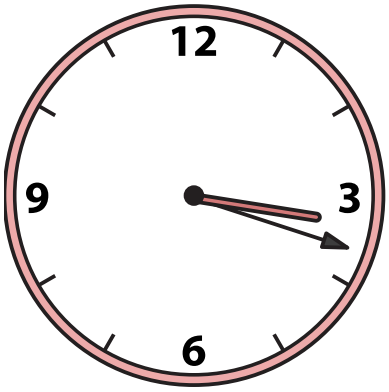

7)

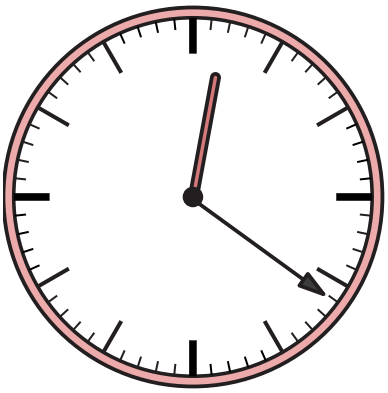

12:21

8) 8:10

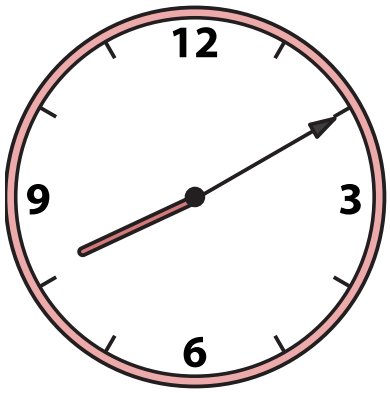

9) 9:42

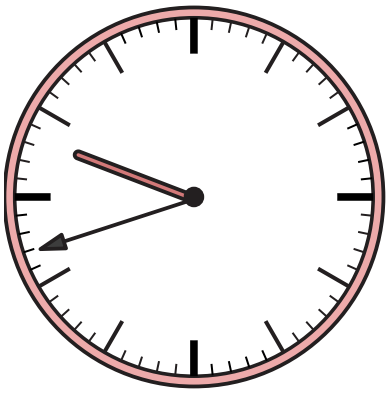

1-9	89	78	67	56	44	33	22	11	0