Creating Clocks Name:

Draw the hour and minute hand on the clocks so they represent the time shown.

1) 6:35

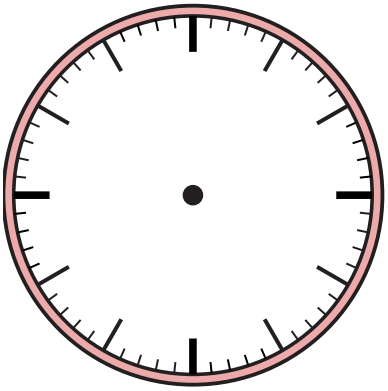

2)

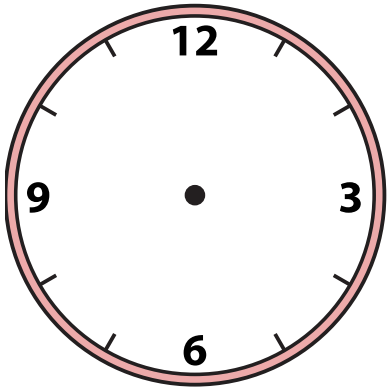

12:08

3)

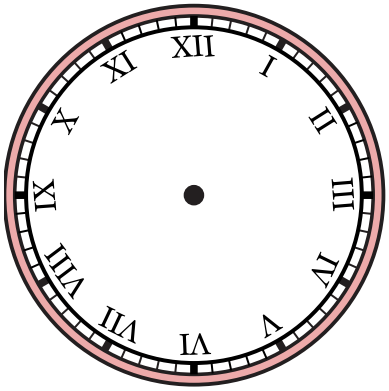

10:35

4) 4:38

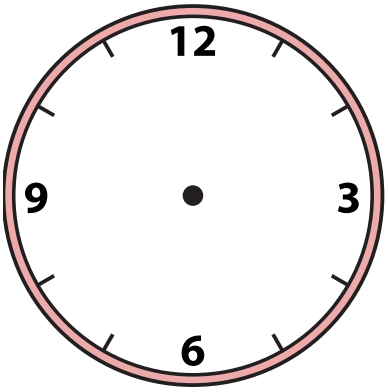

5) 4:20

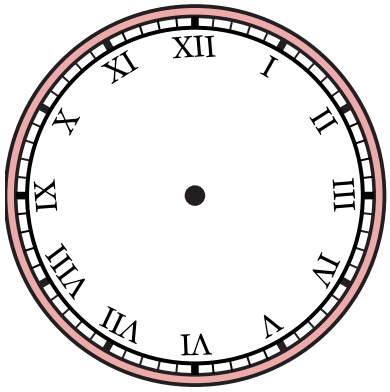

6) 5:50

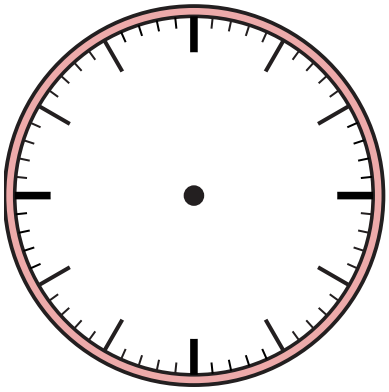

7)

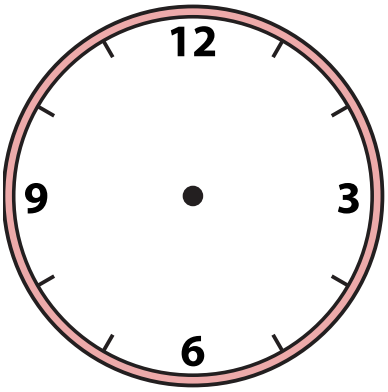

12:09

8) 7:52

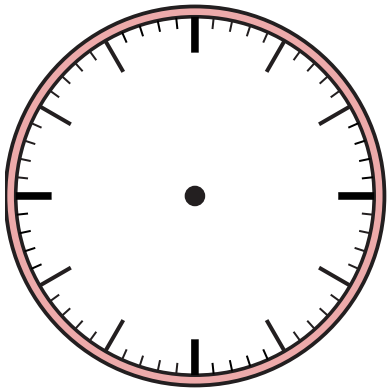

9) 9:55

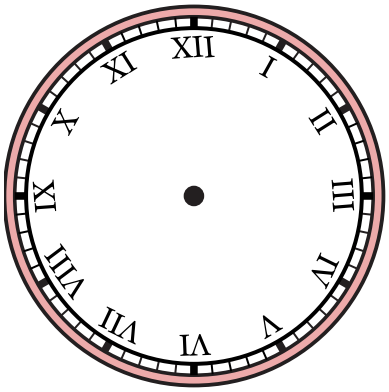

Name: **Answer Key**

Draw the hour and minute hand on the clocks so they represent the time shown.

1) 6:35

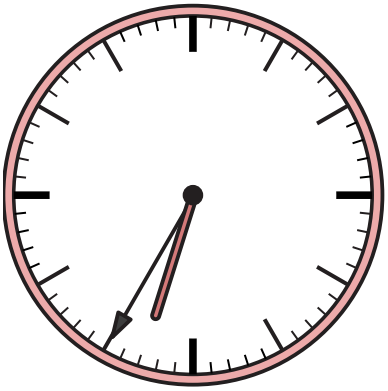

2)

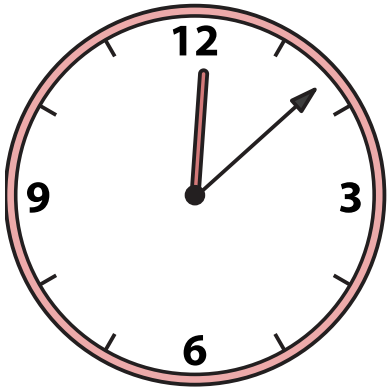

12:08

3)

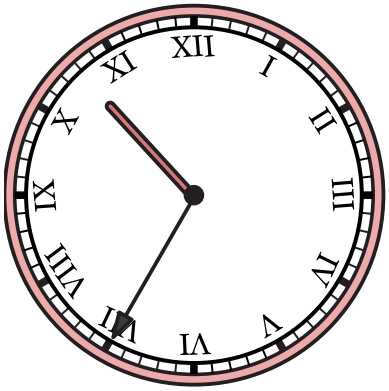

10:35

4) 4:38

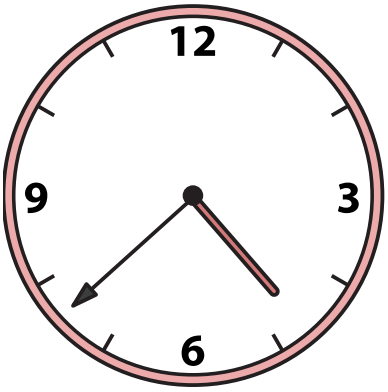

5) 4:20

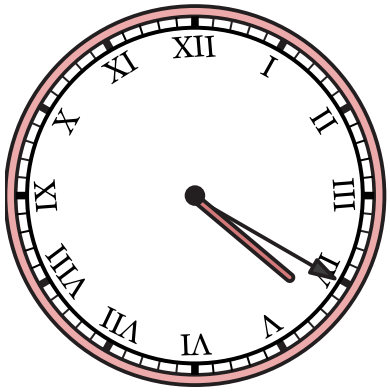

6) 5:50

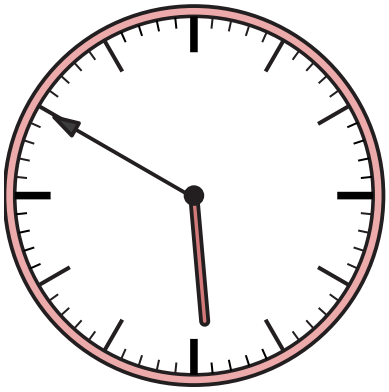

7)

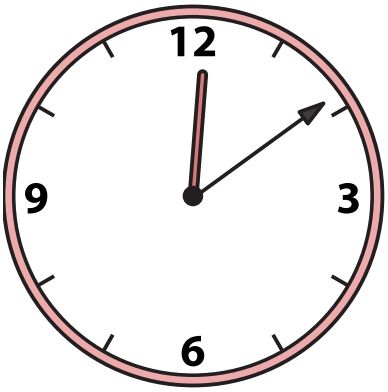

12:09

8) 7:52

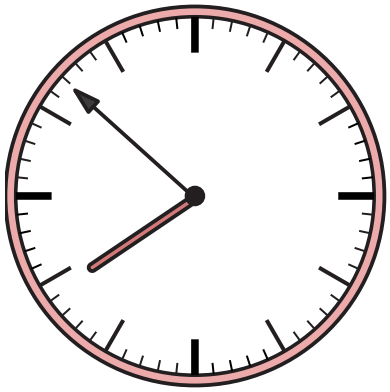

9) 9:55

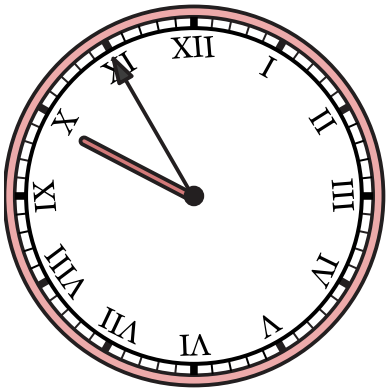

1-9	89	78	67	56	44	33	22	11	0