Creating Clocks Name:

Draw the hour and minute hand on the clocks so they represent the time shown.

1) 9:15

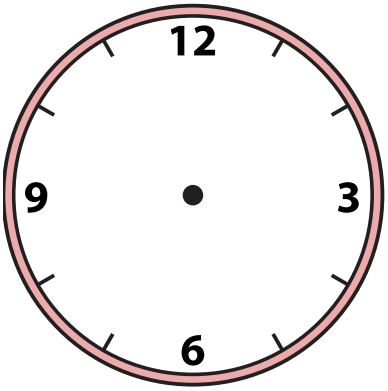

2) 7:06

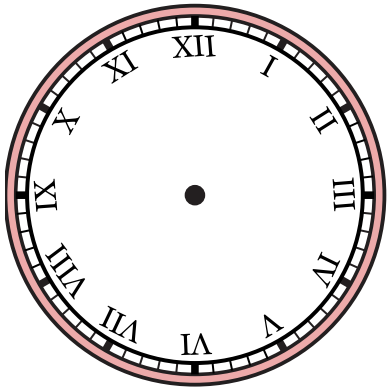

3) 1:04

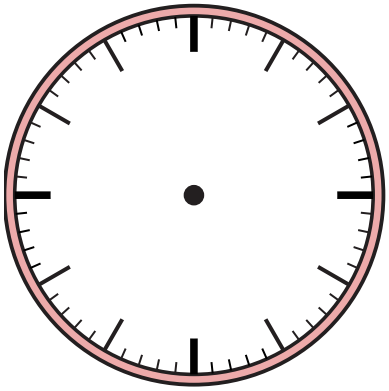

4) 7:54

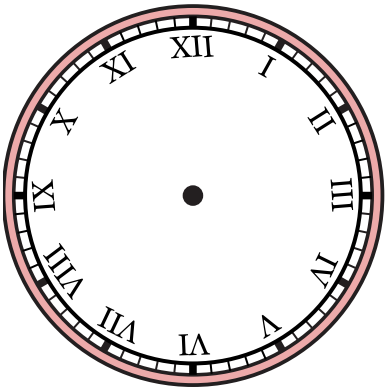

5) 9:38

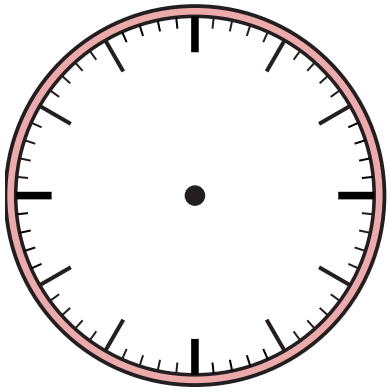

6) 2:25

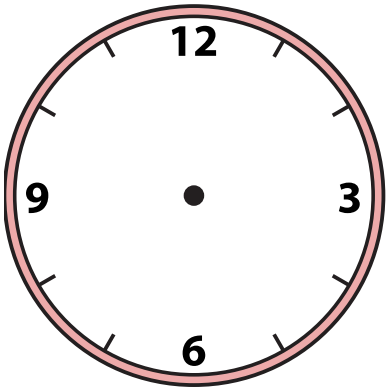

7) 4:16

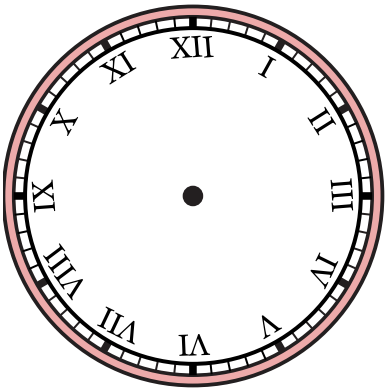

8)

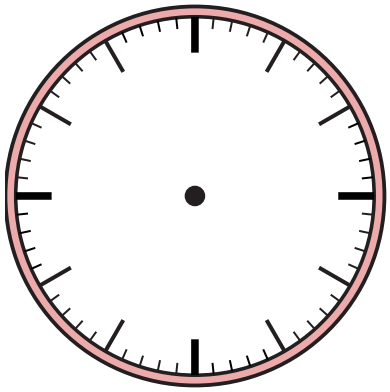

12:46

9) 2:50

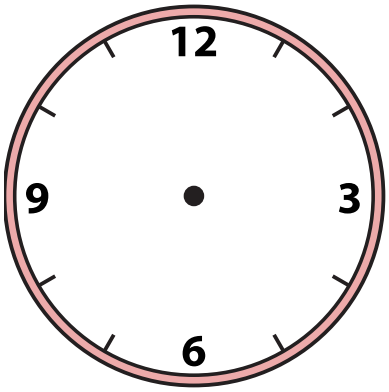

1-9	89	78	67	56	44	33	22	11	0

Creating Clocks Name: **Answer Key**

Draw the hour and minute hand on the clocks so they represent the time shown.

1) 9:15

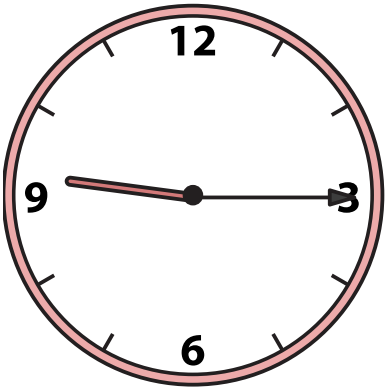

2) 7:06

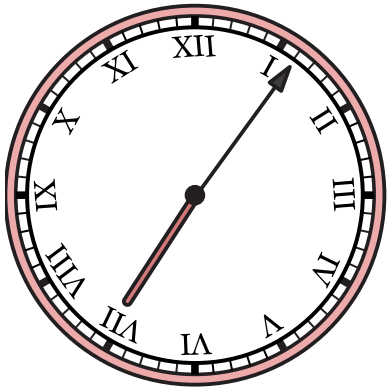

3) 1:04

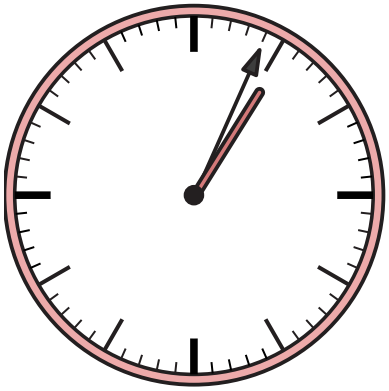

4) 7:54

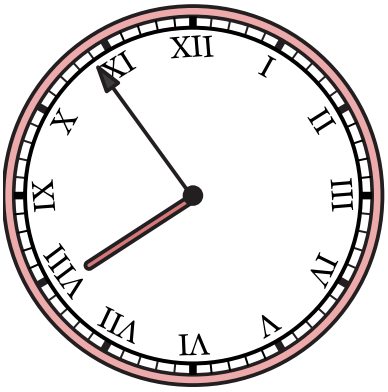

5) 9:38

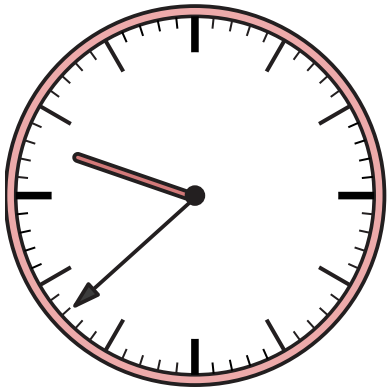

6) 2:25

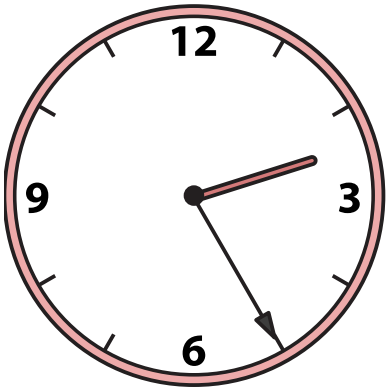

7) 4:16

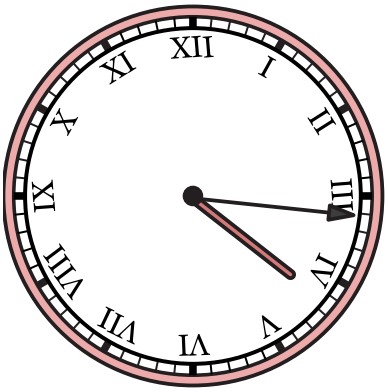

8)

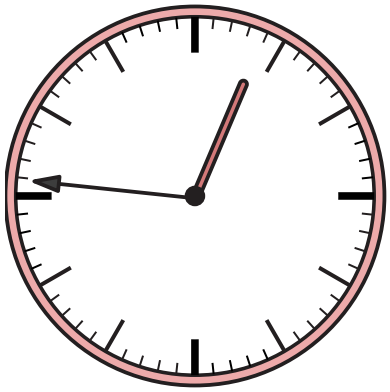

12:46

9) 2:50

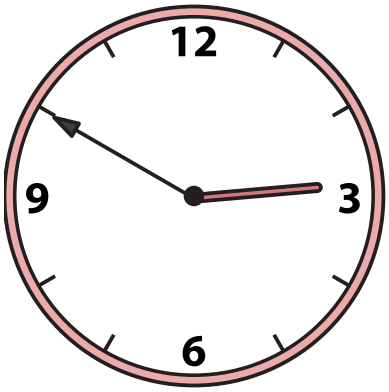

1-9	89	78	67	56	44	33	22	11	0