Creating Clocks Name:

Draw the hour and minute hand on the clocks so they represent the time shown.

1) 6:30

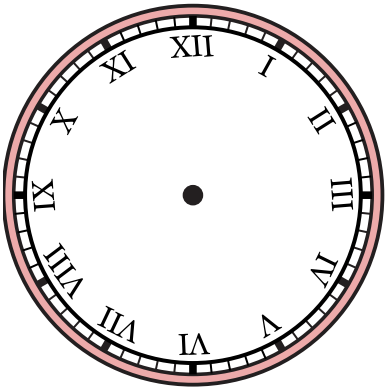

2) 9:07

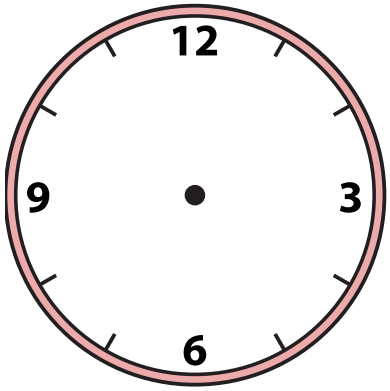

3)

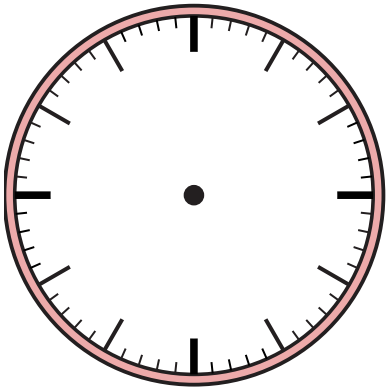

12:12

4) 2:49

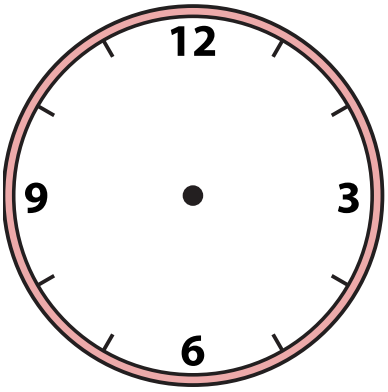

5) 8:08

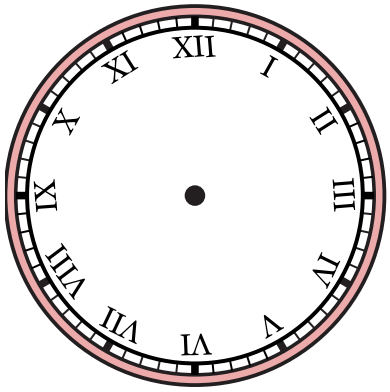

6) 1:07

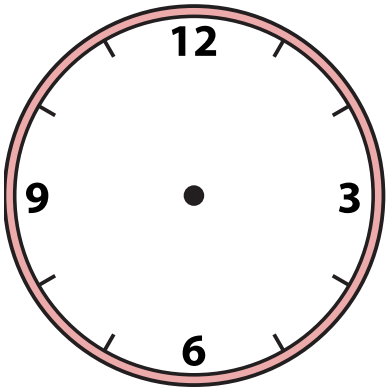

7)

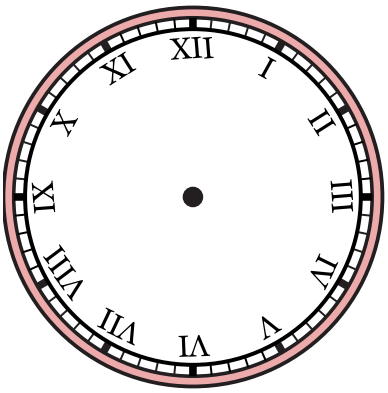

12:23

8) 8:51

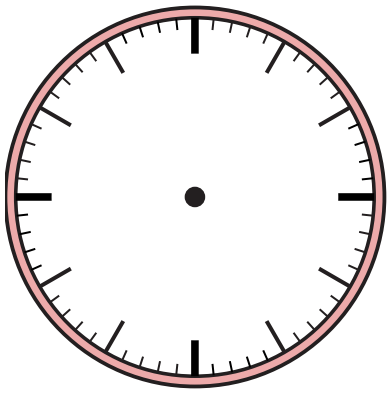

9)

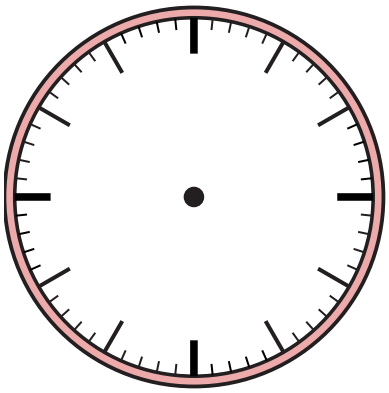

12:33

1-9	89	78	67	56	44	33	22	11	0

Creating Clocks

Name: **Answer Key**

Draw the hour and minute hand on the clocks so they represent the time shown.

1) 6:30

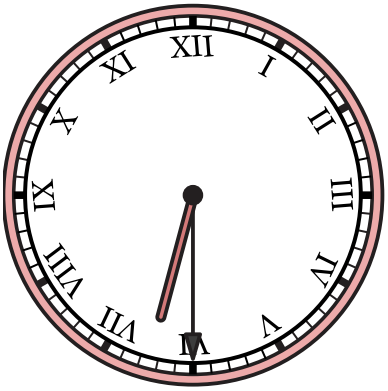

2) 9:07

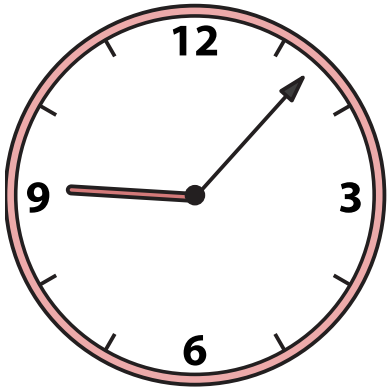

3)

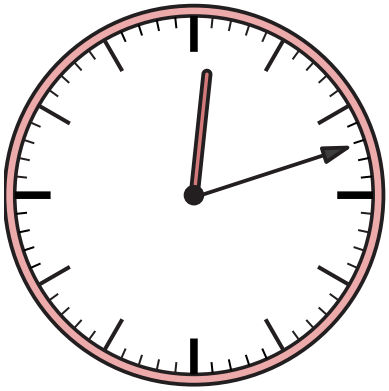

12:12

4) 2:49

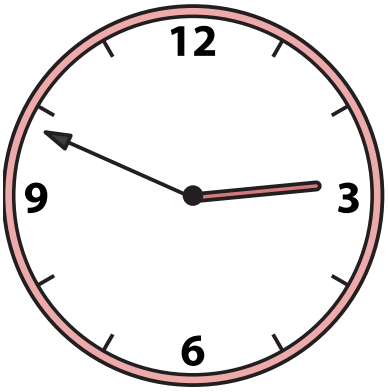

5) 8:08

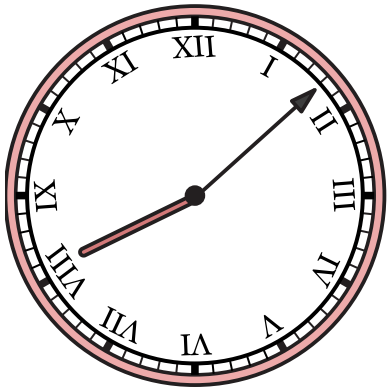

6) 1:07

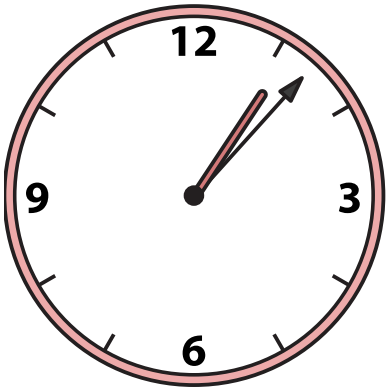

7)

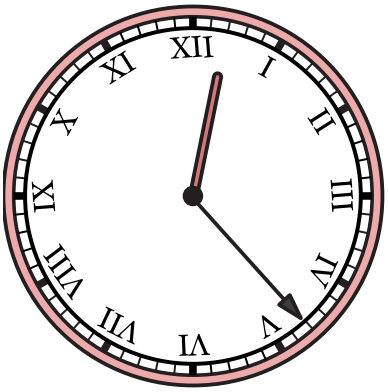

12:23

8) 8:51

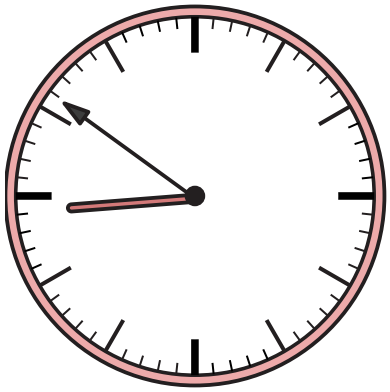

9)

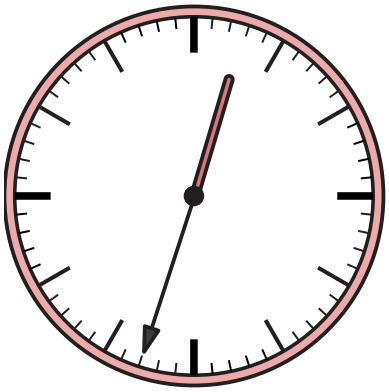

12:33

1-9	89	78	67	56	44	33	22	11	0