Creating Clocks

Name:

Draw the hour and minute hand on the clocks so they represent the time shown.

1)

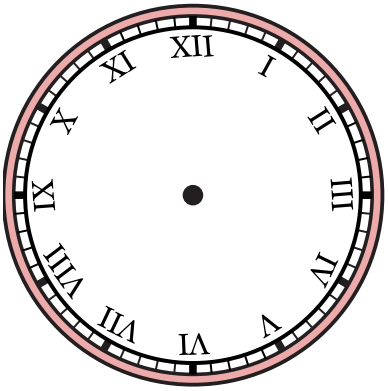

12:56

2) 3:03

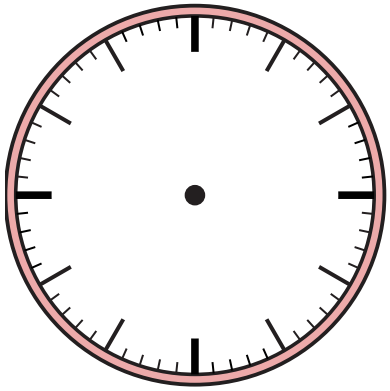

3) 5:33

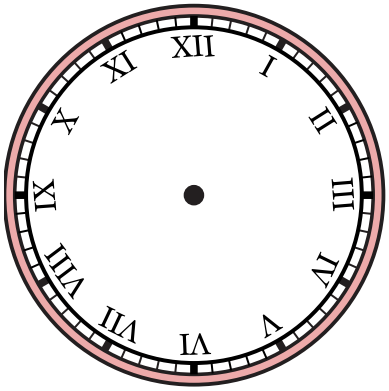

4) 9:10

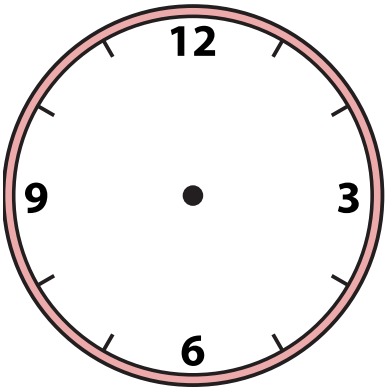

5) 1:56

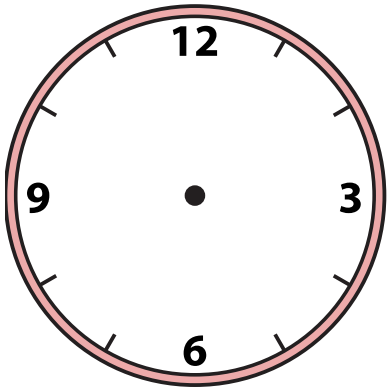

6)

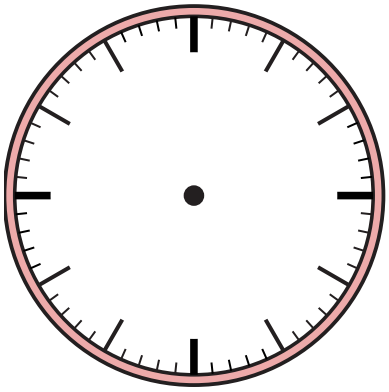

12:00

7)

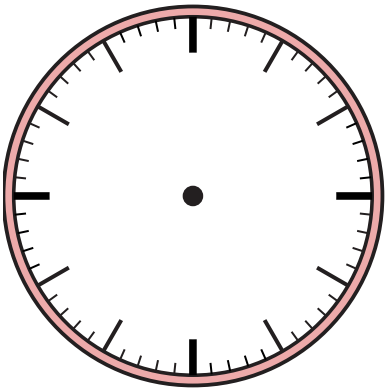

10:23

8) 3:40

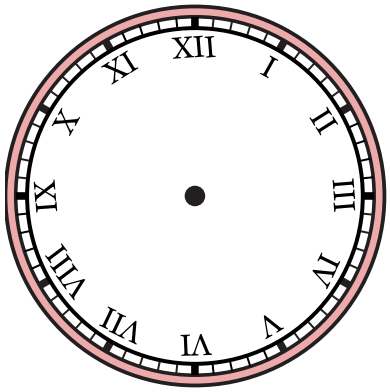

9) 9:46

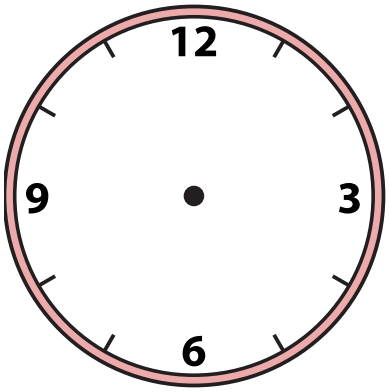

1-9	89	78	67	56	44	33	22	11	0

Creating Clocks

Name: **Answer Key**

Draw the hour and minute hand on the clocks so they represent the time shown.

1)

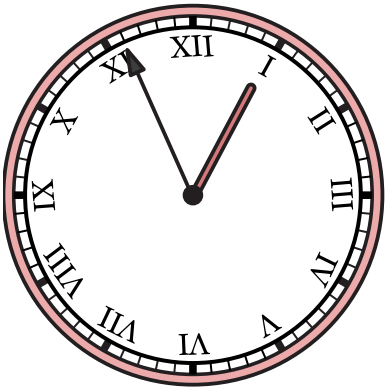

12:56

2) 3:03

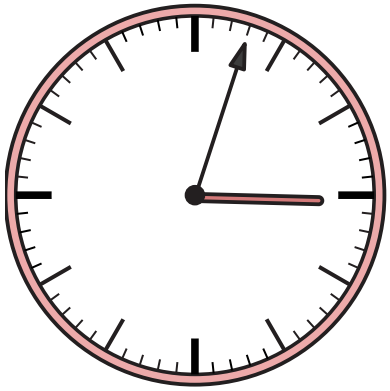

3) 5:33

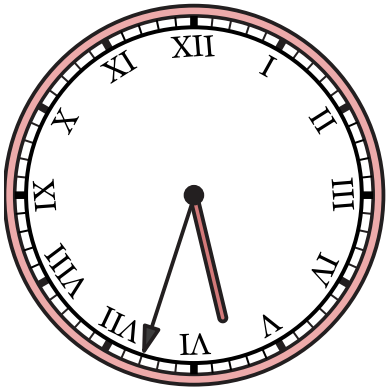

4) 9:10

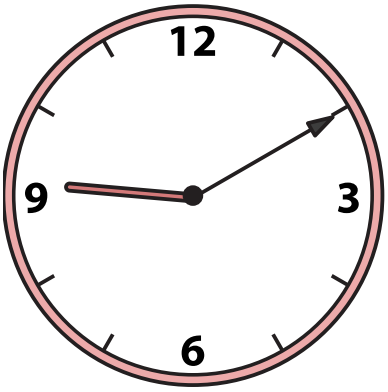

5) 1:56

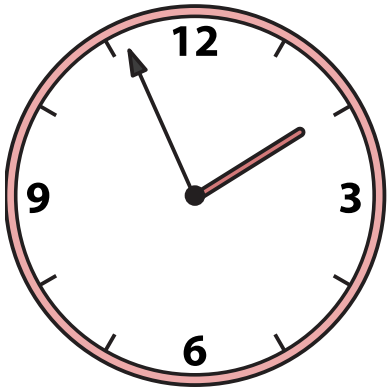

6)

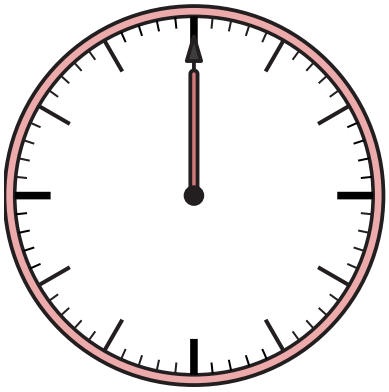

12:00

7)

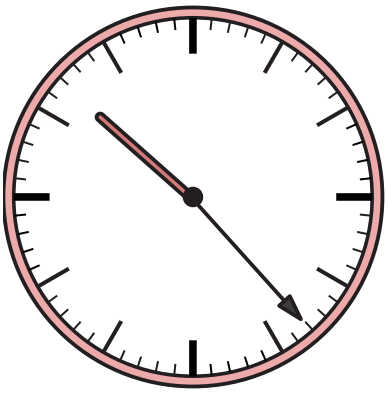

10:23

8) 3:40

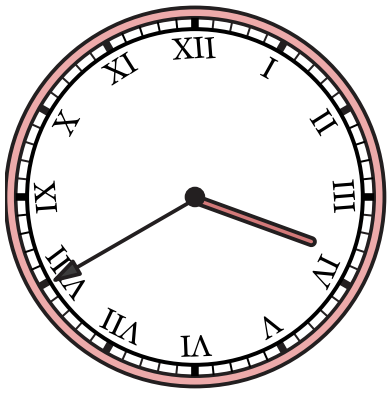

9) 9:46

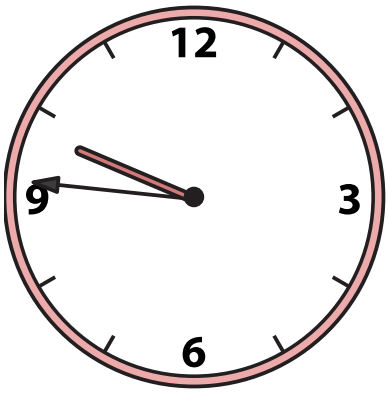

1-9	89	78	67	56	44	33	22	11	0