Draw the hour and minute hand on the clocks so they represent the time shown.

1) 4:00

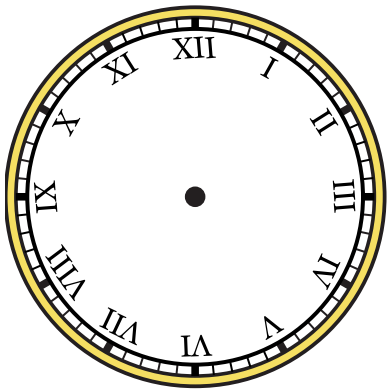

2) 8:45

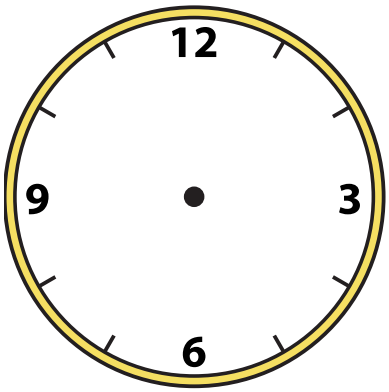

3) 2:30

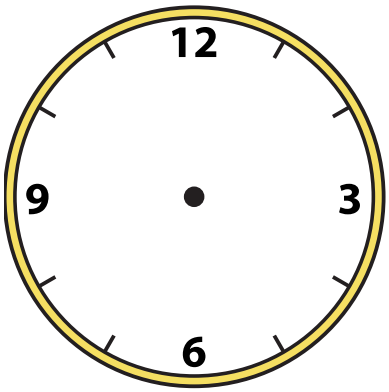

4) 9:45

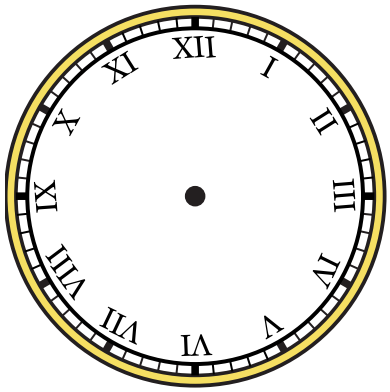

5)

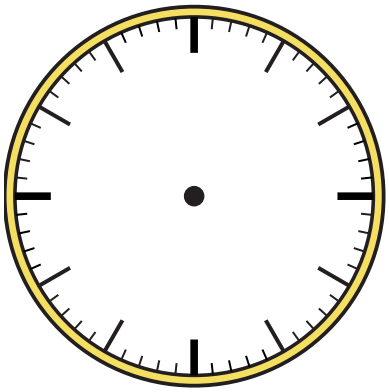

12:30

6)

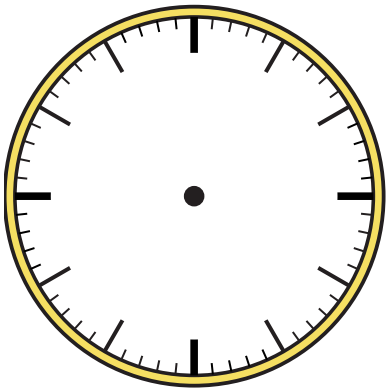

10:45

7) 7:15

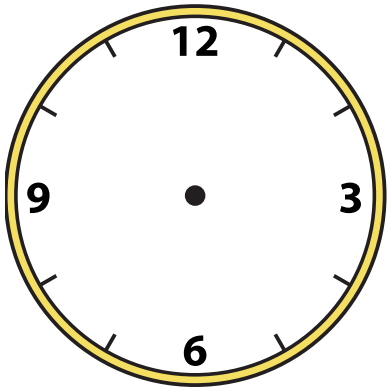

8) 4:15

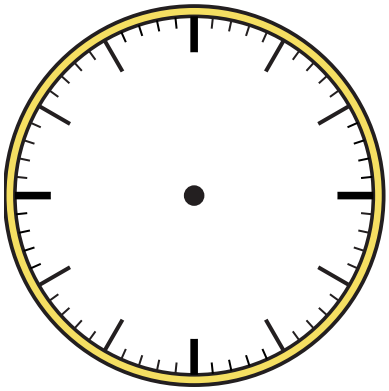

9) 8:15

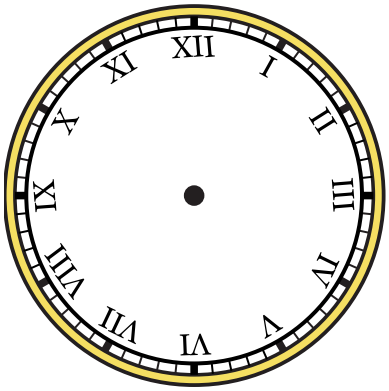

1-9	89	78	67	56	44	33	22	11	0

Draw the hour and minute hand on the clocks so they represent the time shown.

1) 4:00

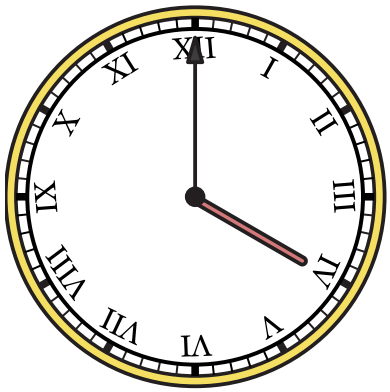

2) 8:45

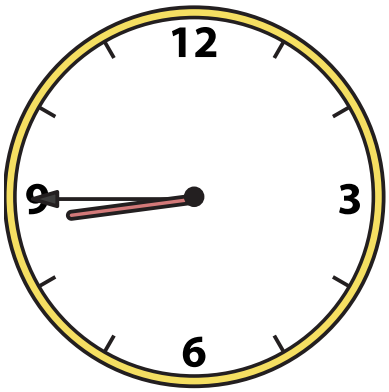

3) 2:30

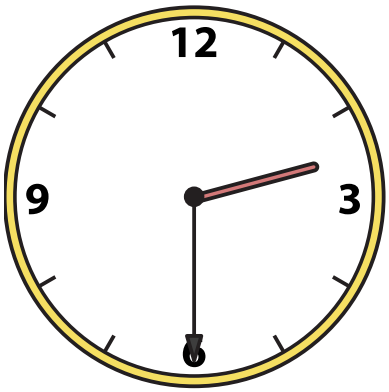

4) 9:45

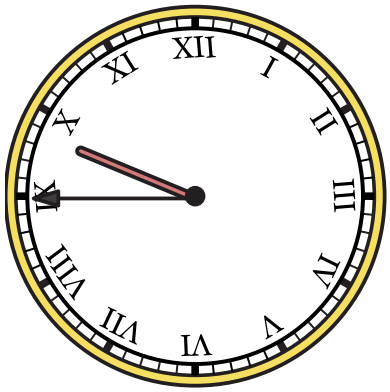

5)

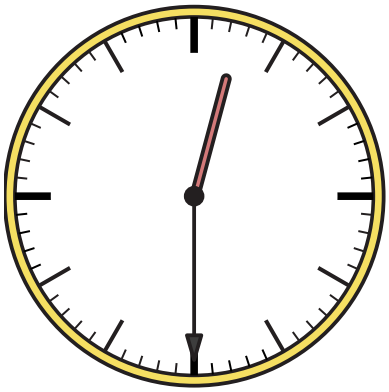

12:30

6)

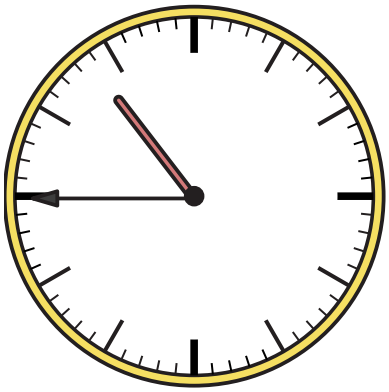

10:45

7) 7:15

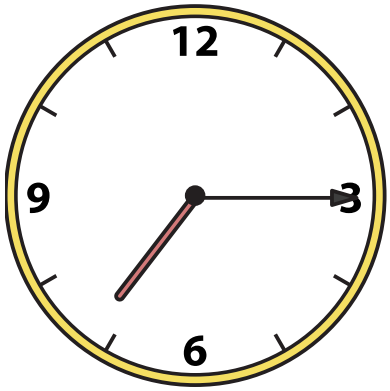

8) 4:15

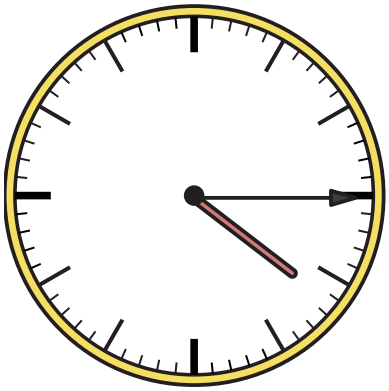

9) 8:15

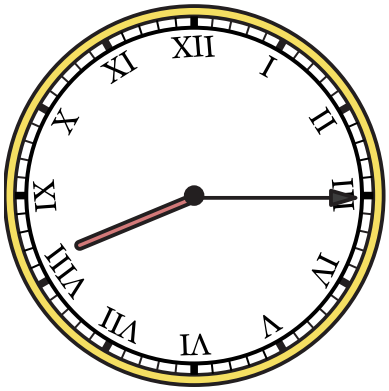

1-9	89	78	67	56	44	33	22	11	0