Draw the hour and minute hand on the clocks so they represent the time shown.

1)

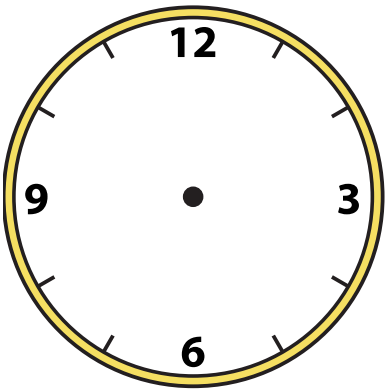

12:00

2) 4:15

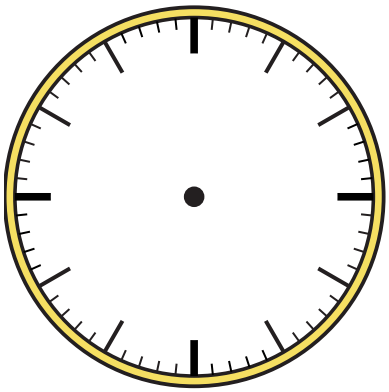

3) 2:15

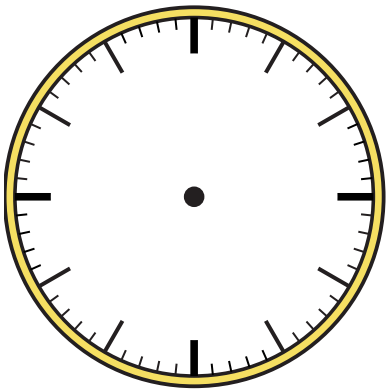

4) 1:00

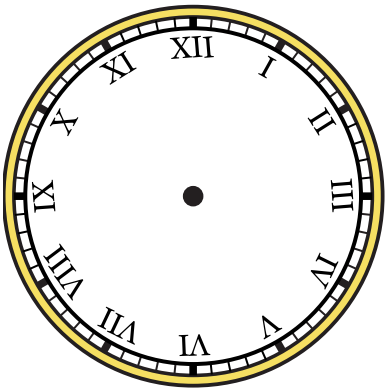

5) 1:30

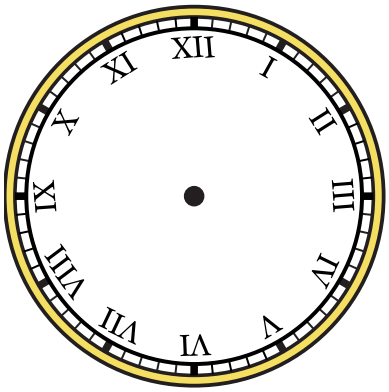

6)

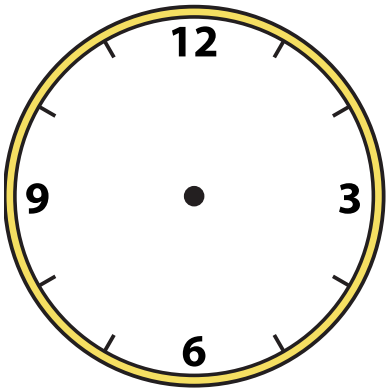

11:30

7) 9:15

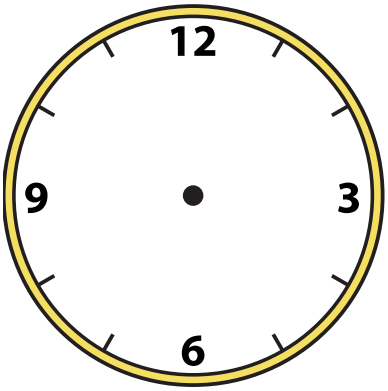

8)

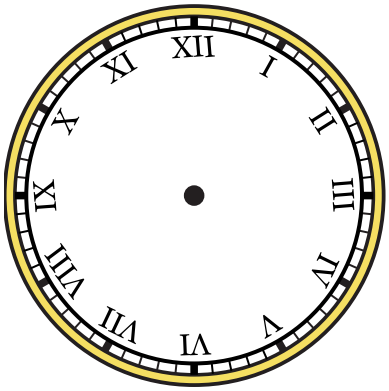

11:45

9) 3:30

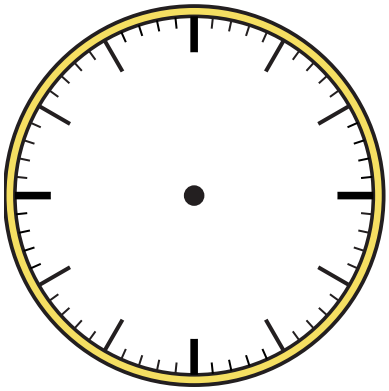

1-9	89	78	67	56	44	33	22	11	0

Creating Clocks Name: **Answer Key**

Draw the hour and minute hand on the clocks so they represent the time shown.

1)

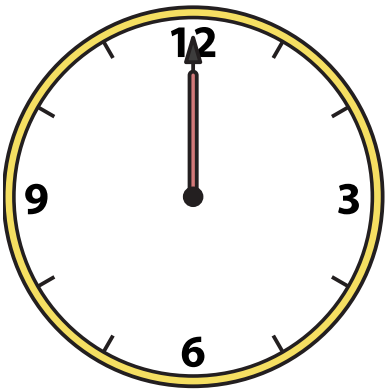

12:00

2) 4:15

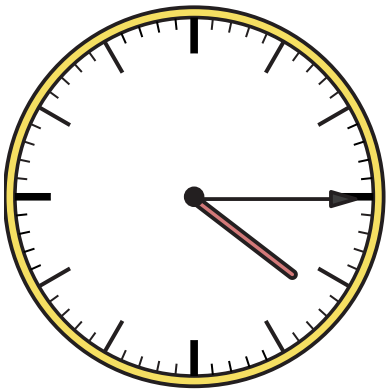

3) 2:15

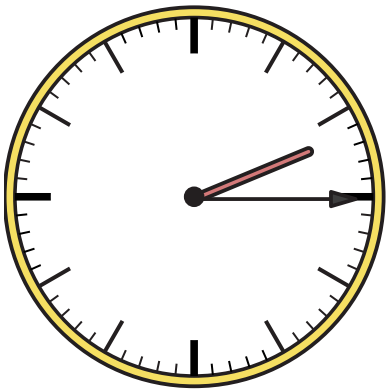

4) 1:00

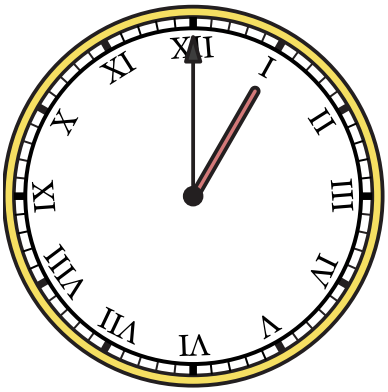

5) 1:30

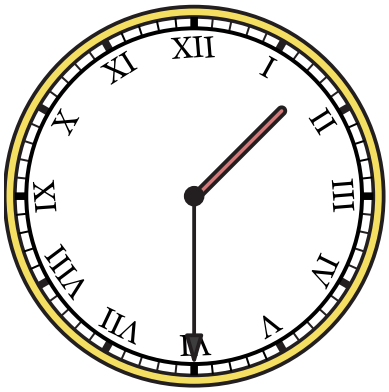

6)

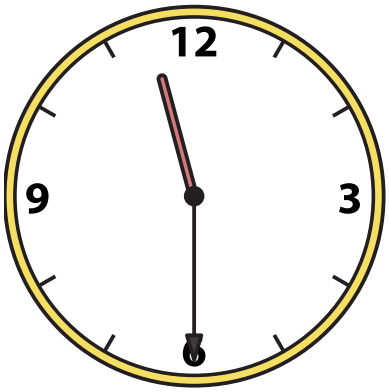

11:30

7) 9:15

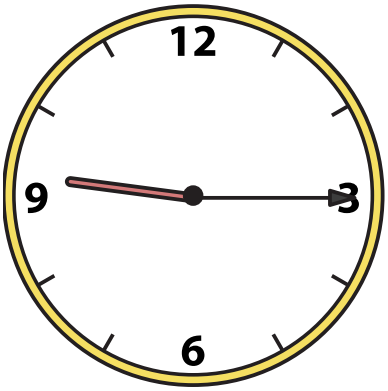

8)

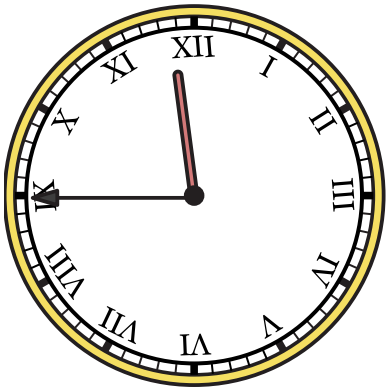

11:45

9) 3:30

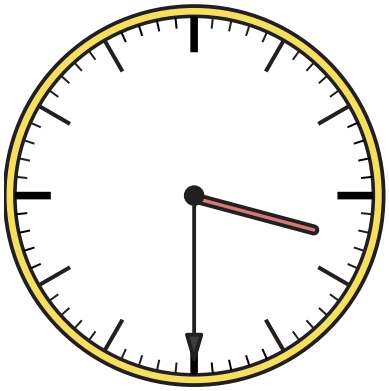

1-9	89	78	67	56	44	33	22	11	0