Determining Shape Transformation

Name:

Determine if the shape is translating (slide), rotating (turn) or reflecting (flip).

1)

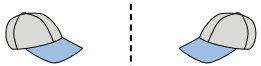

2)

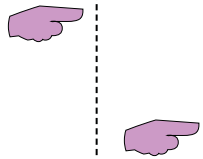

3)

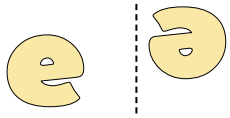

4)

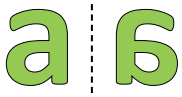

5)

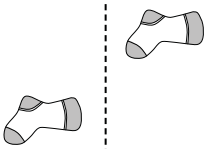

6)

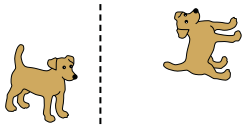

7)

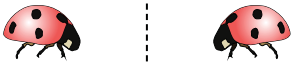

8)

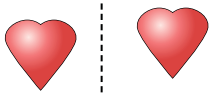

9)

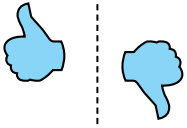

10)

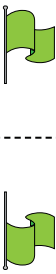

11)

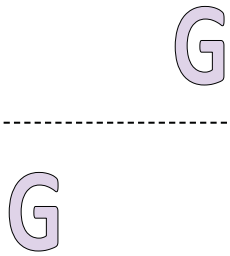

12)

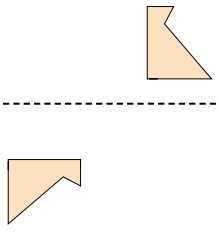

13)

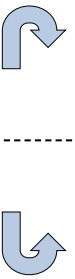

14)

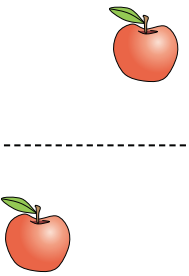

15)

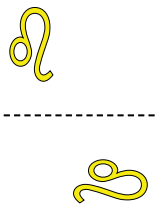

Answers

1. _____
2. _____
3. _____
4. _____
5. _____
6. _____
7. _____
8. _____
9. _____
10. _____
11. _____
12. _____
13. _____
14. _____
15. _____

1-10	93	87	80	73	67	60	53	47	40	33
11-15	27	20	13	7	0					

Determining Shape Transformation

Name: **Answer Key**

Determine if the shape is translating (slide), rotating (turn) or reflecting (flip).

1) 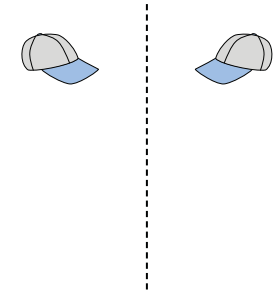

2) 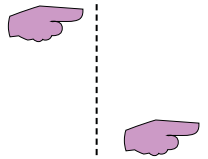

3) 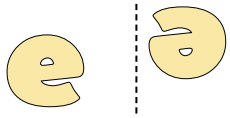

4) 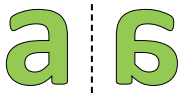

5) 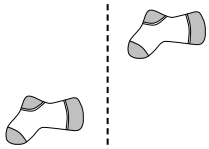

6) 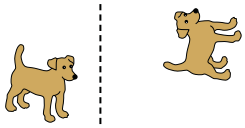

7) 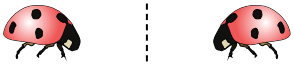

8) 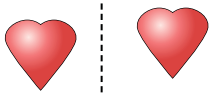

9) 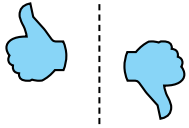

10) 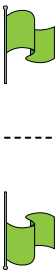

11) 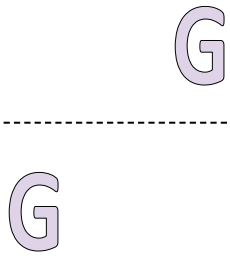

12) 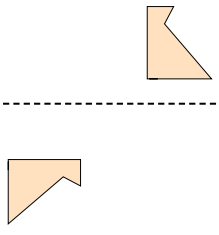

13) 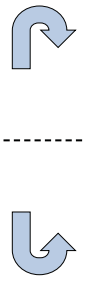

14) 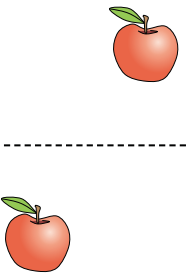

15) 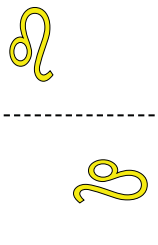

Answers

1. reflecting
2. translating
3. rotating
4. reflecting
5. translating
6. rotating
7. reflecting
8. translating
9. rotating
10. reflecting
11. translating
12. rotating
13. reflecting
14. translating
15. rotating

1-10	93	87	80	73	67	60	53	47	40	33
11-15	27	20	13	7	0					