Rewriting Multiplication Problems

Name:

Determine how you would express the groups shown as a multiplication problem.

Ex)

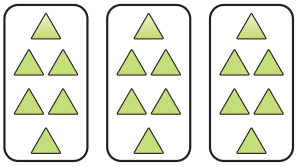

1)

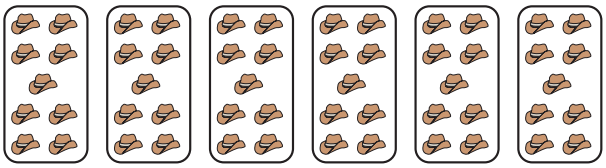

2)

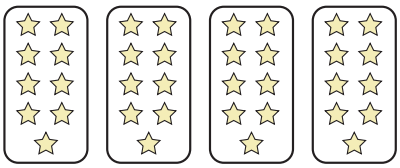

3)

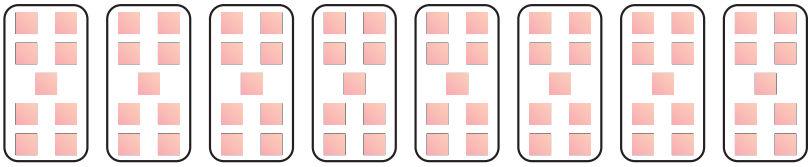

4)

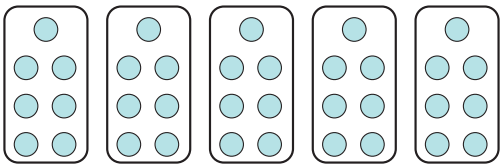

5)

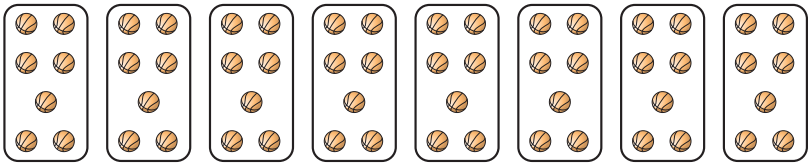

6)

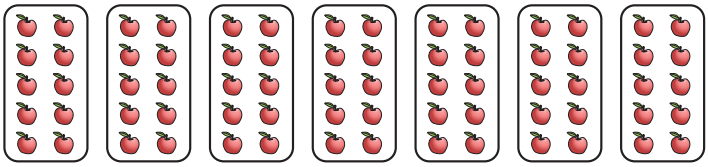

7)

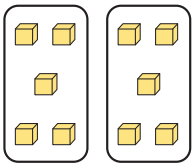

8)

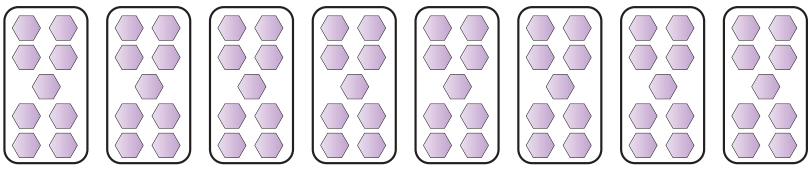

9)

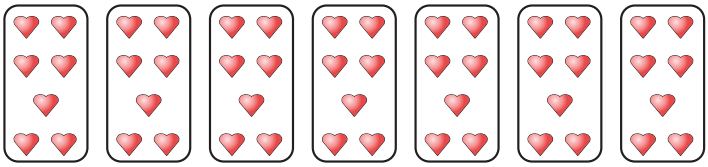

Answers

Ex. 3×6

1. _____
2. _____
3. _____
4. _____
5. _____
6. _____
7. _____
8. _____
9. _____

1-9	89	78	67	56	44	33	22	11	0

Rewriting Multiplication Problems

Name: **Answer Key**

Determine how you would express the groups shown as a multiplication problem.

Ex)

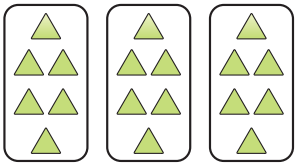

1)

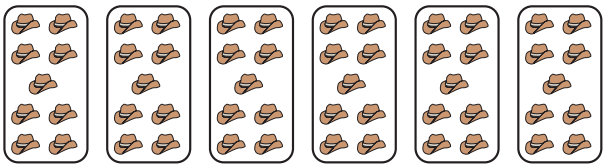

2)

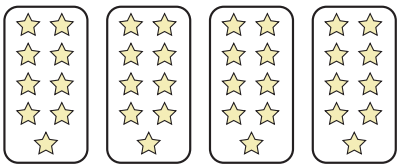

3)

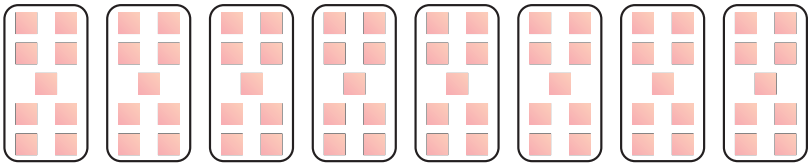

4)

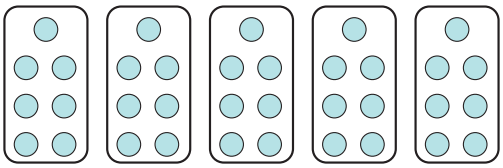

5)

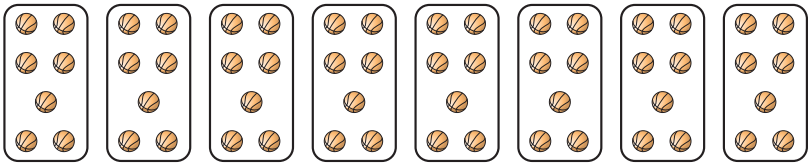

6)

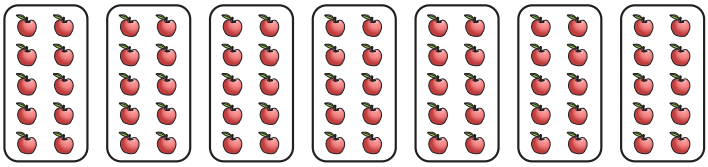

7)

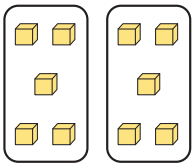

8)

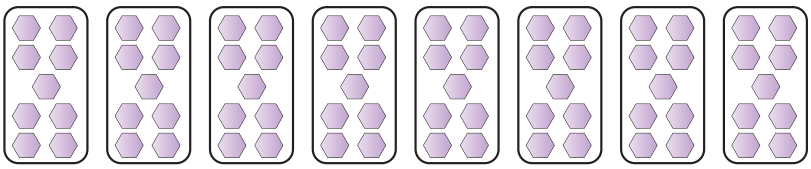

9)

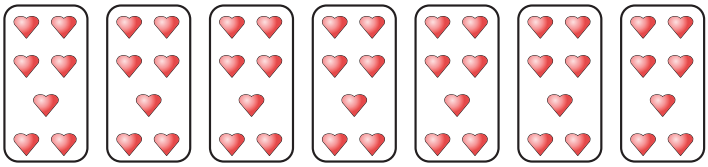

Answers

Ex. 3×6

1. 6×9
2. 4×9
3. 8×9
4. 5×7
5. 8×7
6. 7×10
7. 2×5
8. 8×9
9. 7×7

1-9	89	78	67	56	44	33	22	11	0

Rewriting Multiplication Problems

Name:

Determine how you would express the groups shown as a multiplication problem.

7×10	5×7	8×9
8×9	4×9	8×7
~~3×6~~	2×5	6×9

Ex)

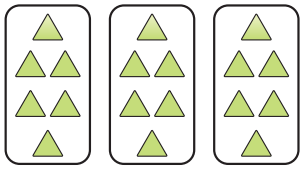

1)

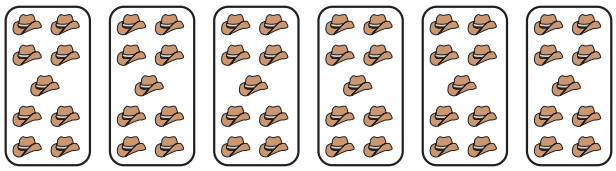

2)

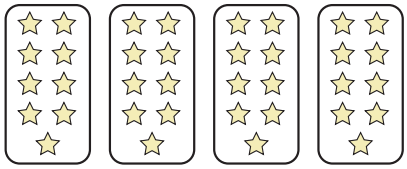

3)

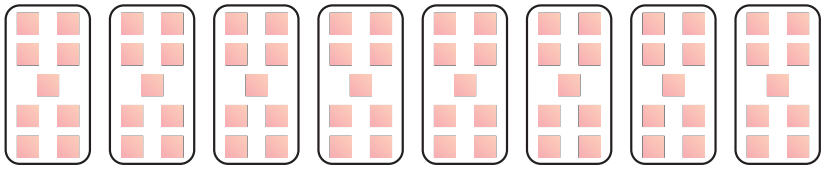

4)

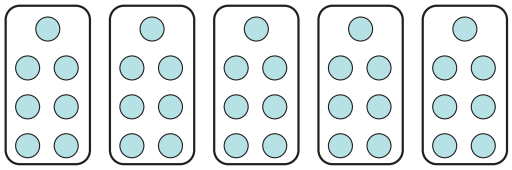

5)

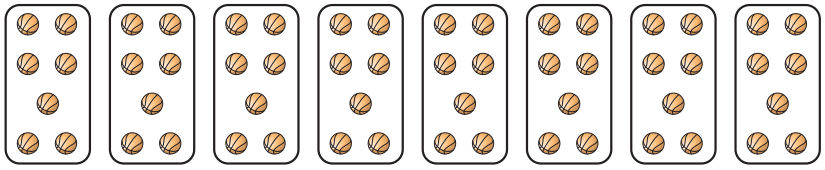

6)

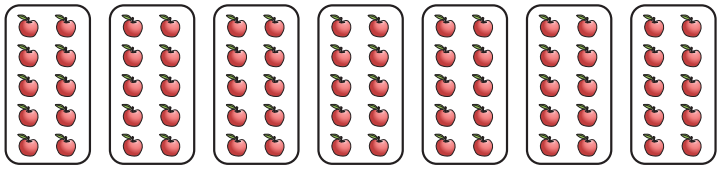

7)

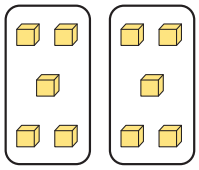

8)

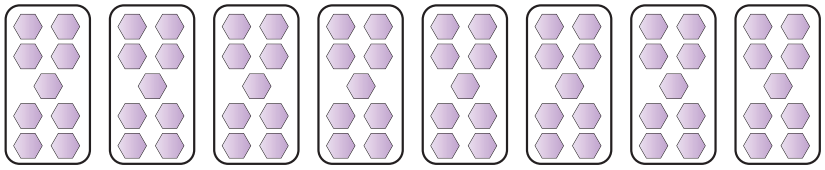

Answers

Ex. 3×6

1. _____
2. _____
3. _____
4. _____
5. _____
6. _____
7. _____
8. _____

1-8	88	75	63	50	38	25	13	0