Rewriting Multiplication Problems

Name:

Determine how you would express the groups shown as a multiplication problem.

Ex)

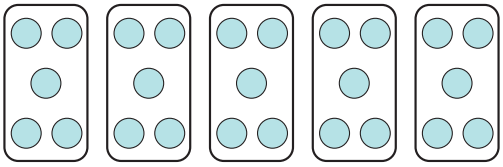

1)

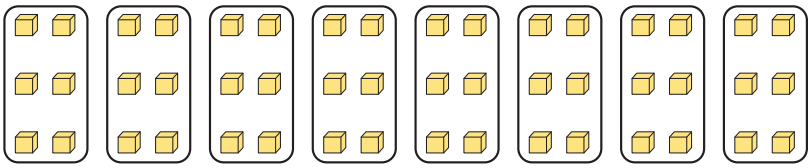

2)

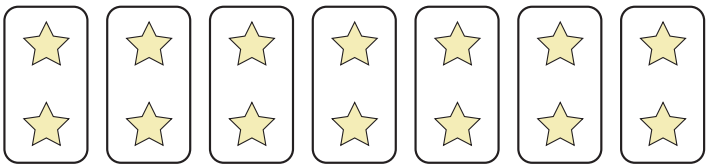

3)

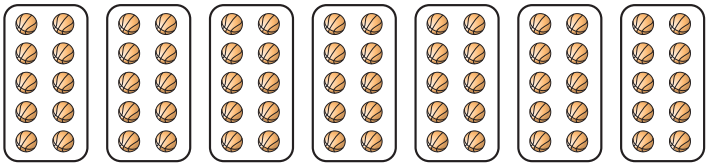

4)

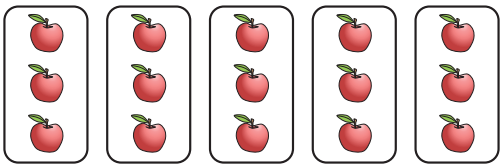

5)

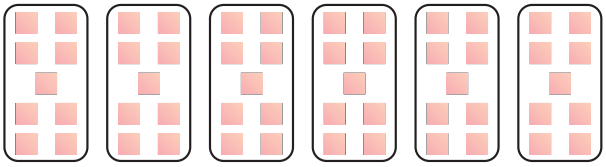

6)

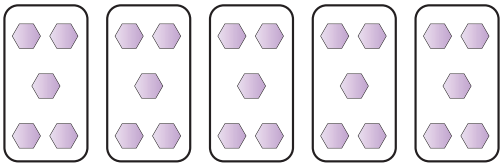

7)

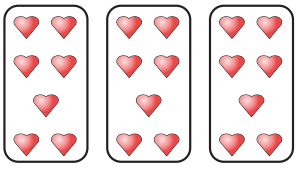

8)

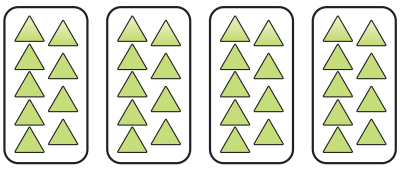

9)

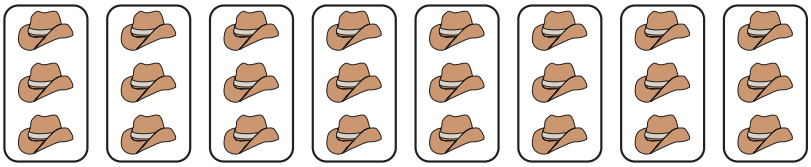

Answers

Ex. 5×5

1. _____
2. _____
3. _____
4. _____
5. _____
6. _____
7. _____
8. _____
9. _____

1-9	89	78	67	56	44	33	22	11	0

Rewriting Multiplication Problems

Name: **Answer Key**

Determine how you would express the groups shown as a multiplication problem.

Ex)

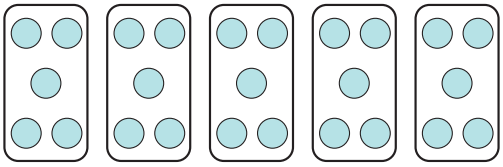

1)

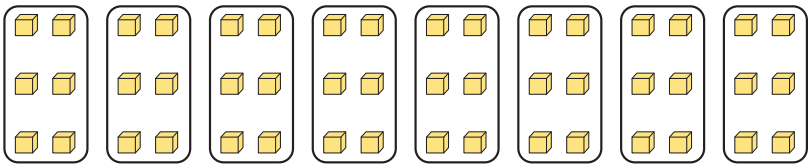

2)

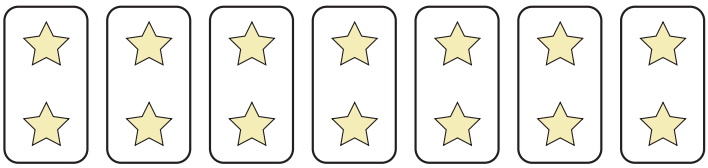

3)

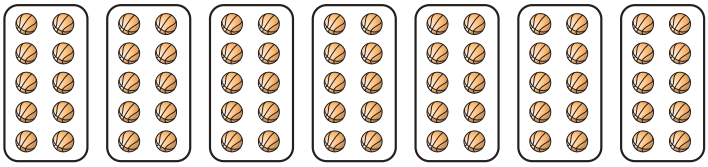

4)

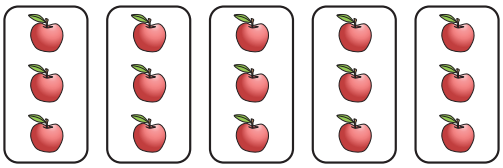

5)

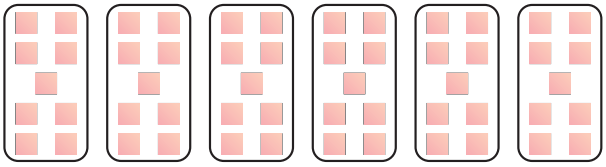

6)

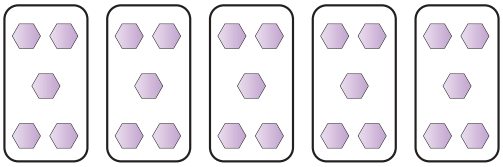

7)

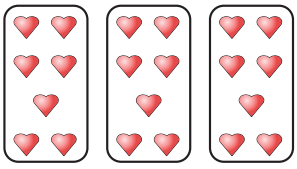

8)

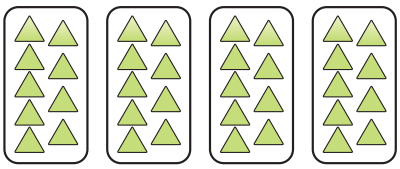

9)

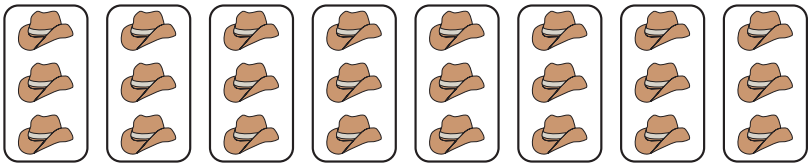

Answers

Ex. 5×5

1. 8×6
2. 7×2
3. 7×10
4. 5×3
5. 6×9
6. 5×5
7. 3×7
8. 4×9
9. 8×3

1-9	89	78	67	56	44	33	22	11	0

Rewriting Multiplication Problems

Name:

Determine how you would express the groups shown as a multiplication problem.

7×10	7×2	8×6
5×3	~~5×5~~	5×5
4×9	3×7	6×9

Ex)

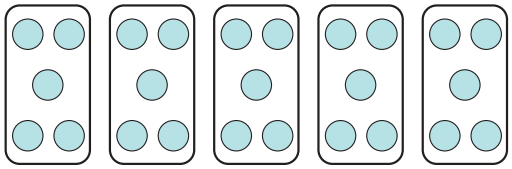

1)

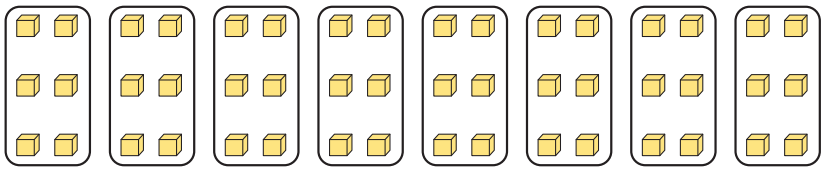

2)

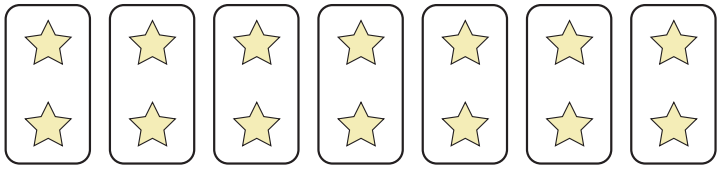

3)

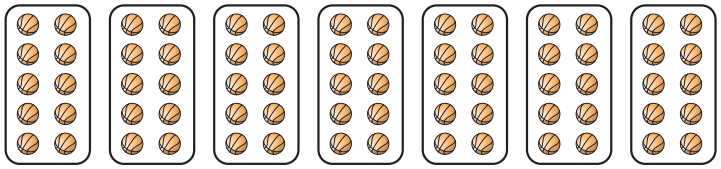

4)

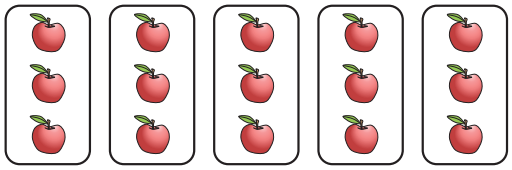

5)

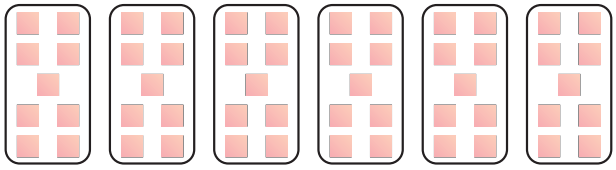

6)

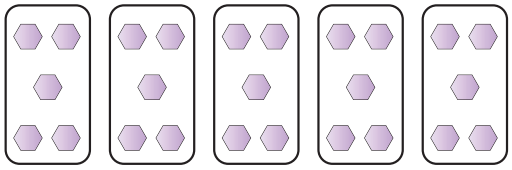

7)

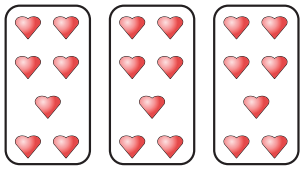

8)

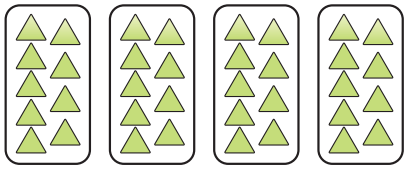

Answers

Ex. 5×5

1. _____
2. _____
3. _____
4. _____
5. _____
6. _____
7. _____
8. _____

1-8	88	75	63	50	38	25	13	0